Name : _____

Making a Line Plot

ES1

Mark has many trees in his backyard. On a warm summer's day, he strolls through and finds a variety of chirping birds perched on the trees. Make a line plot to show the number of birds of each kind.

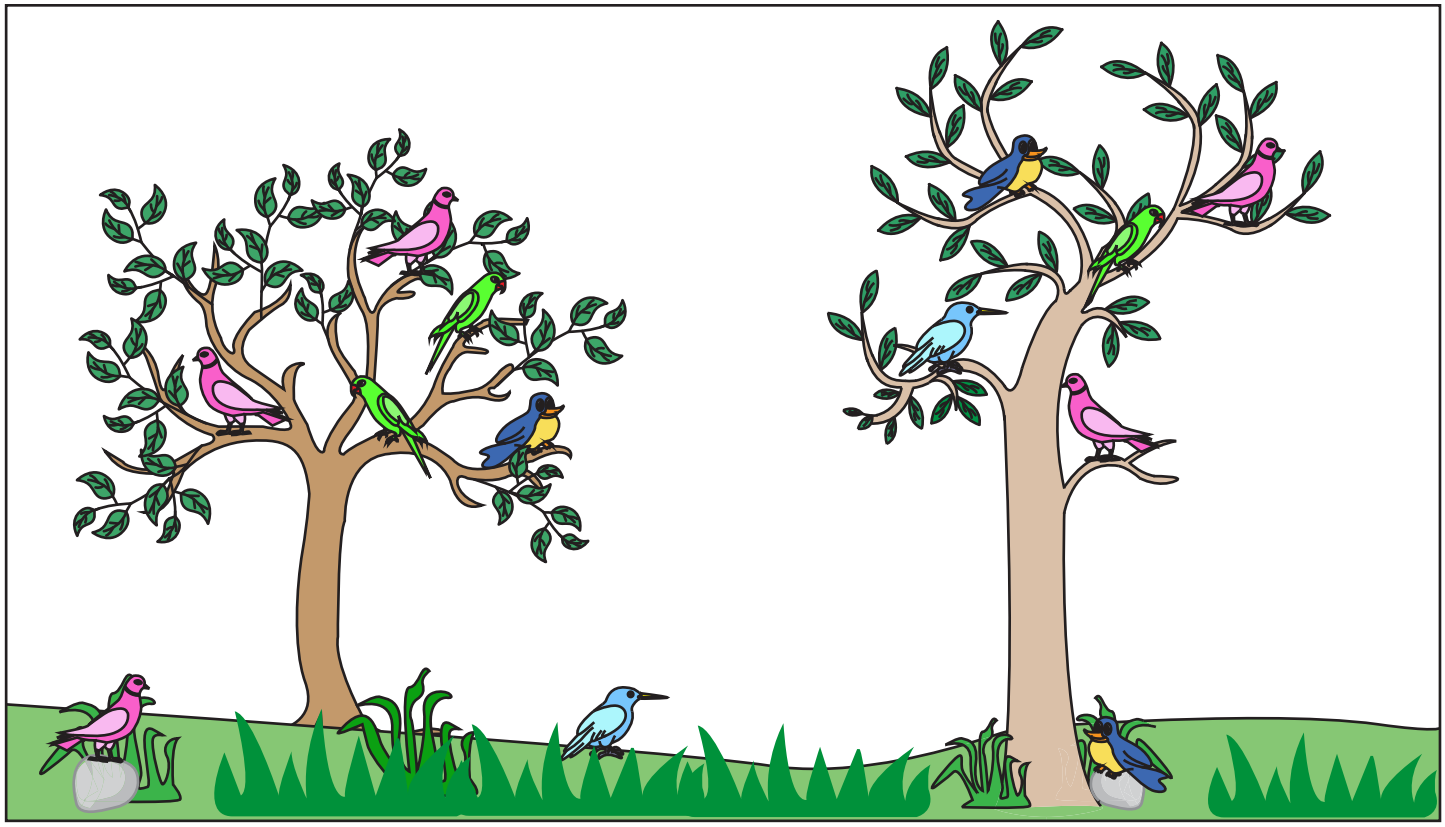

Chirping Birds

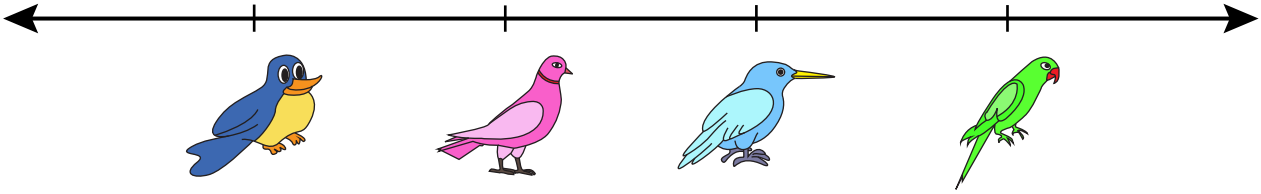

Birds

Name : _____

Answer Key

Making a Line Plot

ES1

Mark has many trees in his backyard. On a warm summer's day, he strolls through and finds a variety of chirping birds perched on the trees. Make a line plot to show the number of birds of each kind.

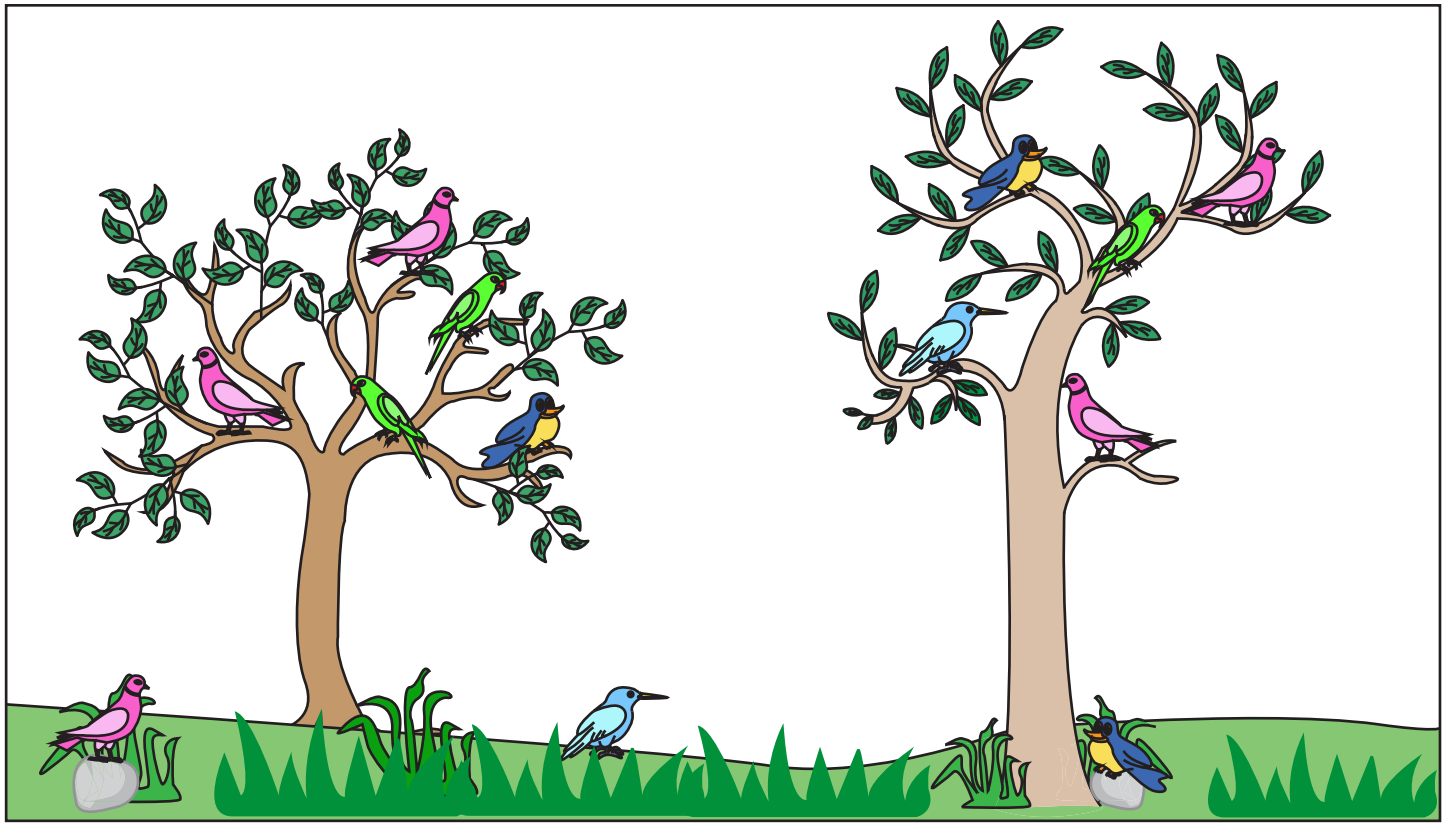

Chirping Birds

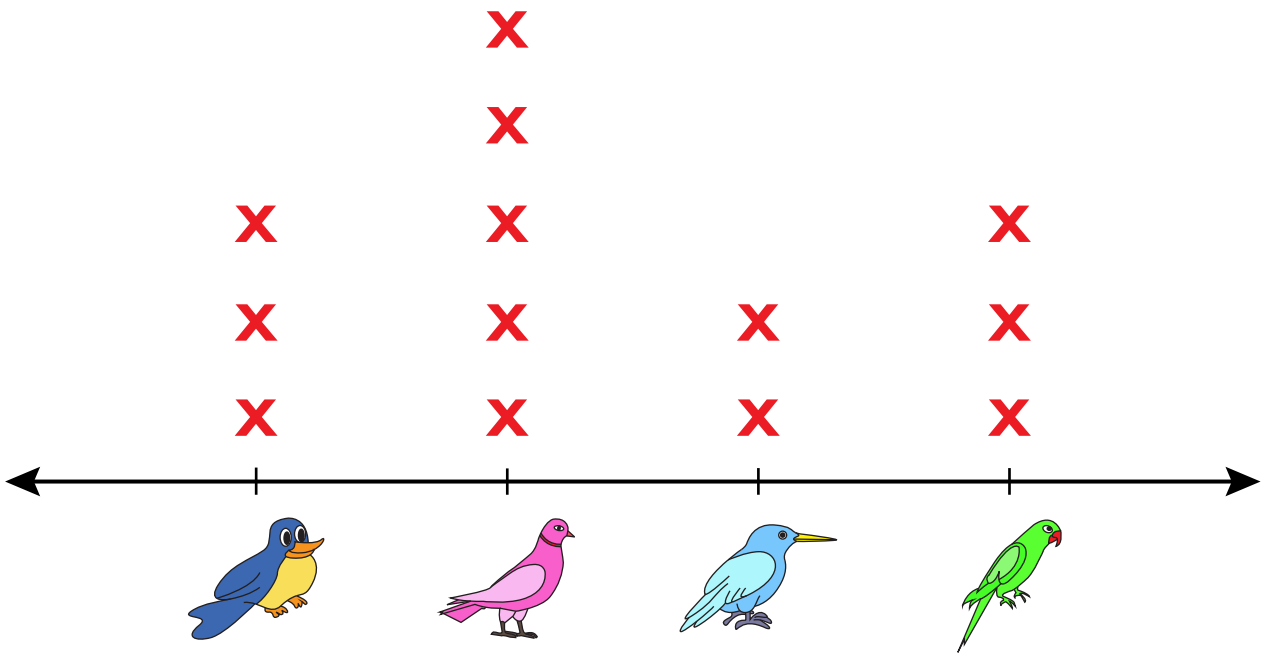

Birds