Name : _____

Long vs Short

Sheet 3

1.

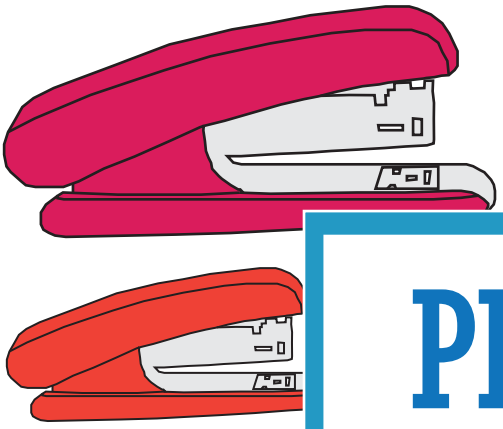

Which is shorter?

2.

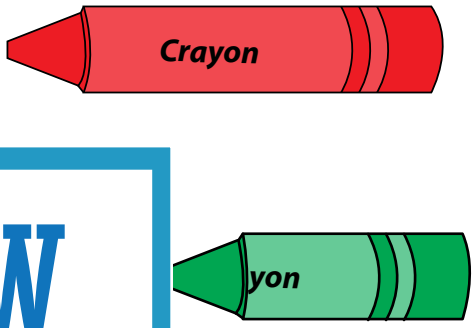

Which is longer?

3.

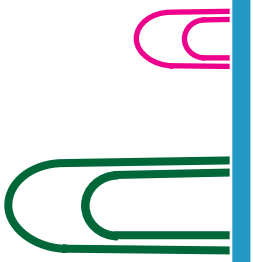

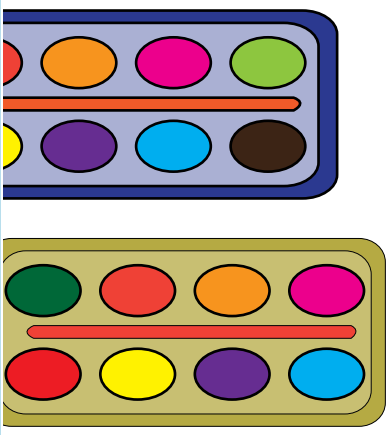

Which is l

h is shorter?

5.

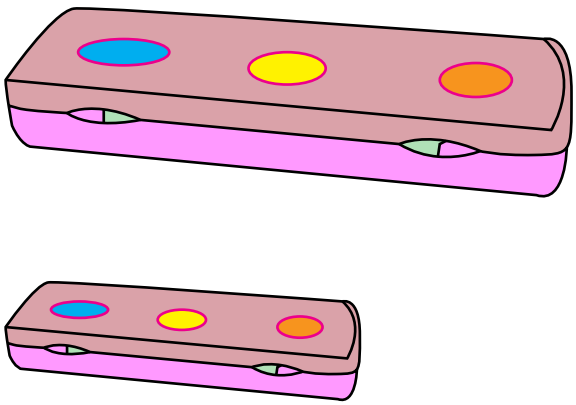

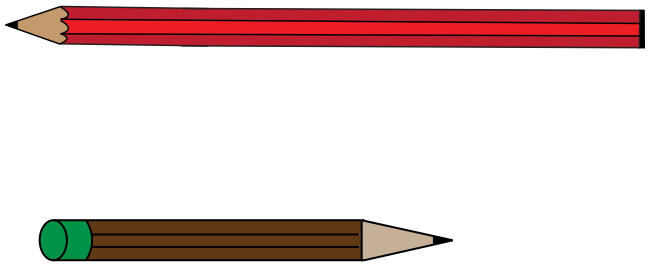

Which is

h is longer?

PREVIEW

Gain complete access to the largest collection of worksheets in all subjects!

Members, please log in to download this worksheet.

Not a member? Please sign up to gain complete access.

www.mathworksheets4kids.com

Name : _____

Answer Key

Long vs Short

Sheet 3

1.

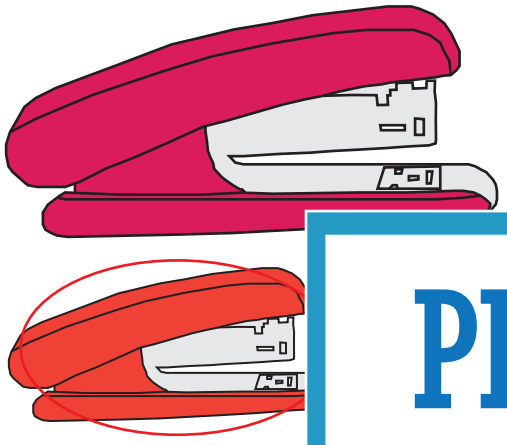

Which is shorter?

2.

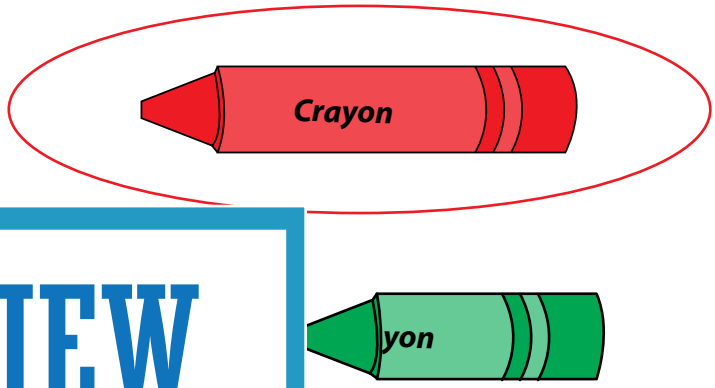

Which is longer?

3.

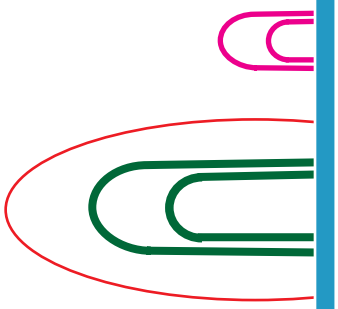

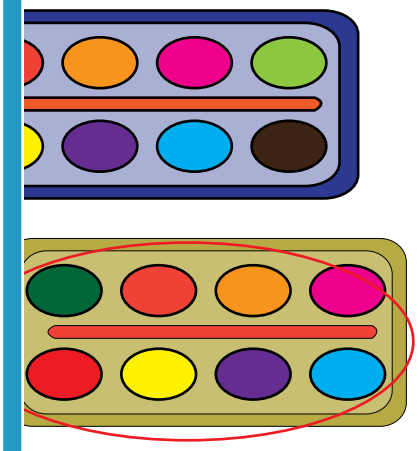

Which is l

h is shorter?

5.

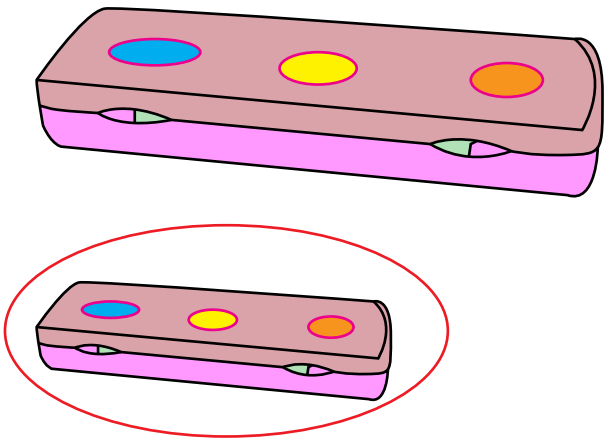

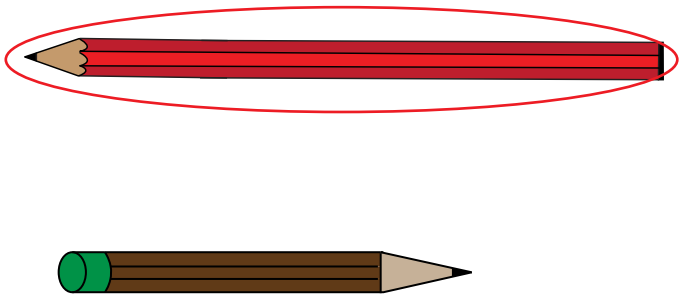

Which is

h is longer?

PREVIEW

Gain complete access to the largest collection of worksheets in all subjects!

Members, please log in to download this worksheet.

Not a member? Please sign up to gain complete access.

www.mathworksheets4kids.com