Name : _____

LONG vs SHORT

Sheet 3

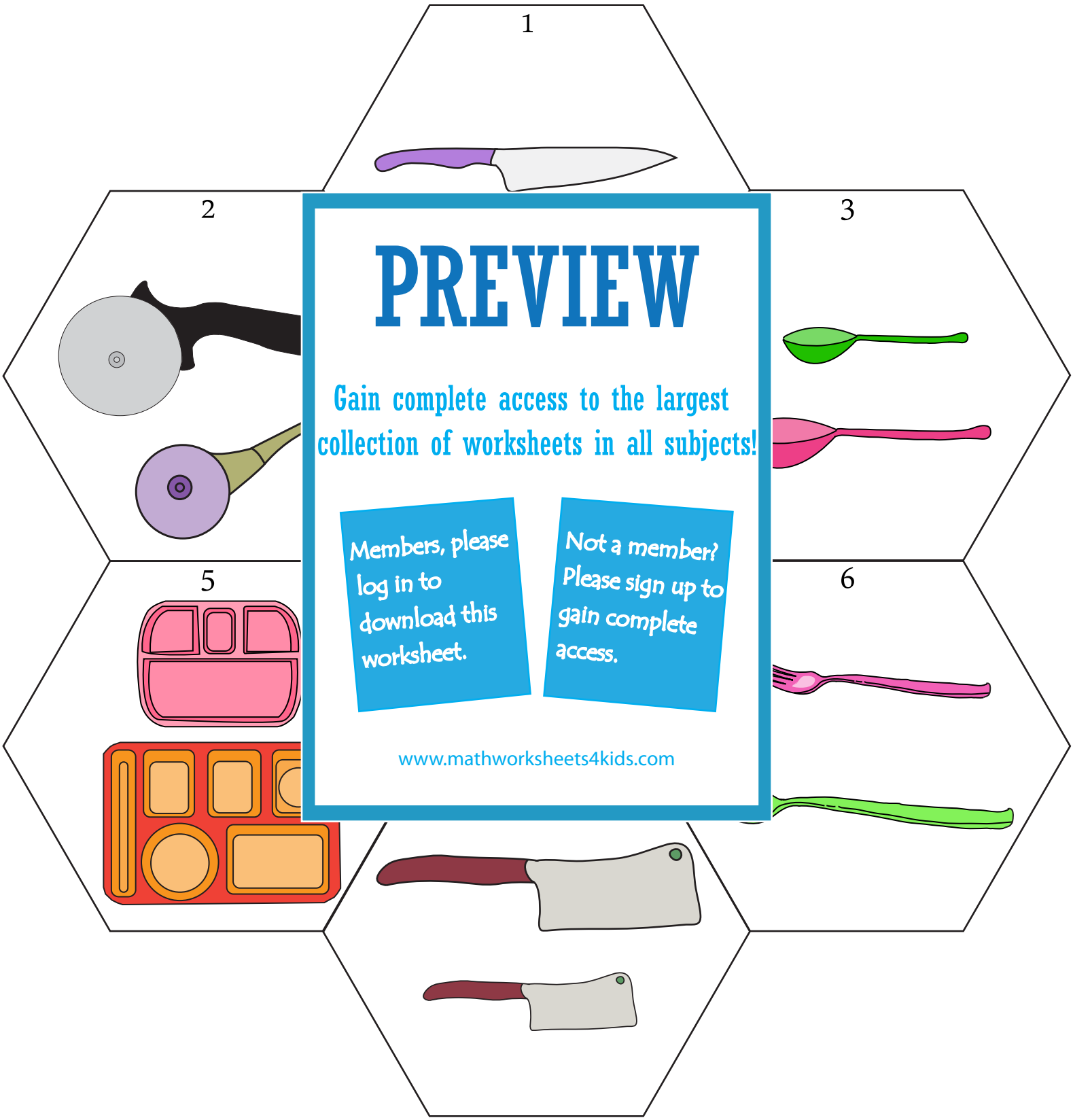

Tick the long object and cross out the short object in each section.

PREVIEW

Gain complete access to the largest collection of worksheets in all subjects!

Members, please log in to download this worksheet.

Not a member? Please sign up to gain complete access.

www.mathworksheets4kids.com

Name : _____

Answer Key

LONG vs SHORT

Sheet 3

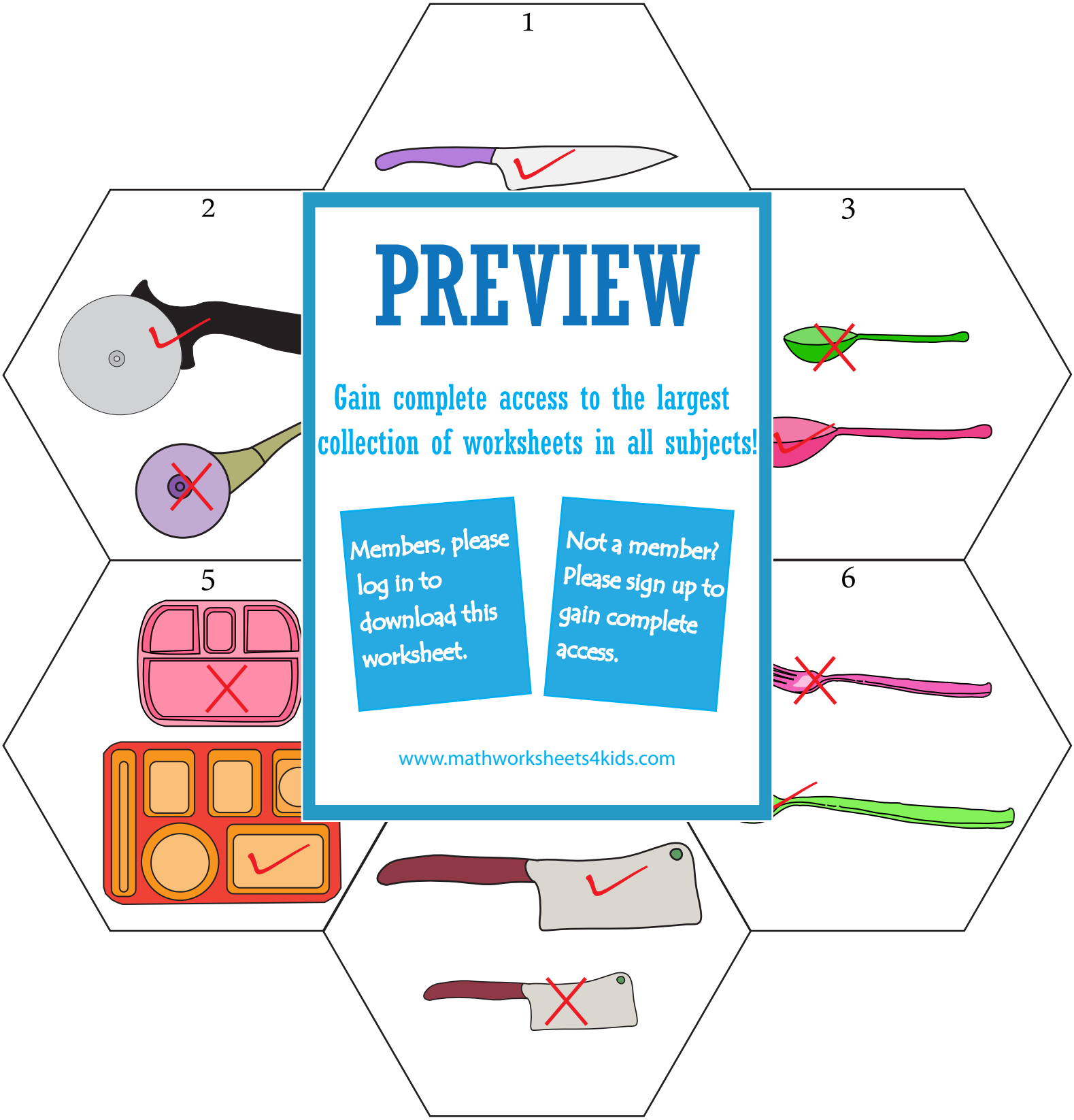

Tick the long object and cross out the short object in each section.

PREVIEW

Gain complete access to the largest collection of worksheets in all subjects!

Members, please log in to download this worksheet.

Not a member? Please sign up to gain complete access.

www.mathworksheets4kids.com