Name : _____

More vs. Fewest

Sheet 2

1) Check the group with the most bulbs.

a) 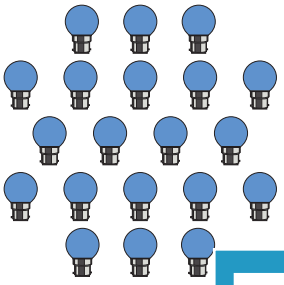

b) 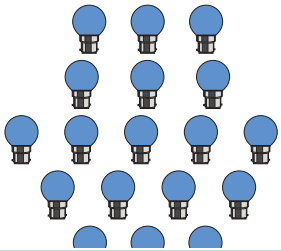

c) 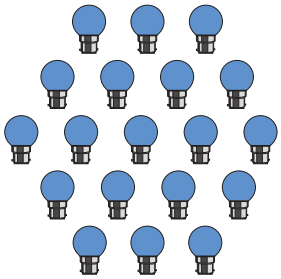

2) Check the group

a) 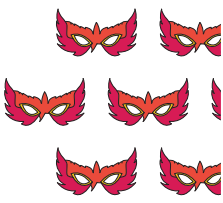

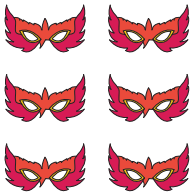

3) Check the group

a) 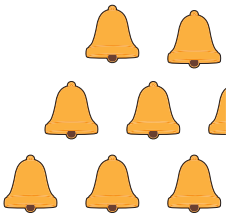

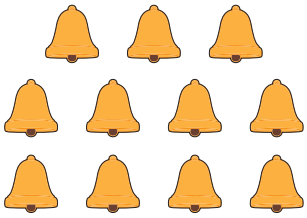

PREVIEW

Gain complete access to the largest collection of worksheets in all subjects!

Members, please log in to download this worksheet.

Not a member? Please sign up to gain complete access.

www.mathworksheets4kids.com

4) Check the group with the fewest bowls.

a) 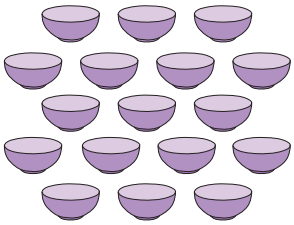

b) 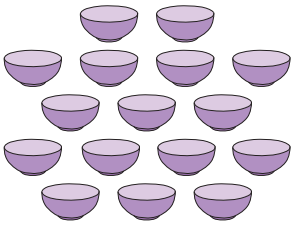

c) 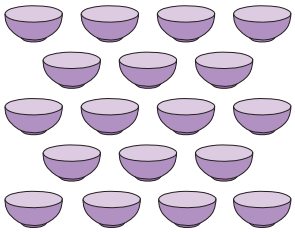