Name : _____

More vs Less

Sheet 1

1.

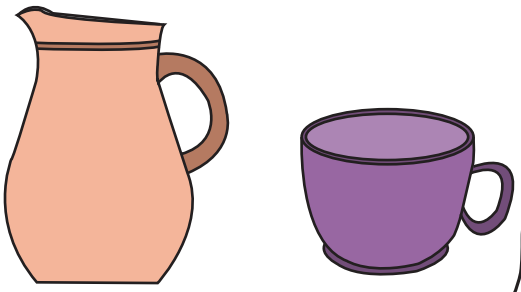

Tick the one that holds more liquid

2.

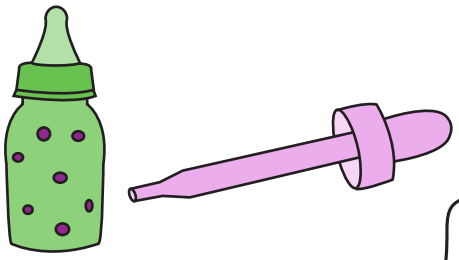

Tick the one that holds less liquid

3.

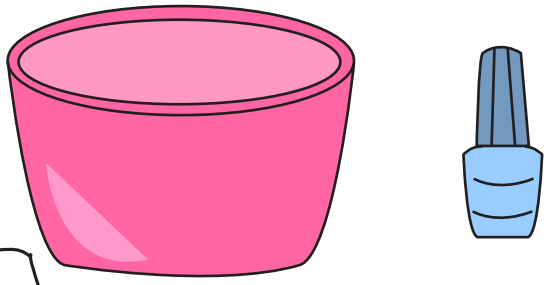

Tick the one that holds less liquid

4.

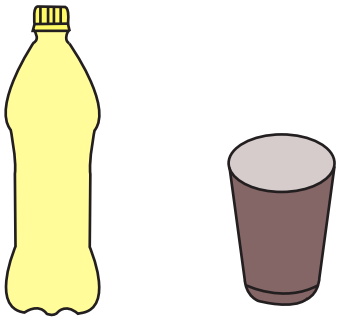

Tick the one that holds more liquid

5.

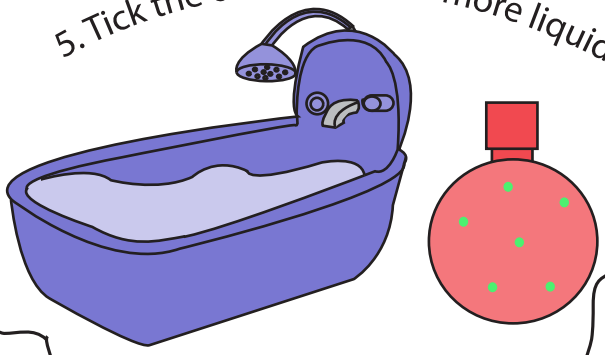

Tick the one that holds more liquid

6.

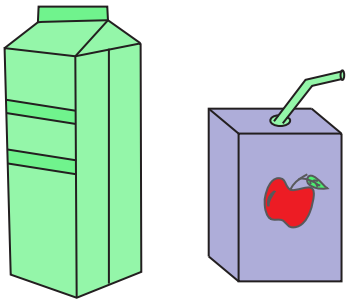

Tick the one that holds less liquid