Name: _____

Area Model Multiplication

Sheet 1

Key

★ = 100

★ = 10

★ = 1

Find the product using the value of each star given in the key.

1)

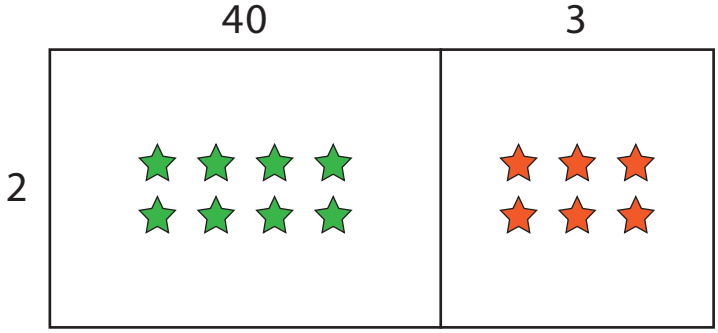

$43 \times 2 =$ _____

2)

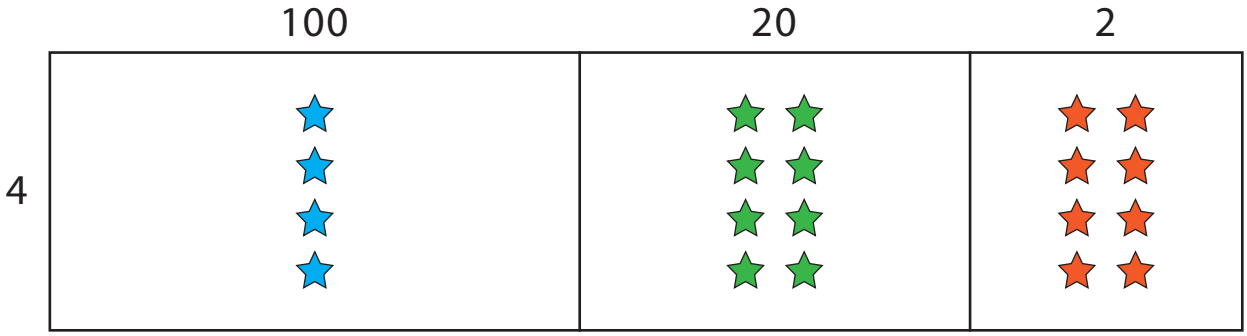

$122 \times 4 =$ _____

3)

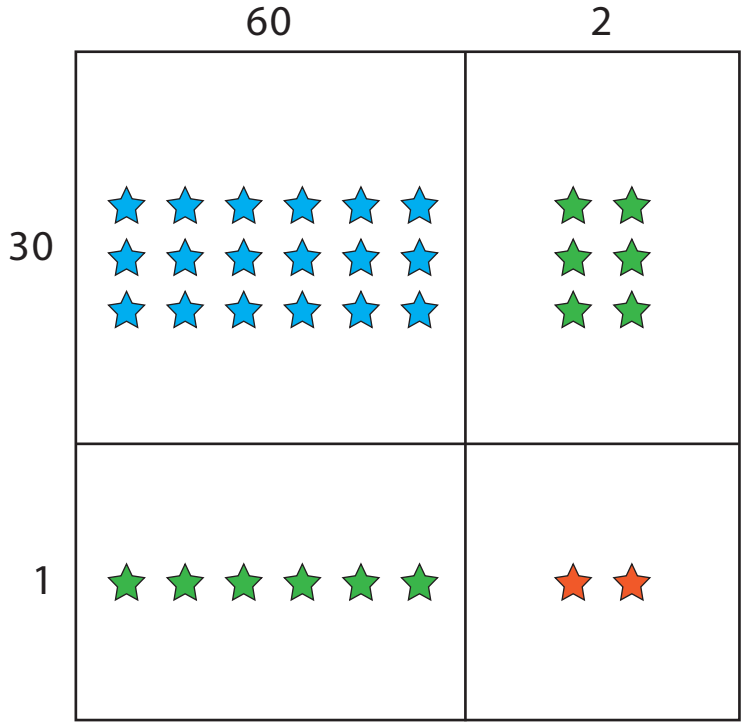

$62 \times 31 =$ _____

Name: _____ **Answer Key**

Area Model Multiplication

Sheet 1

Key
★ = 100
★ = 10
★ = 1

Find the product using the value of each star given in the key.

1)

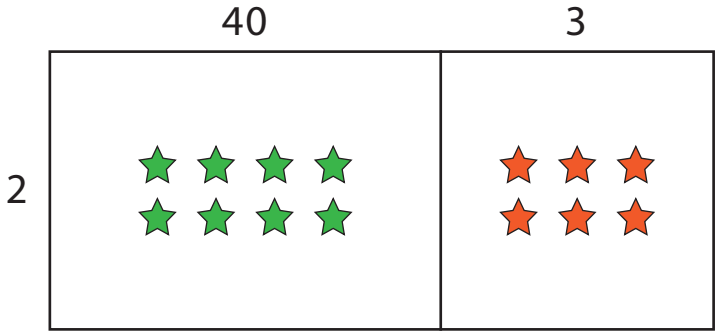

$43 \times 2 =$ **86**

2)

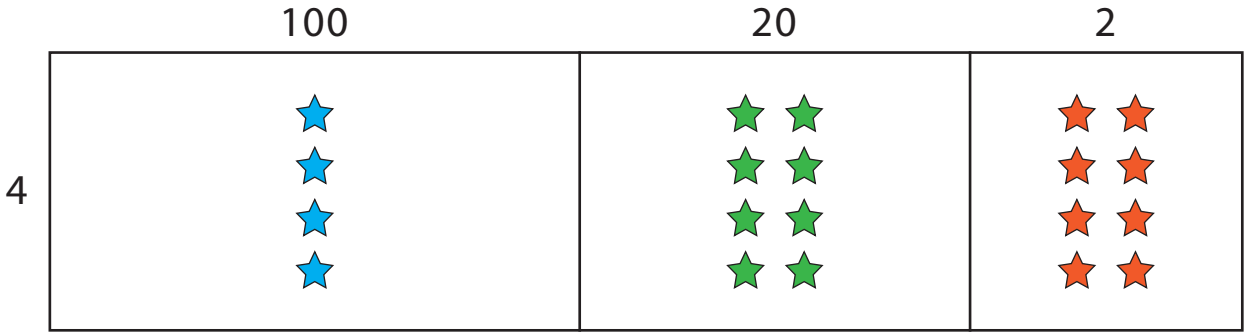

$122 \times 4 =$ **488**

3)

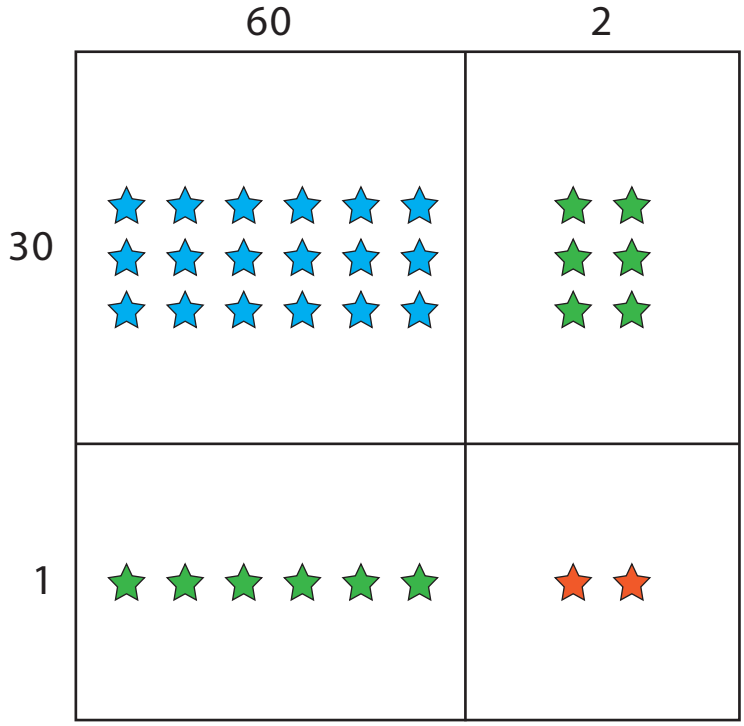

$62 \times 31 =$ **1,922**