Name: _____

Area Model Multiplication

Sheet 2

Key
★ = 100
★ = 10
★ = 1

Find the product using the value of each star given in the key.

1)

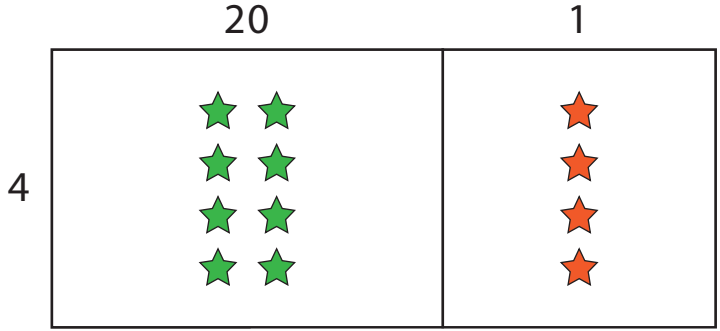

21 × 4 = _____

2)

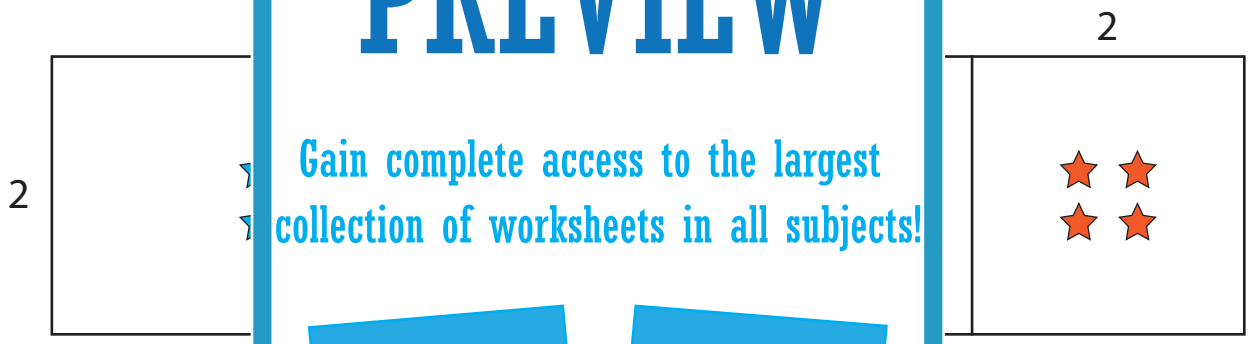

342 × 2 = ___

3)

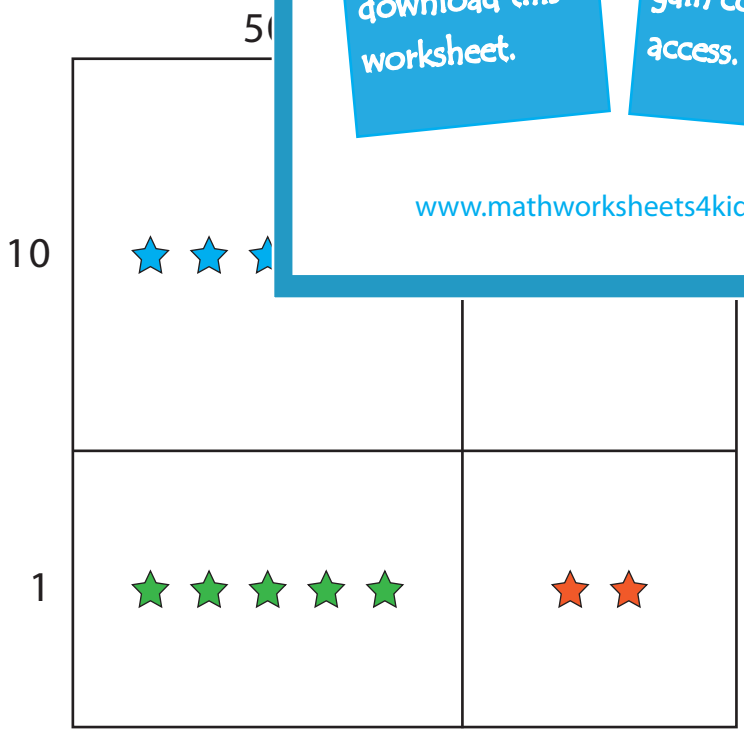

52 × 11 = ___

PREVIEW

Gain complete access to the largest collection of worksheets in all subjects!

Members, please log in to download this worksheet.

Not a member? Please sign up to gain complete access.

www.mathworksheets4kids.com

Name: _____ **Answer Key**

Area Model Multiplication

Sheet 2

Key
★ = 100
★ = 10
★ = 1

Find the product using the value of each star given in the key.

1)

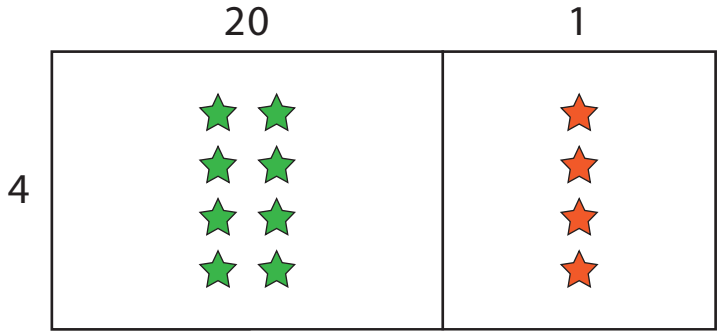

$21 \times 4 =$ **84**

2)

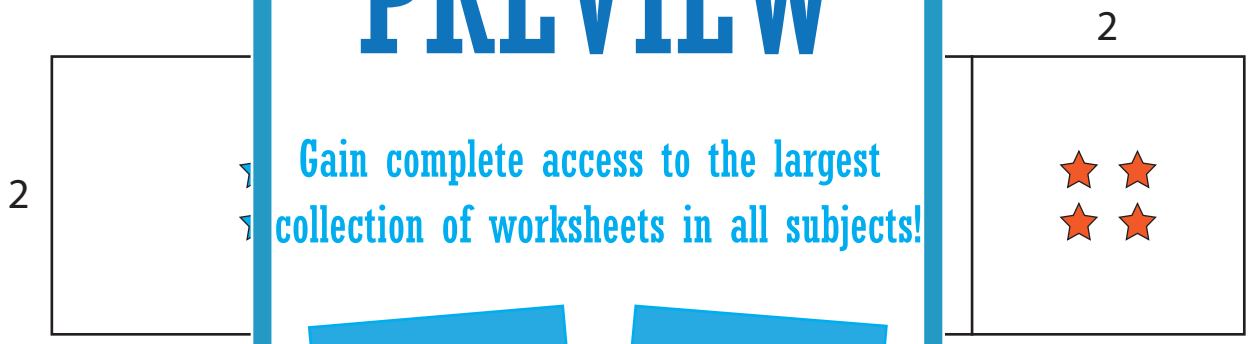

$342 \times 2 =$ ___

3)

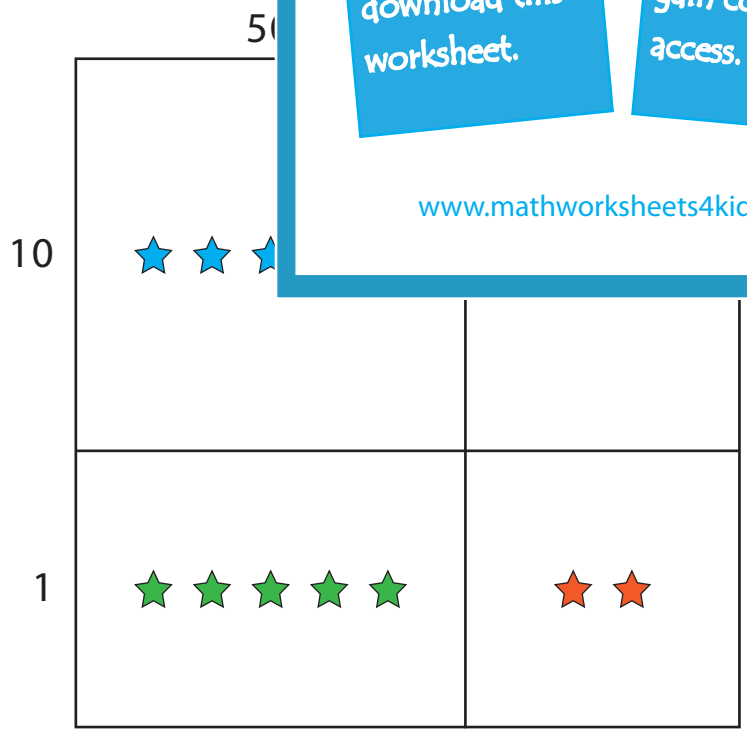

$52 \times 11 =$ ___

PREVIEW

Gain complete access to the largest collection of worksheets in all subjects!

Members, please log in to download this worksheet.

Not a member? Please sign up to gain complete access.

www.mathworksheets4kids.com