Name : _____

L2S1

Multiplication Sentence: Arrays

Write a multiplication sentence that describes each array.

1)

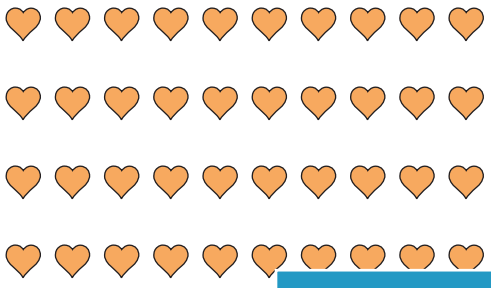

_____ × _____

2)

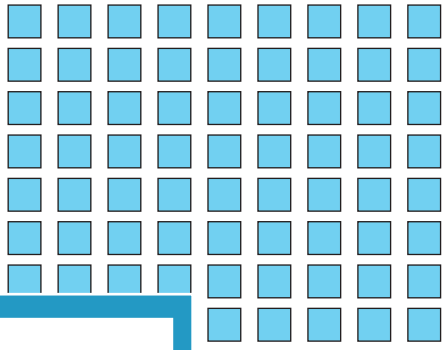

_____ = _____

3)

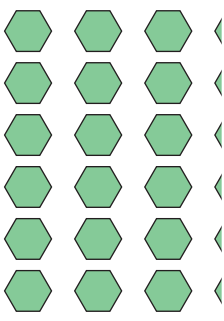

_____ × _____

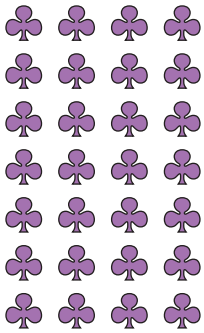

_____ = _____

5)

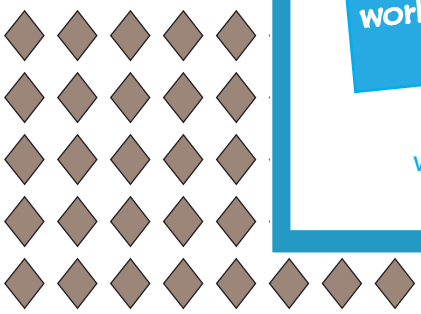

_____ × _____ = _____

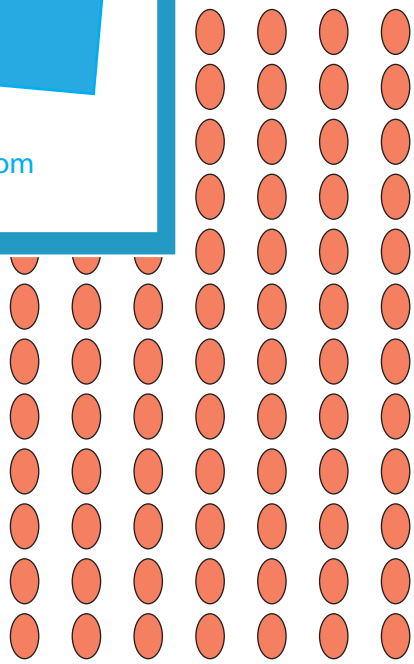

_____ × _____ = _____

7)

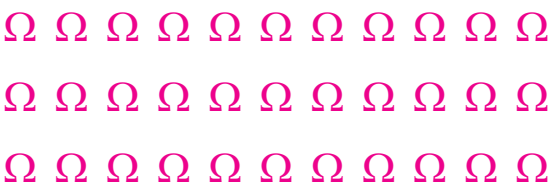

_____ × _____ = _____

PREVIEW

Gain complete access to the largest collection of worksheets in all subjects!

Members, please log in to download this worksheet.

Not a member? Please sign up to gain complete access.

www.mathworksheets4kids.com

Name : _____ **Answer Key**

L2S1

Multiplication Sentence: Arrays

Write a multiplication sentence that describes each array.

1) 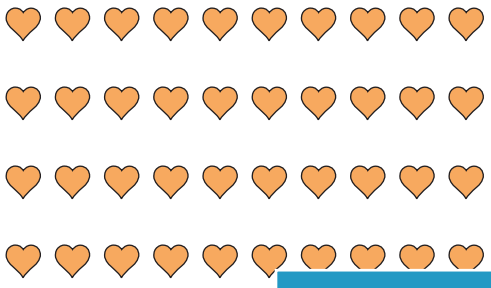

4 × 10

2) 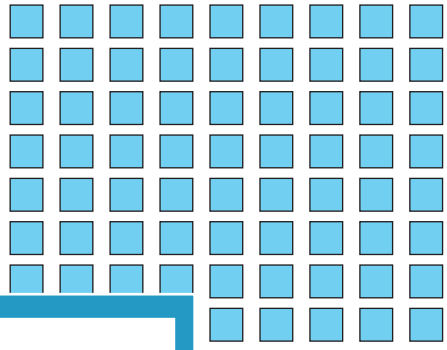

9 = 72

3) 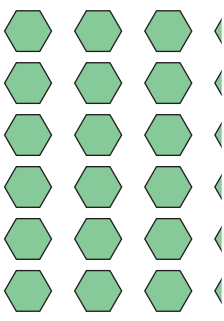

6 × 5

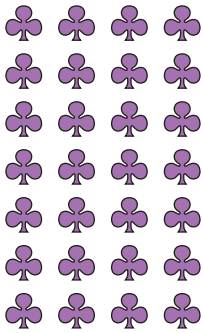

7 = 49

5) 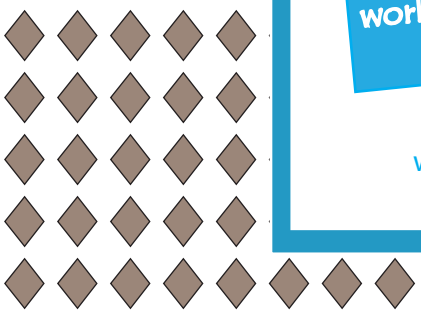

5 × 8 = 40

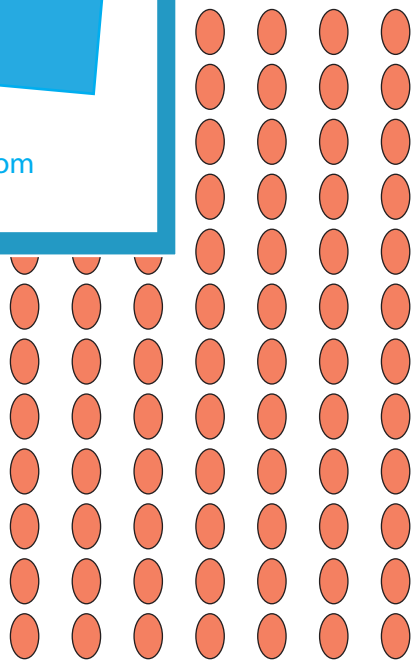

12 × 7 = 84

7) 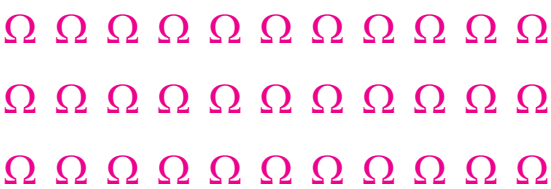

3 × 11 = 33

PREVIEW

Gain complete access to the largest collection of worksheets in all subjects!

Members, please log in to download this worksheet.

Not a member? Please sign up to gain complete access.

www.mathworksheets4kids.com