Name : _____

L2S3

Multiplication Sentence: Arrays

Write a multiplication sentence that describes each array.

1)

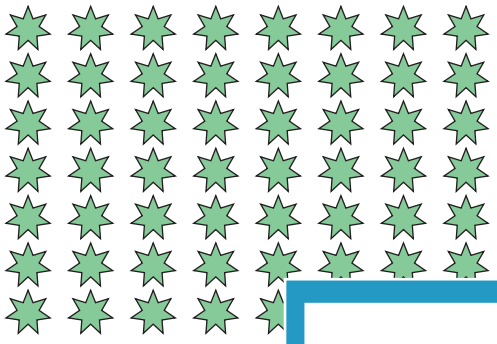

_____ × _____

2)

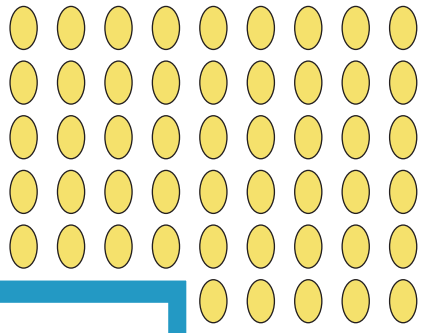

_____ = _____

3)

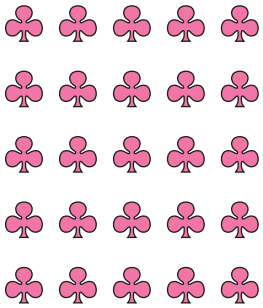

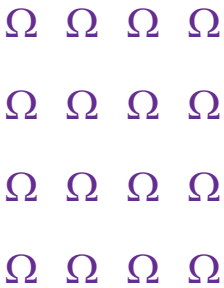

_____ × _____

_____ = _____

5)

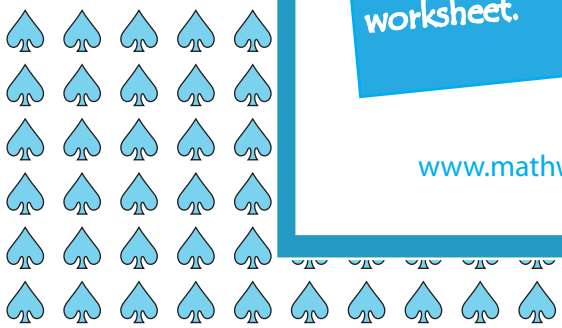

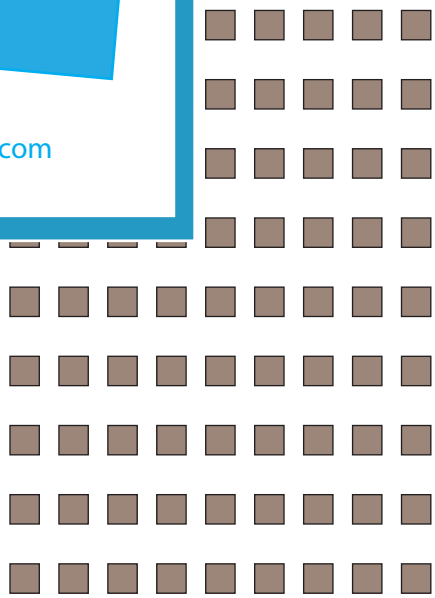

_____ × _____ = _____

_____ × _____ = _____

7)

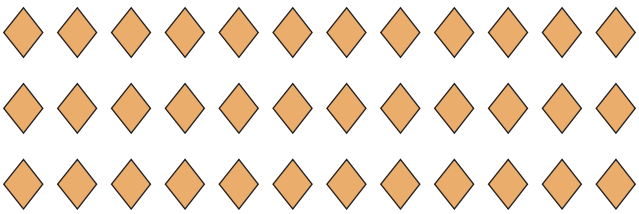

_____ × _____ = _____

PREVIEW

Gain complete access to the largest collection of worksheets in all subjects!

Members, please log in to download this worksheet.

Not a member? Please sign up to gain complete access.

www.mathworksheets4kids.com

Name : _____ **Answer Key**

L2S3

Multiplication Sentence: Arrays

Write a multiplication sentence that describes each array.

1)

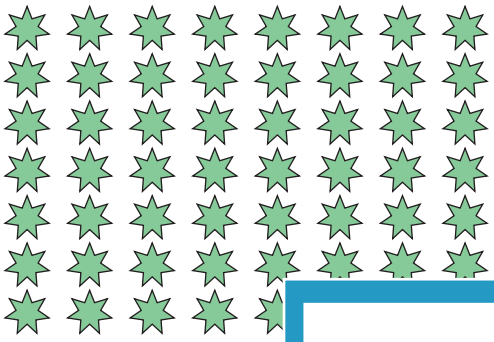

7 × 8

2)

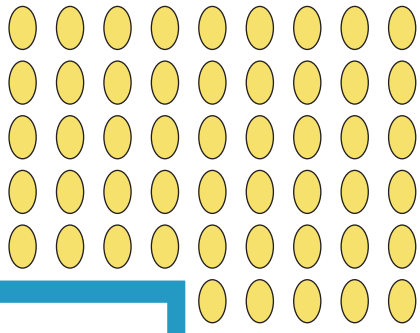

9 = 54

3)

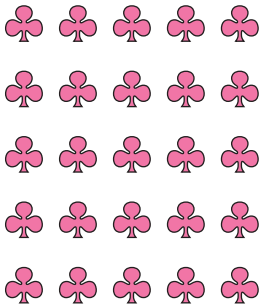

5 × 9

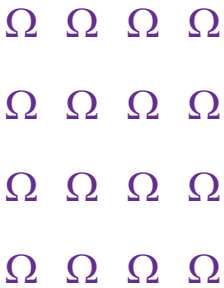

7 = 28

5)

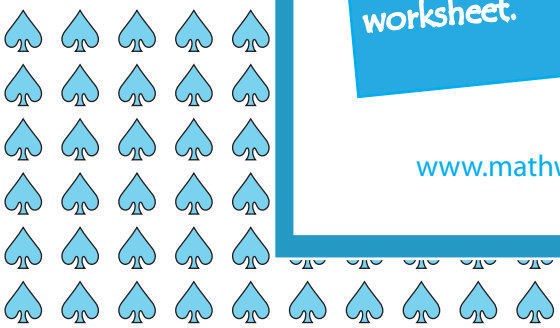

6 × 10 = 60

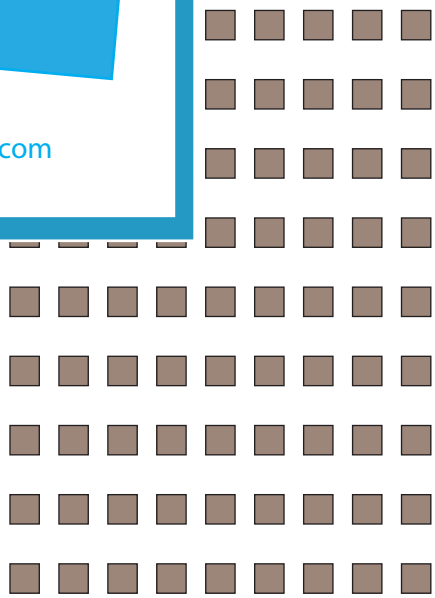

9 × 9 = 81

7)

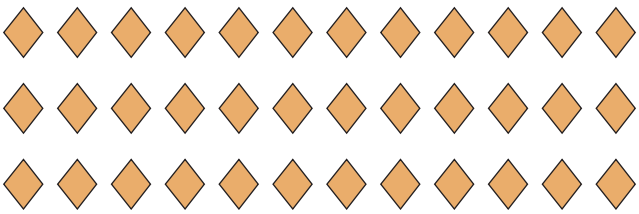

3 × 12 = 36

PREVIEW

Gain complete access to the largest collection of worksheets in all subjects!

Members, please log in to download this worksheet.

Not a member? Please sign up to gain complete access.

www.mathworksheets4kids.com