Name : _____

# Addition Sentence - Missing Numbers

3addends-thousandth: S5

Complete the addition sentence that describes each model.

1)

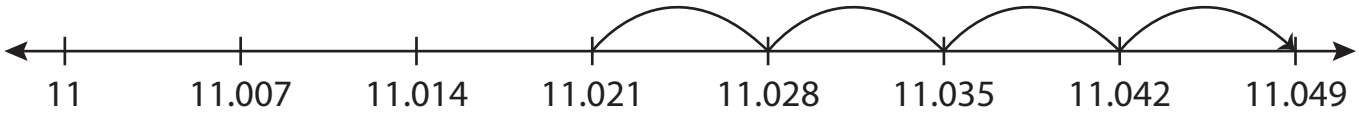


11.021 + 0.007 + 0.021 = _____

2)

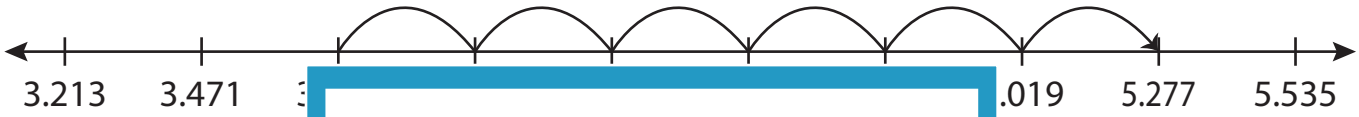


_____

3)

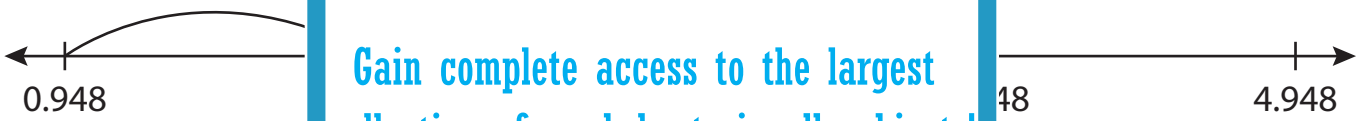


0.948

4)

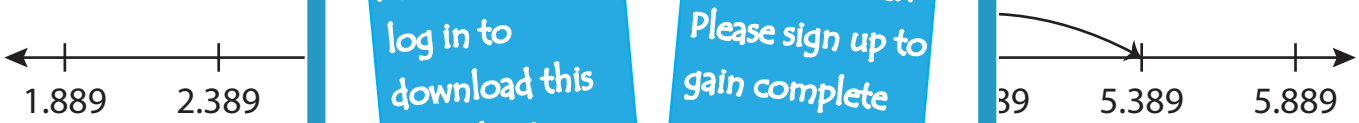


2.889

5)

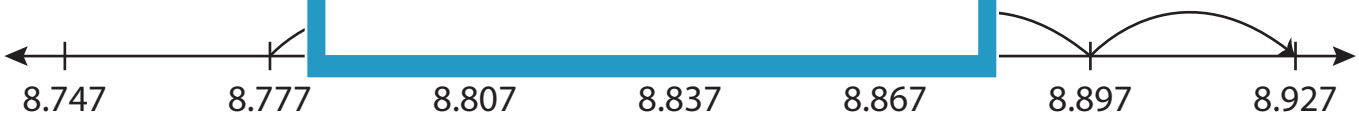


8.777 + _____ + 0.09 = 8.927

6)

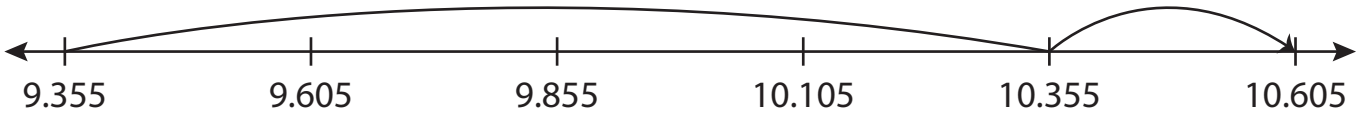


_____ + 1 + 0.25 = 10.605

PREVIEW

Gain complete access to the largest collection of worksheets in all subjects!

Members, please log in to download this worksheet.

Not a member? Please sign up to gain complete access.

www.mathworksheets4kids.com

Name : _____

**Answer key**

# Addition Sentence - Missing Numbers

3addends-thousandth: S5

Complete the addition sentence that describes each model.

1)

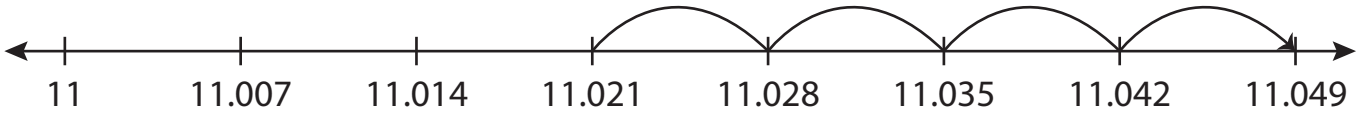


11.021 + 0.007 + 0.021 = **11.049**

2)

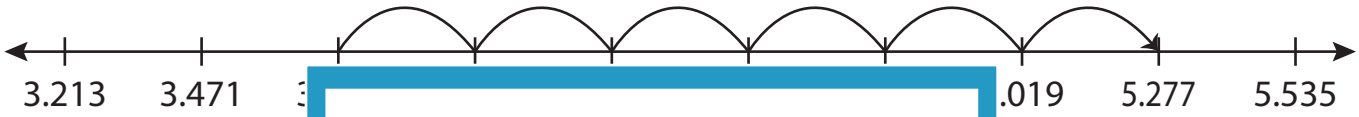


**3.729**

3)

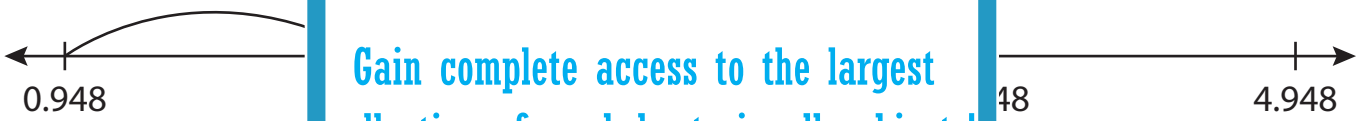


0.948

4)

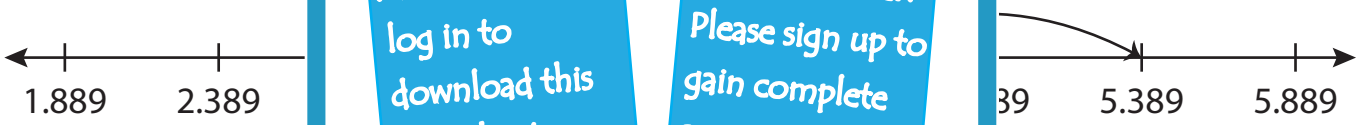


2.889

5)

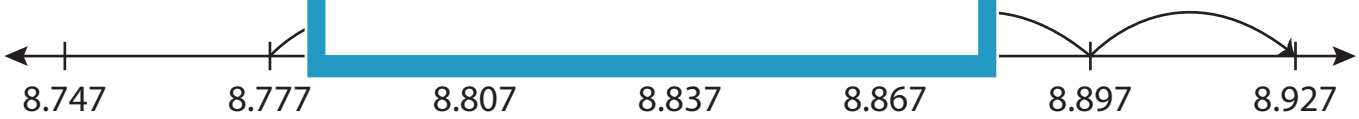


8.777 + **0.06** + 0.09 = 8.927

6)

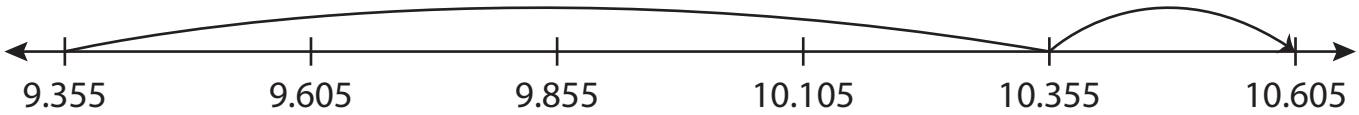


**9.355** + 1 + 0.25 = 10.605

PREVIEW

Gain complete access to the largest collection of worksheets in all subjects!

Members, please log in to download this worksheet.

Not a member? Please sign up to gain complete access.

www.mathworksheets4kids.com