Name : _____

Subtraction Sentence - Missing Numbers

Hundredth: S2

Complete the subtraction sentence that describes each model.

1)

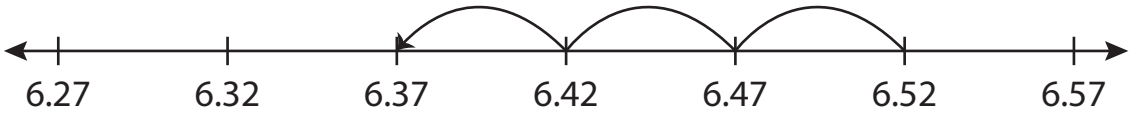

6.52 – _____ = 6.37

2)

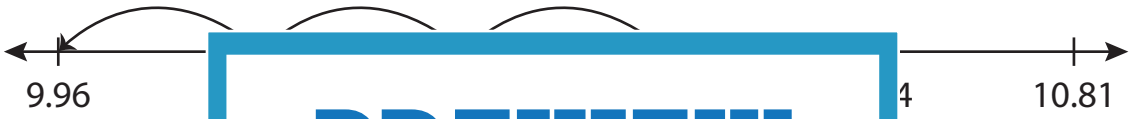

3)

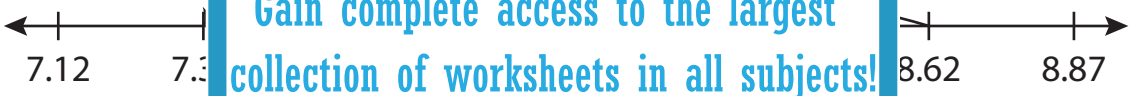

4)

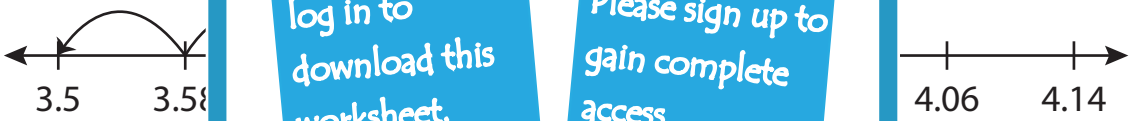

5)

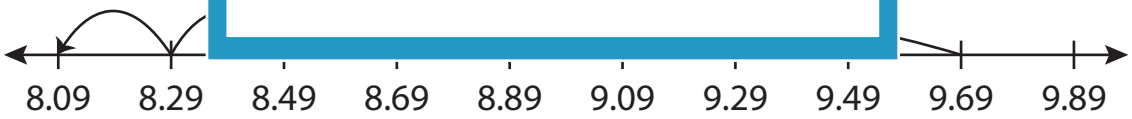

9.69 – 1.6 = _____

6)

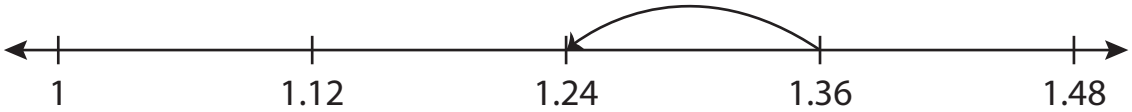

_____ – 0.12 = 1.24

PREVIEW

Gain complete access to the largest collection of worksheets in all subjects!

Members, please log in to download this worksheet.

Not a member? Please sign up to gain complete access.

www.mathworksheets4kids.com

Name : _____

Answer key

Subtraction Sentence - Missing Numbers

Hundredth: S2

Complete the subtraction sentence that describes each model.

1)

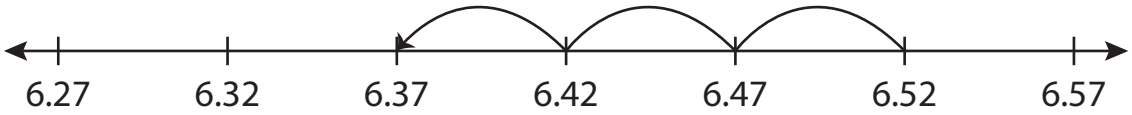

6.52 – **0.15** = 6.37

2)

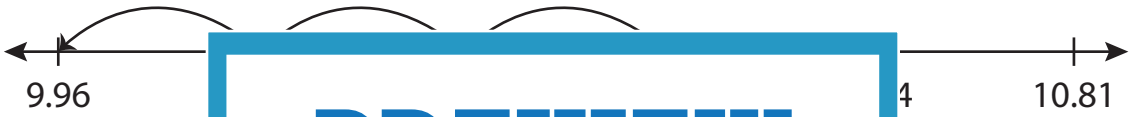

3)

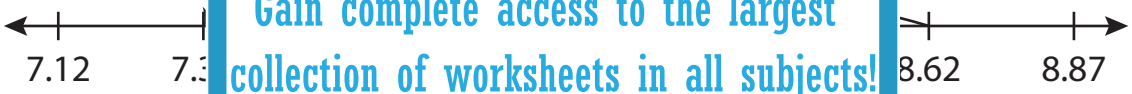

4)

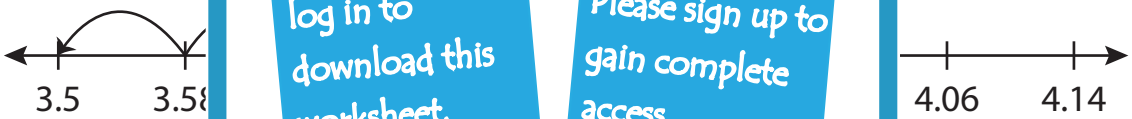

5)

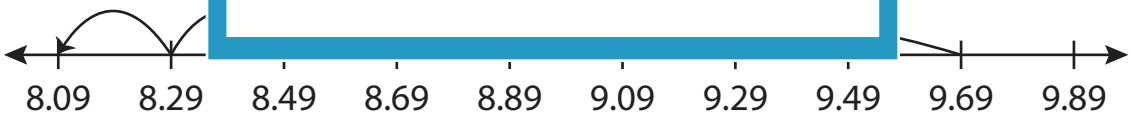

9.69 – 1.6 = **8.09**

6)

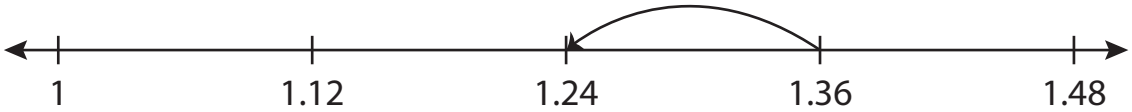

1.36 – 0.12 = 1.24

PREVIEW

Gain complete access to the largest collection of worksheets in all subjects!

Members, please log in to download this worksheet.

Not a member? Please sign up to gain complete access.

www.mathworksheets4kids.com