Name : _____

Subtraction Sentence - Missing Numbers

Hundredth: S4

Complete the subtraction sentence that describes each model.

1)

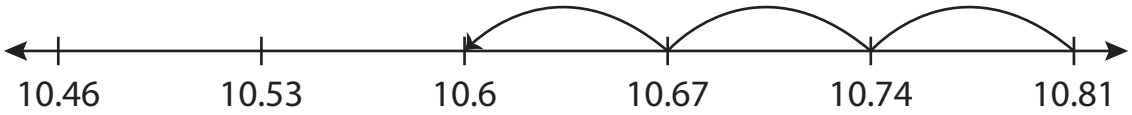

_____ – 0.21 = 10.6

2)

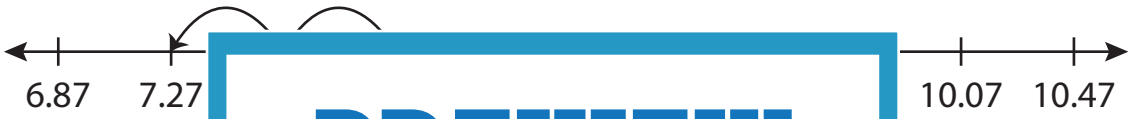

3)

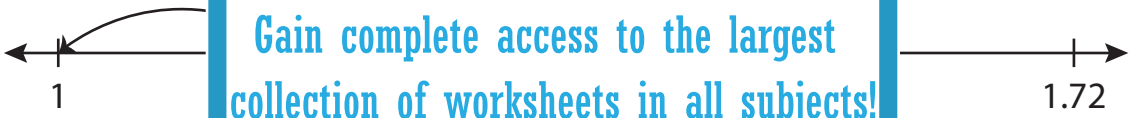

4)

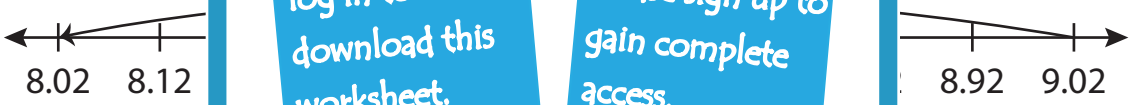

5)

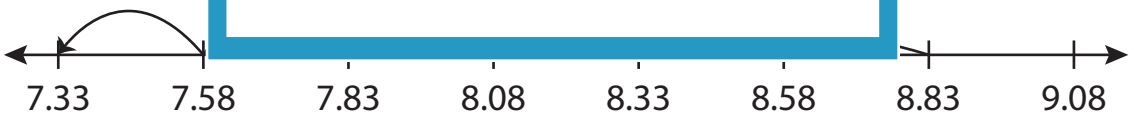

8.83 – _____ = 7.33

6)

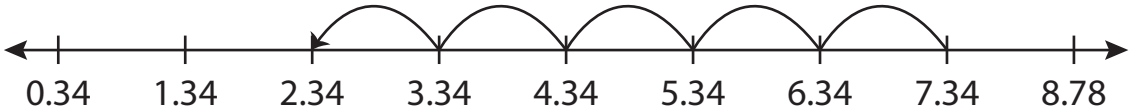

_____ – 5 = 2.34

PREVIEW

Gain complete access to the largest collection of worksheets in all subjects!

Members, please log in to download this worksheet.

Not a member? Please sign up to gain complete access.

www.mathworksheets4kids.com

Name : _____

Answer key

Subtraction Sentence - Missing Numbers

Hundredth: S4

Complete the subtraction sentence that describes each model.

1)

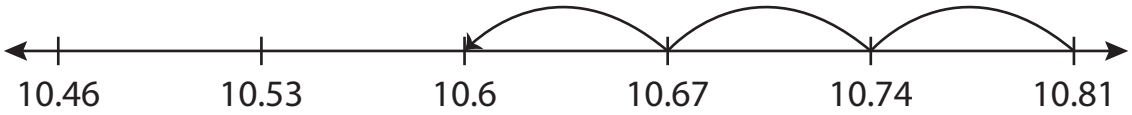

10.81 – 0.21 = 10.6

2)

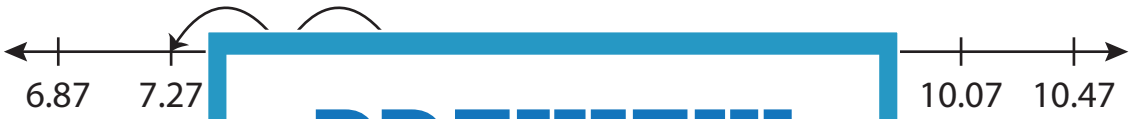

3)

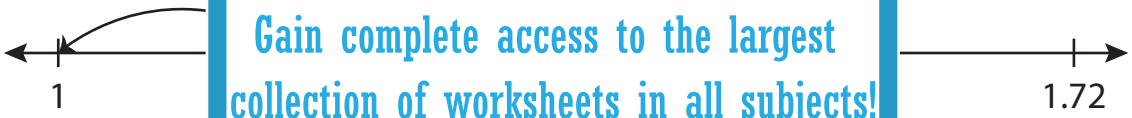

4)

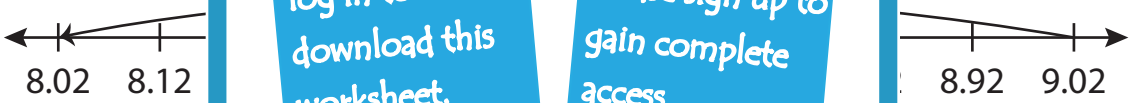

5)

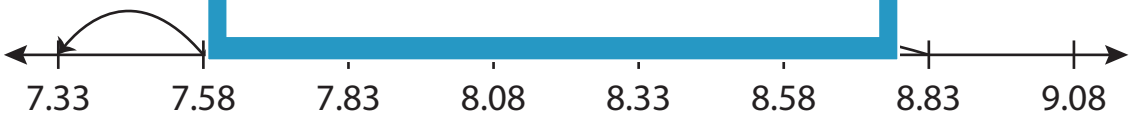

8.83 – **1.5** = 7.33

6)

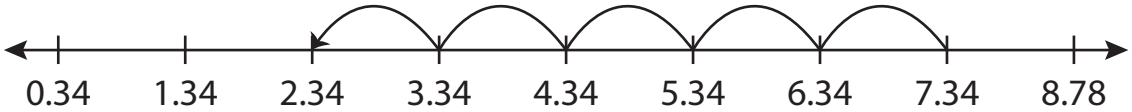

7.34 – 5 = 2.34

PREVIEW

Gain complete access to the largest collection of worksheets in all subjects!

Members, please log in to download this worksheet.

Not a member? Please sign up to gain complete access.

www.mathworksheets4kids.com