Name : _____ Score : _____

Multiplication Sentence - Missing Numbers

T1S2

Complete the multiplication sentence that describes each model.

1) 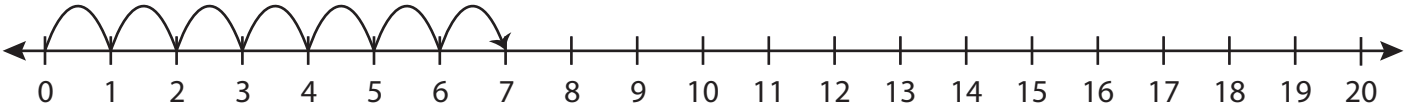

_____ × 1 = 7

2) 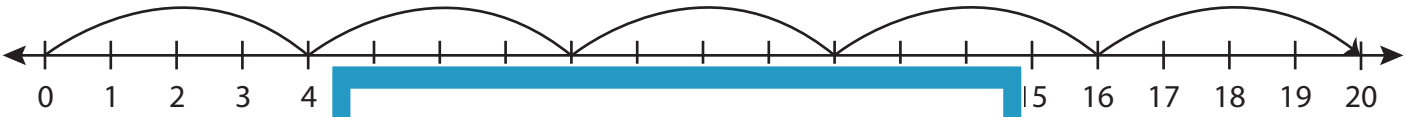

5

3) 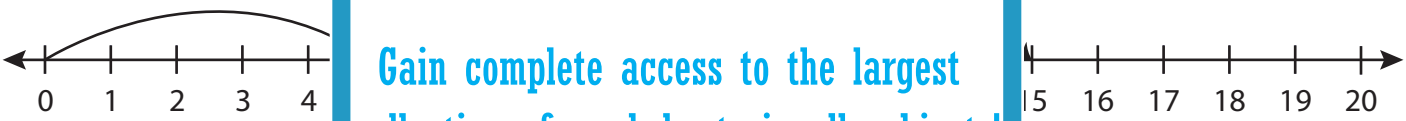

3

4) 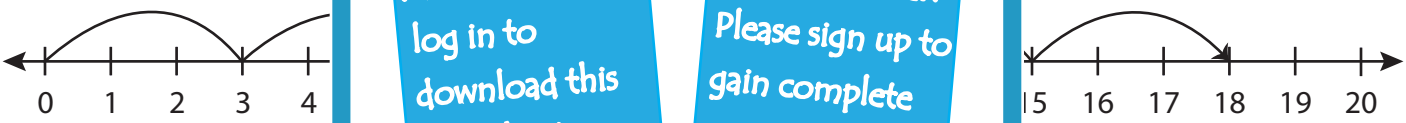

_____

5) 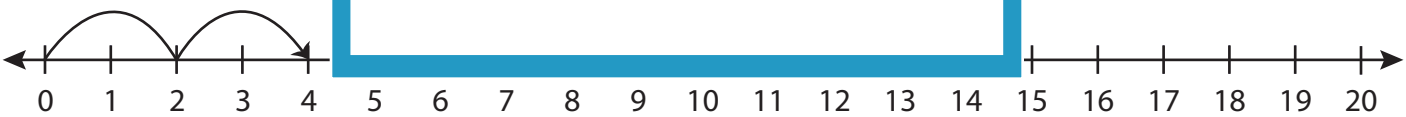

2 × _____ = 4

6) 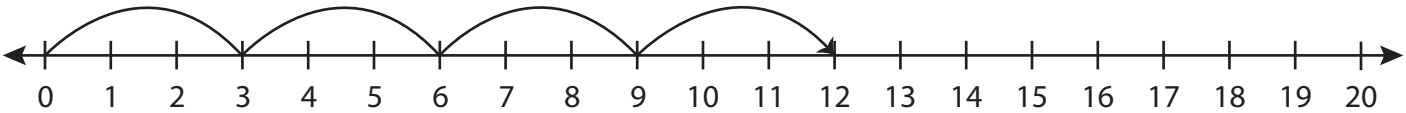

_____ × 3 = 12

PREVIEW

Gain complete access to the largest collection of worksheets in all subjects!

Members, please log in to download this worksheet.

Not a member? Please sign up to gain complete access.

www.mathworksheets4kids.com

Name : _____ Score : _____

Answer key

Multiplication Sentence - Missing Numbers

T1S2

Complete the multiplication sentence that describes each model.

1) 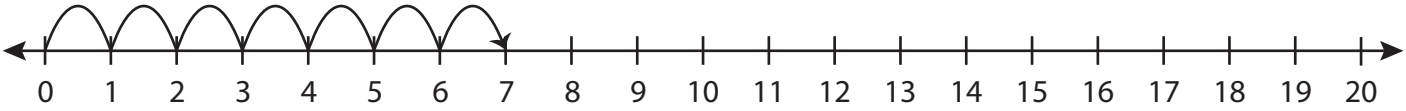

7 × 1 = 7

2) 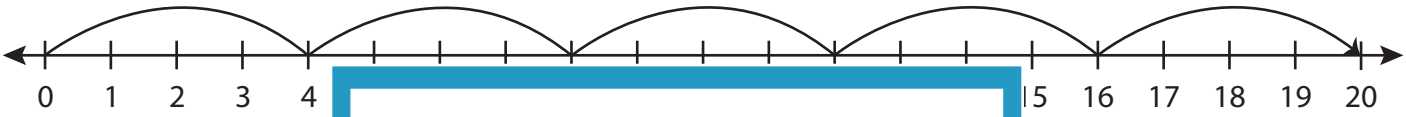

5

3) 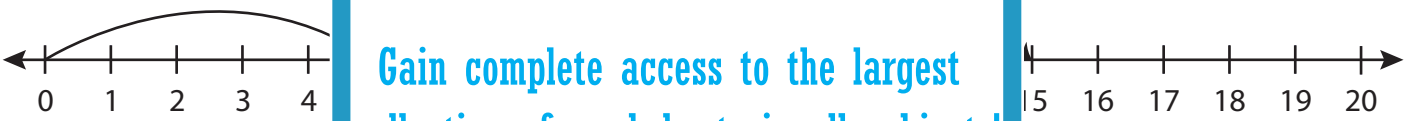

3

4) 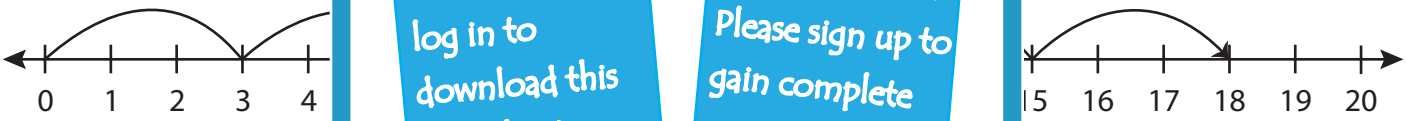

6

5) 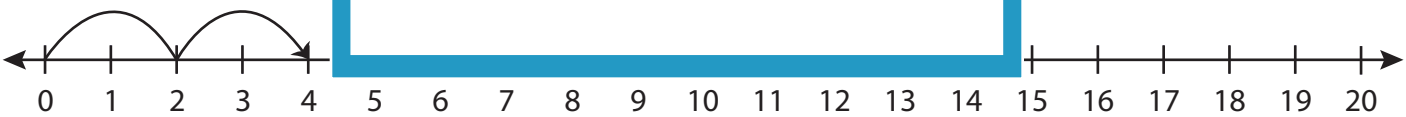

2 × **2** = 4

6) 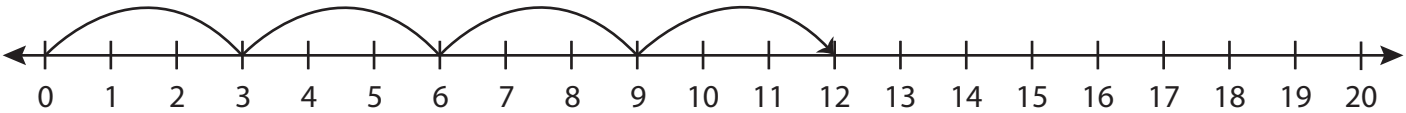

4 × 3 = 12

PREVIEW

Gain complete access to the largest collection of worksheets in all subjects!

Members, please log in to download this worksheet.

Not a member? Please sign up to gain complete access.

www.mathworksheets4kids.com