Name : _____

All quadrants: S4

Ordered Pairs

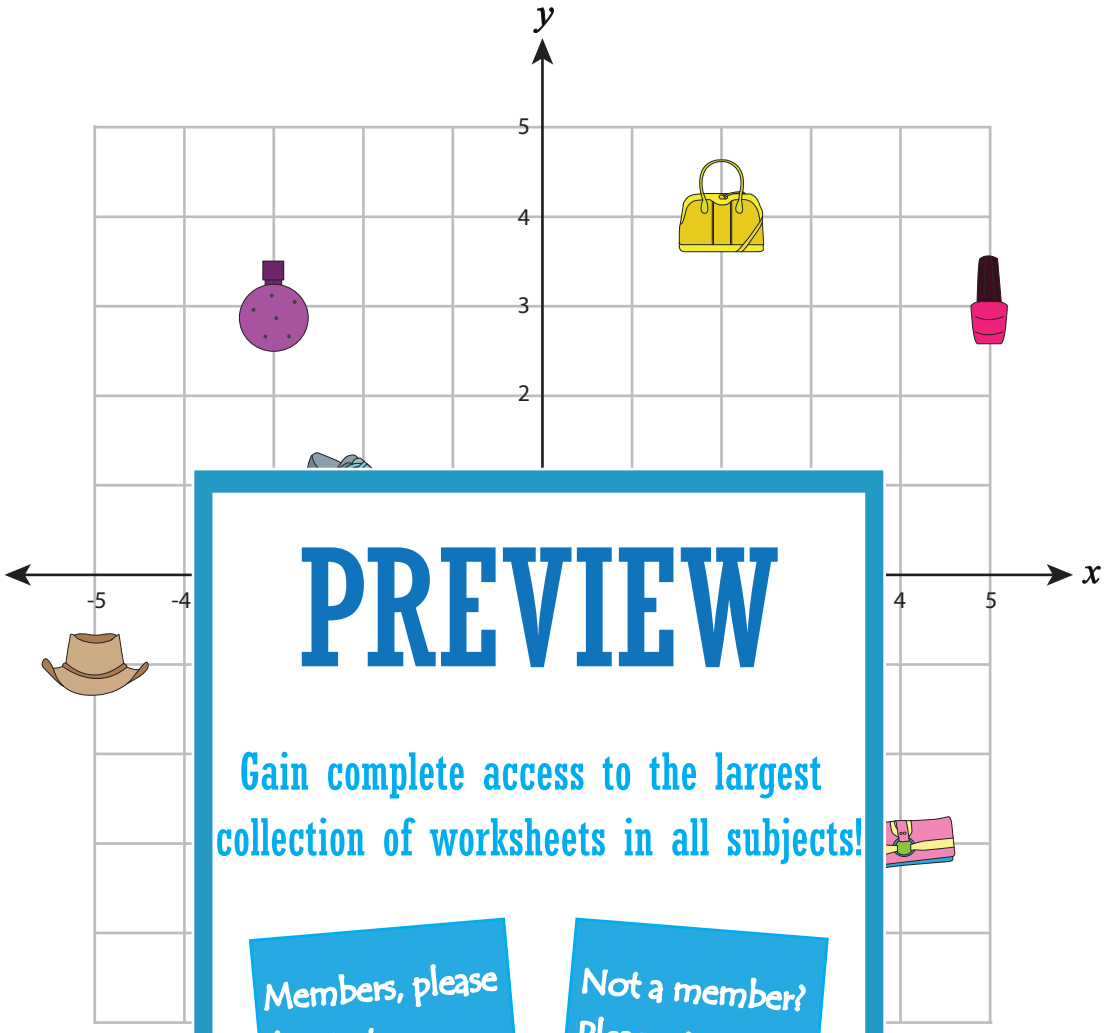

PREVIEW

Gain complete access to the largest collection of worksheets in all subjects!

Members, please log in to download this worksheet.

Not a member? Please sign up to gain complete access.

www.mathworksheets4kids.com

A) Write the ordered pair f ... ed at each ordered pair.

1) 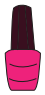 _____

2) 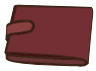 _____

3) 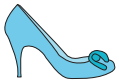 _____

4) 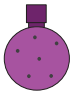 _____

5) 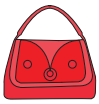 _____

7) (2, 4) _____

8) (-2, 1) _____

9) (4, -3) _____

10) (-5, -1) _____

Name : _____

Answer Key

Ordered Pairs

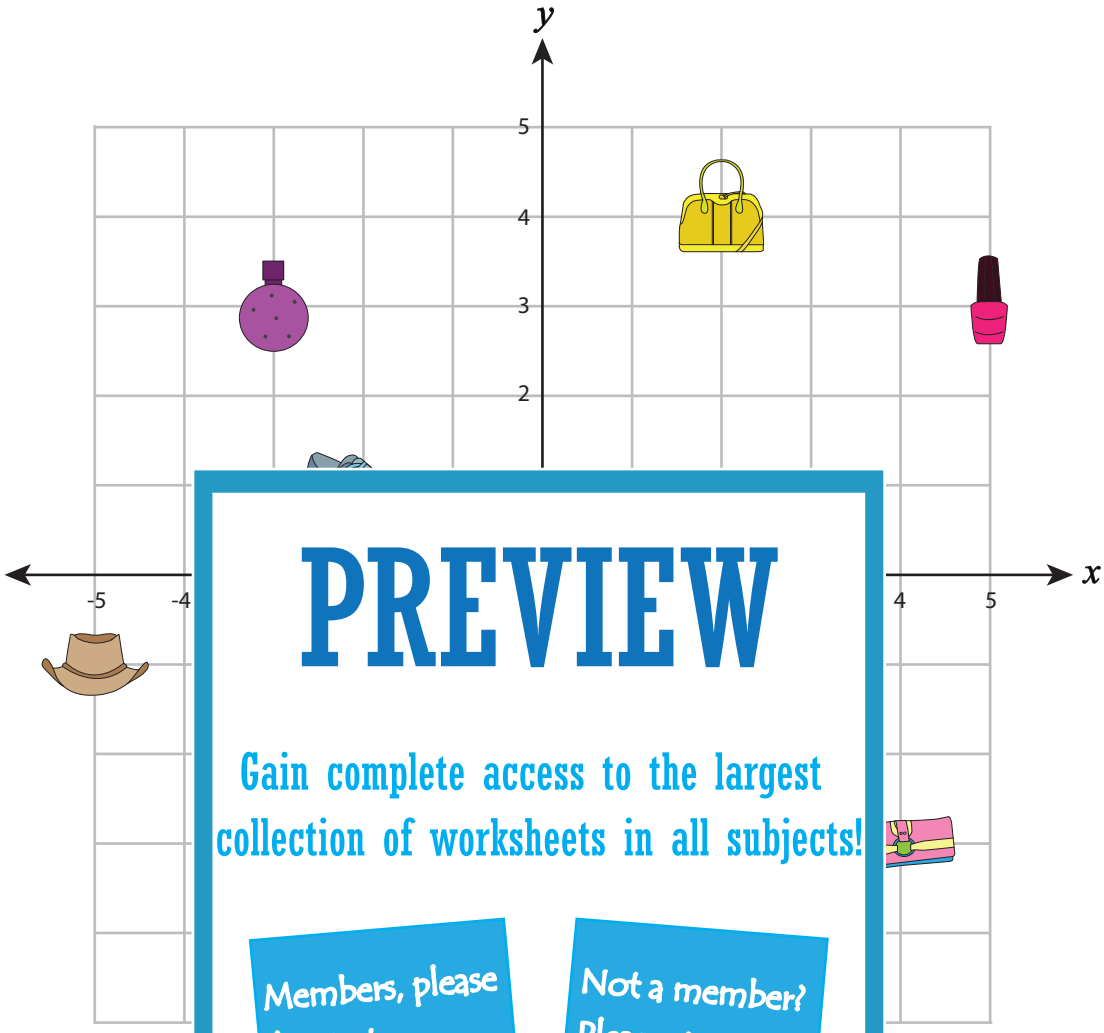

All quadrants: S4

PREVIEW

Gain complete access to the largest collection of worksheets in all subjects!

Members, please log in to download this worksheet.

Not a member? Please sign up to gain complete access.

www.mathworksheets4kids.com

A) Write the ordered pair f ... ed at each ordered pair.

1) 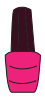 (... Sunglasses

2) 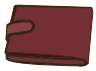 (-1, -3) 7) (2, 4) Handbag

3) 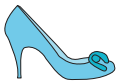 (1, -4) 8) (-2, 1) Shoe

4) 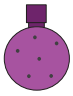 (-3, 3) 9) (4, -3) Wallet

5) 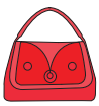 (3, -2) 10) (-5, -1) Hat