Name : _____

Positive: S4

Ordered Pairs

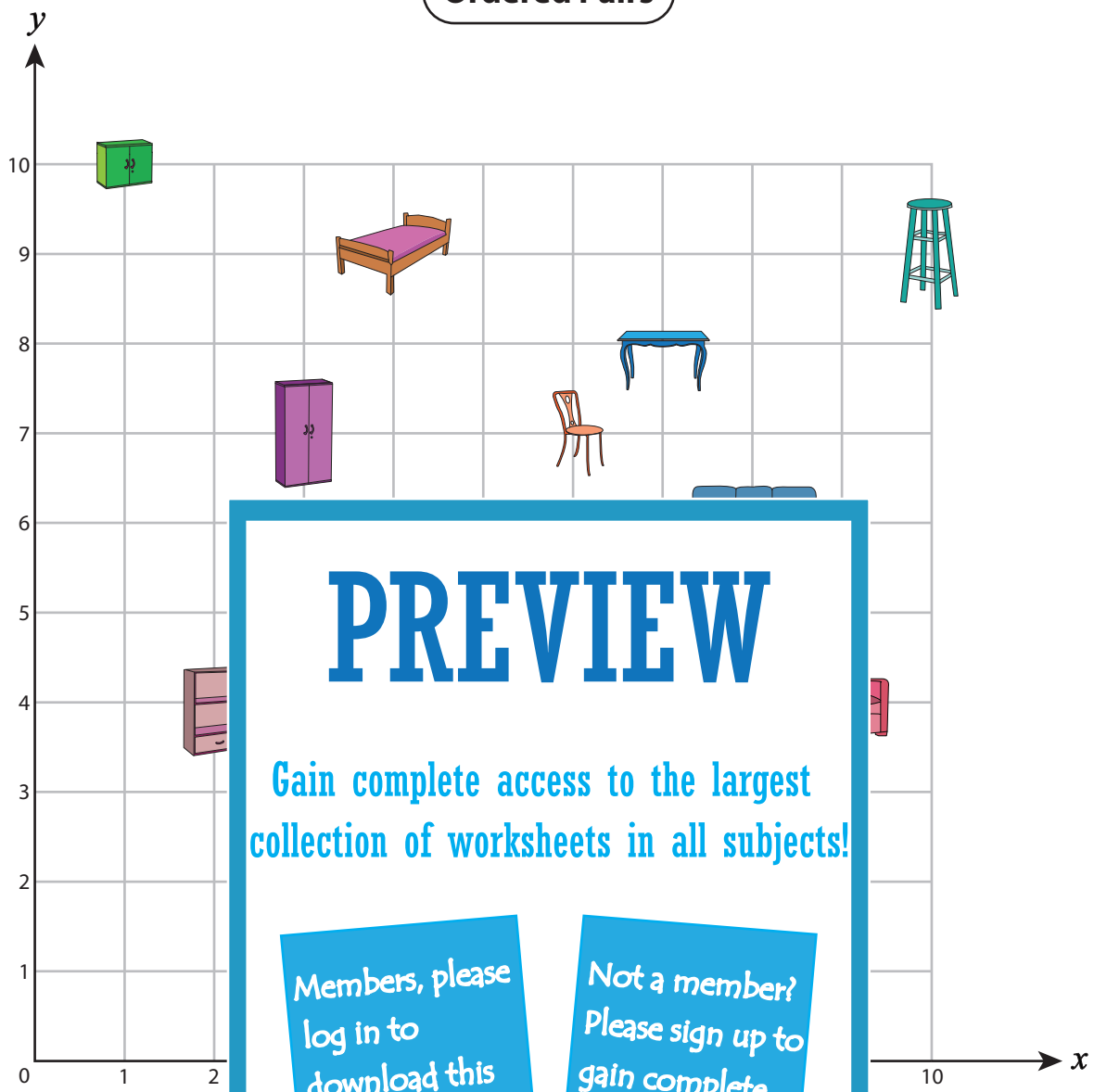

PREVIEW

Gain complete access to the largest collection of worksheets in all subjects!

Members, please log in to download this worksheet.

Not a member? Please sign up to gain complete access.

www.mathworksheets4kids.com

A) Write the ordered pair f ... ed at each ordered pair.

1) 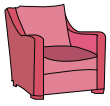 _____

2) 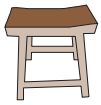 _____

3) 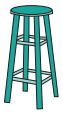 _____

4) 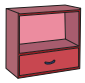 _____

5) 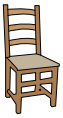 _____

7) (6, 7) _____

8) (8, 6) _____

9) (7, 8) _____

10) (4, 9) _____

Name : _____

Answer Key

Ordered Pairs

Positive: S4

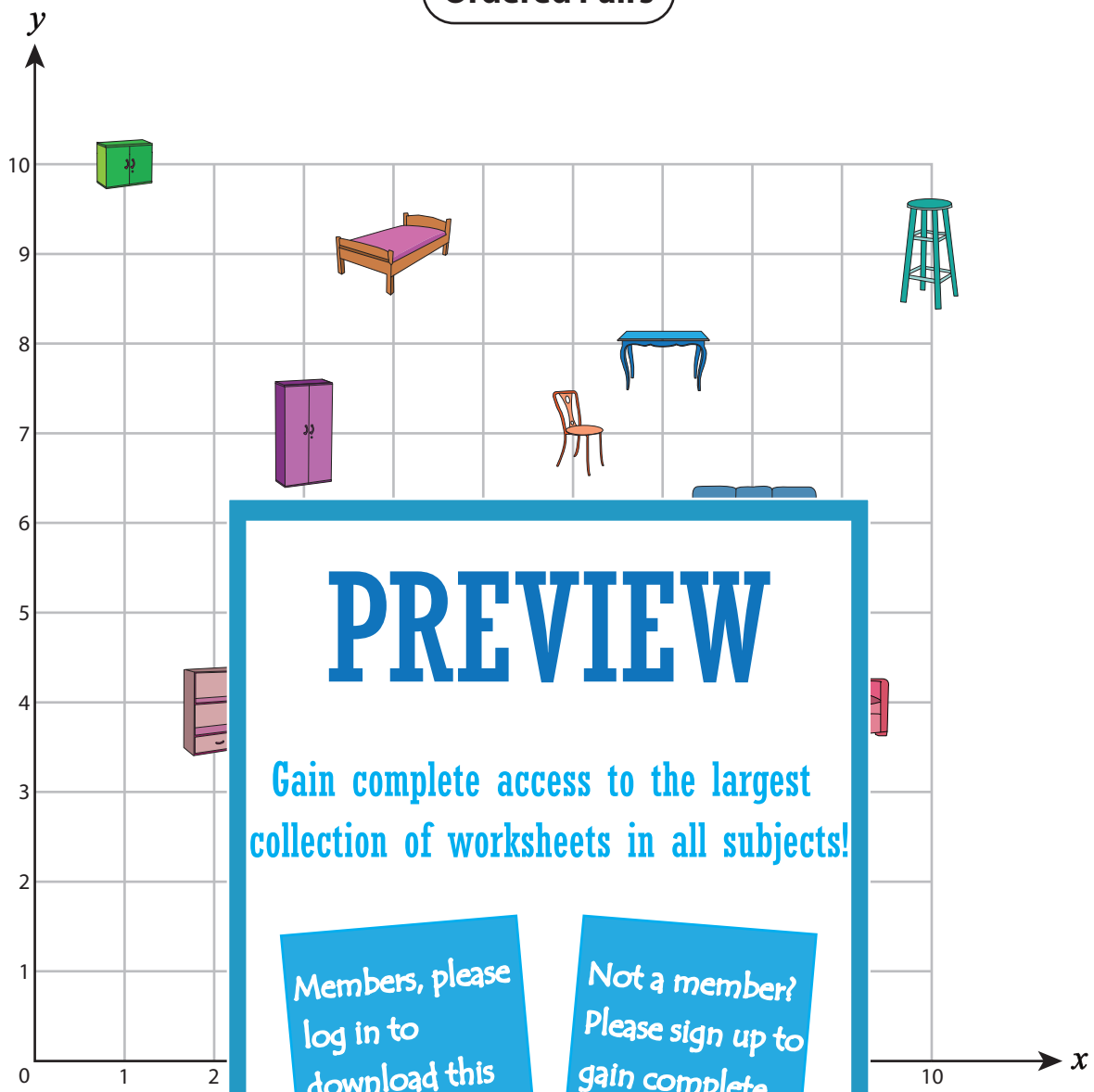

PREVIEW

Gain complete access to the largest collection of worksheets in all subjects!

Members, please log in to download this worksheet.

Not a member? Please sign up to gain complete access.

www.mathworksheets4kids.com

A) Write the ordered pair f ... ed at each ordered pair.

1) 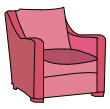 (... Ladder

2) 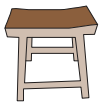 (3, 2) 7) (6, 7) Chair

3) 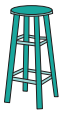 (10, 9) 8) (8, 6) Sofa

4) 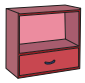 (5, 1) 9) (7, 8) Table

5) 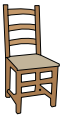 (8, 3) 10) (4, 9) Bed