Name : _____

Positive: S5

Ordered Pairs

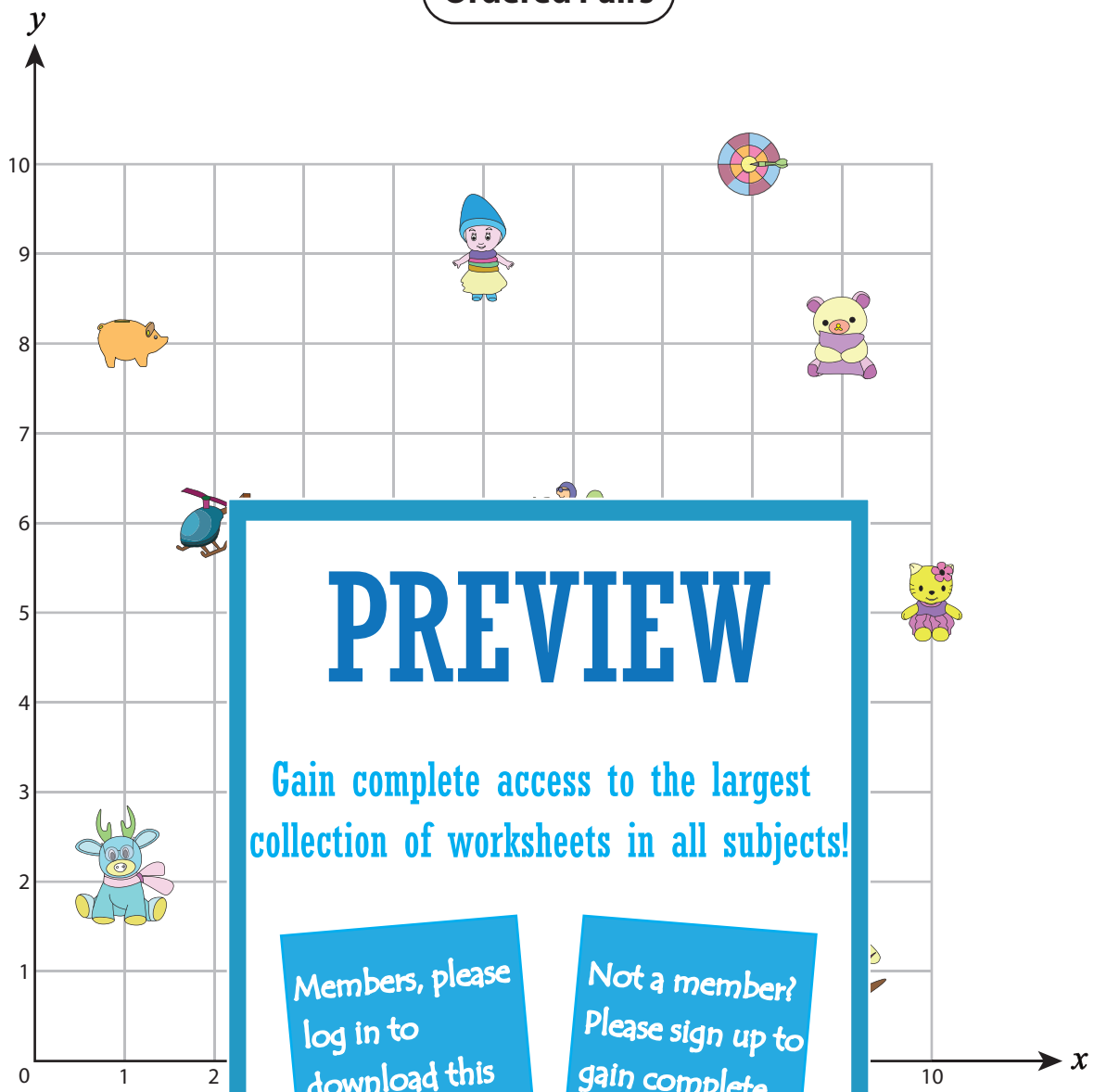

PREVIEW

Gain complete access to the largest collection of worksheets in all subjects!

Members, please log in to download this worksheet.

Not a member? Please sign up to gain complete access.

www.mathworksheets4kids.com

A) Write the ordered pair f ... ed at each ordered pair.

1) 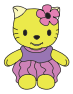 _____

2) 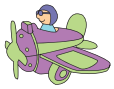 _____

3) 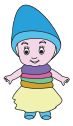 _____

4) 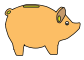 _____

5) 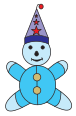 _____

7) (5, 4) _____

8) (9, 8) _____

9) (2, 6) _____

10) (8, 10) _____

Name : _____

Answer Key

Ordered Pairs

Positive: S5

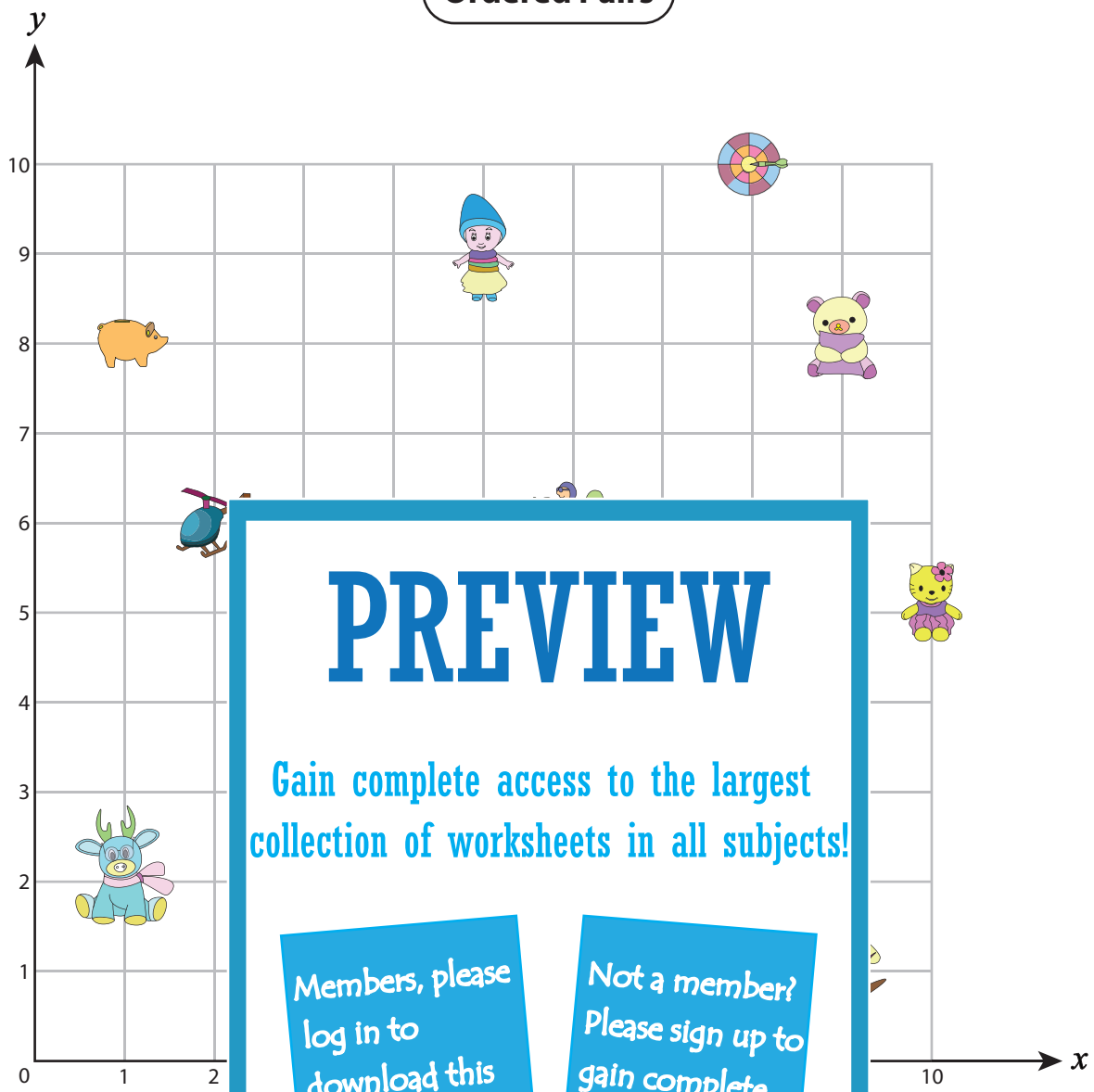

PREVIEW

Gain complete access to the largest collection of worksheets in all subjects!

Members, please log in to download this worksheet.

Not a member? Please sign up to gain complete access.

www.mathworksheets4kids.com

A) Write the ordered pair f ... ed at each ordered pair.

1) 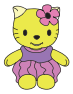 (1 ...) ___ Toy elephant

2) 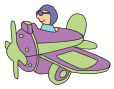 (6, 6) ___ 7) (5, 4) ___ Car

3) 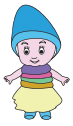 (5, 9) ___ 8) (9, 8) ___ Teddy bear

4) 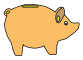 (1, 8) ___ 9) (2, 6) ___ Helicopter

5) 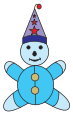 (3, 4) ___ 10) (8, 10) ___ Dartboard