Name : _____

Ordering Numbers

Sheet 1

1)

Popsicle Sales Report	
Store	**Number of Popsicles**
store A	
store B	
store C	
store D	
store E	

i) Arrange the number of Popsicles sold by each store in descending order.

_____

ii) Which store sold the lowest number of Popsicles?

_____

iii) Which store sold the highest number of Popsicles?

_____

2)

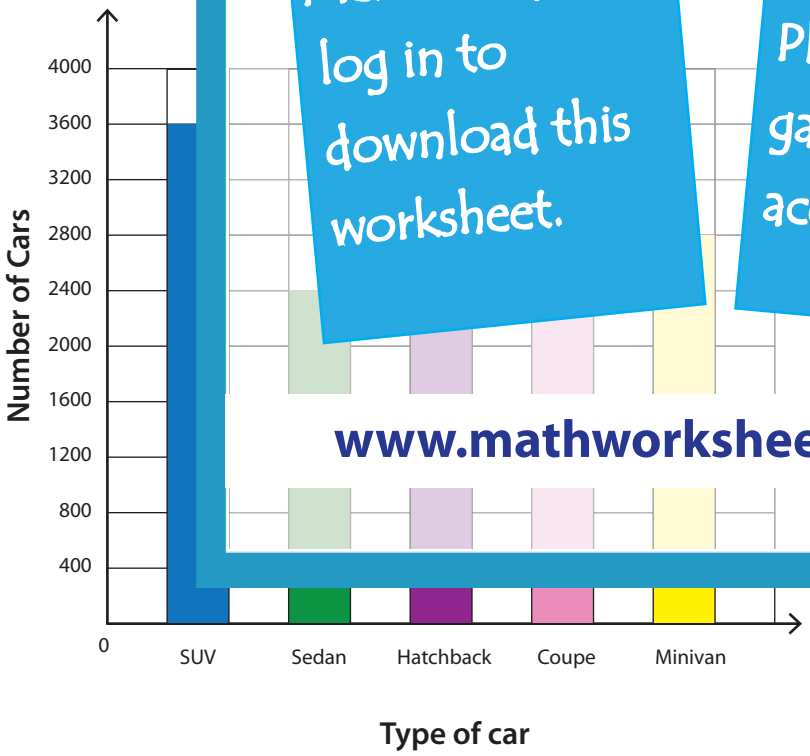

i) Cars sold for each type are ranked from lowest to highest.

_____

ii) Which ranks third in total sales?

_____

iii) Arrange the car type from lowest to highest sales. Which car type comes second?

_____

PREVIEW

Gain complete access to the largest collection of worksheets in all subjects!

Key = 200 popsicles

Members, please log in to download this worksheet.

Not a member? Please sign up to gain complete access.

www.mathworksheets4kids.com