Name : _____

Ordering Numbers

Sheet 3

1)

Christmas Gifts	
Name	Number of Gifts
Steven	
Gloria	
Andrew	
Jessica	

i) List the number of gifts each person received in ascending order.

ii) Which person received 1[illegible] gifts for Christ[illegible]

iii) [illegible] received the [illegible] gifts.

= 5 gifts

2)

Nu[illegible]ber	
Day	
Monday	
Tuesday	
Wednesday	
Thursday	

[illegible] of fl[illegible]vers on each [illegible]ast.

[illegible] secon[illegible]-highest number

iii) On which day did the ga[illegible]en have 20 flowers?

Key

= 10 flowers

PREVIEW

Gain complete access to the largest collection of worksheets in all subjects!

Members, please log in to download this worksheet.

Not a member? Please sign up to gain complete access.

www.mathworksheets4kids.com