Name : _____ Score : _____

Identifying Shape Pattern

ES2

Complete the shape pattern.

1) 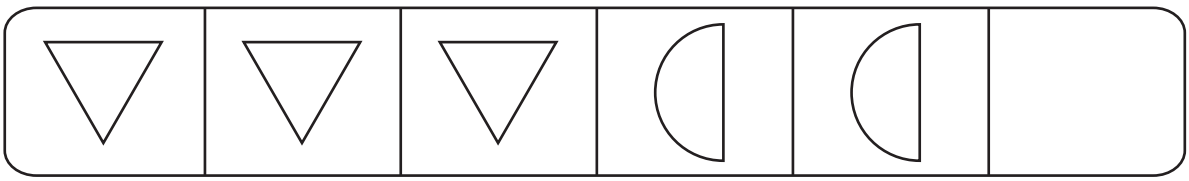

2) 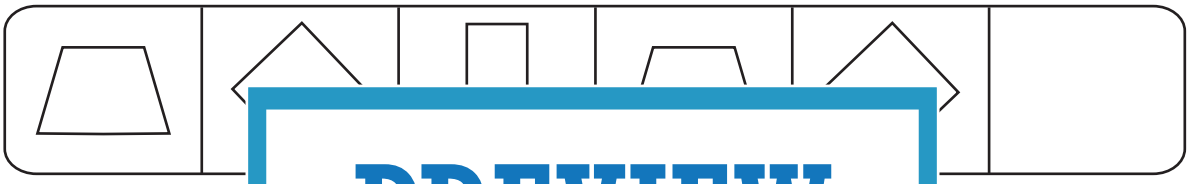

3) 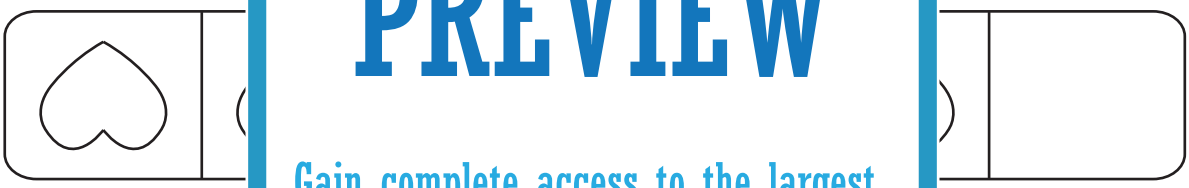

4) 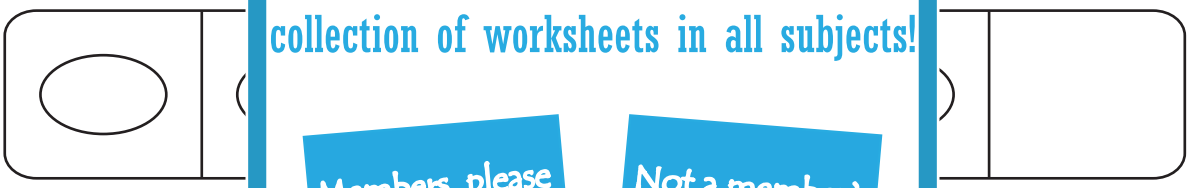

5) 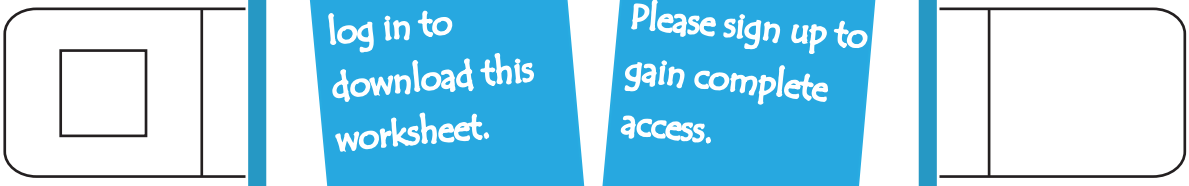

6) 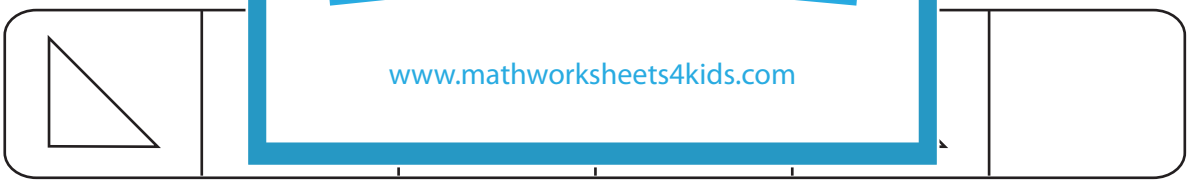

7) 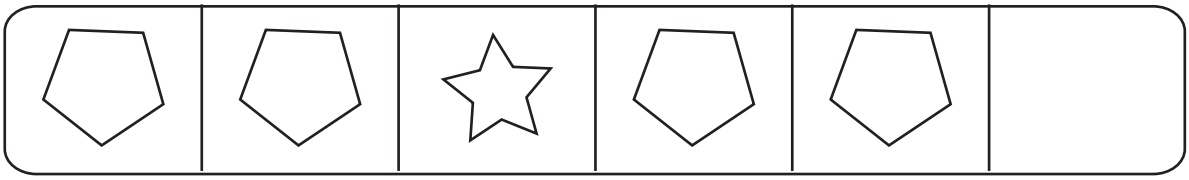

8) 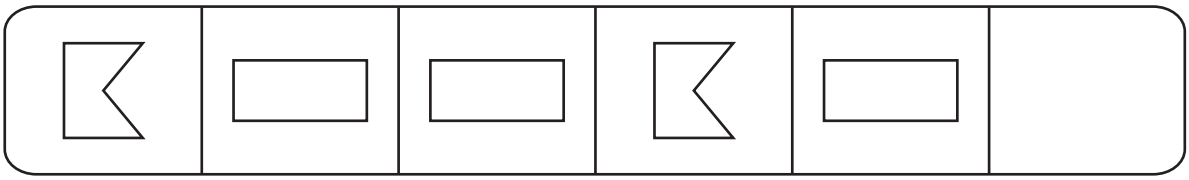

PREVIEW

Gain complete access to the largest collection of worksheets in all subjects!

Members, please log in to download this worksheet.

Not a member? Please sign up to gain complete access.

www.mathworksheets4kids.com

Name : _____ **Answer Key** Score : _____

Identifying Shape Pattern

ES2

Complete the shape pattern.

1) 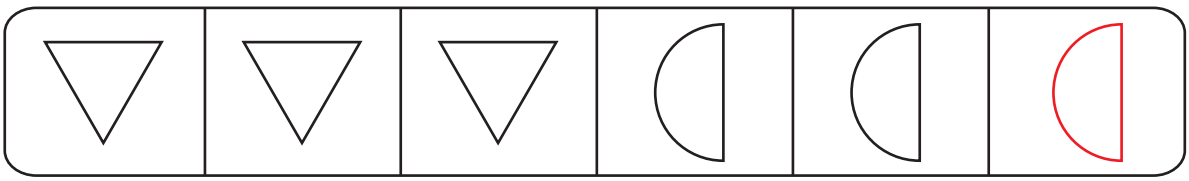

2) 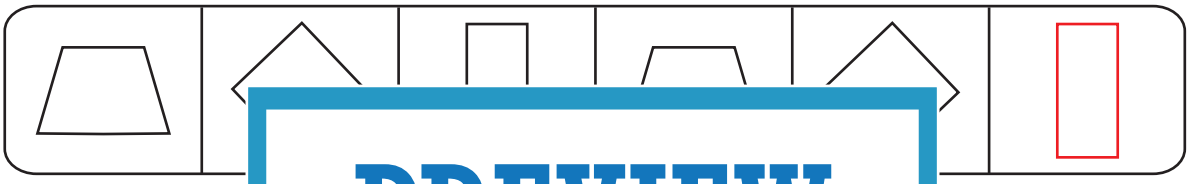

3) 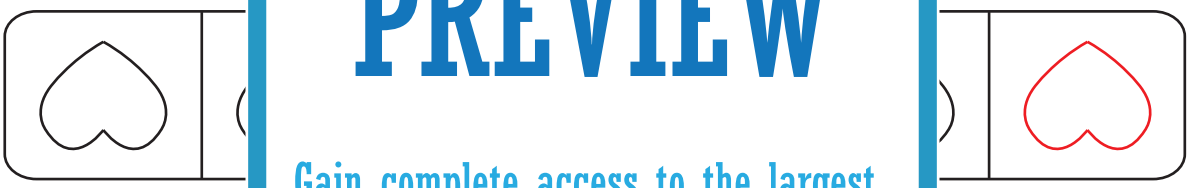

4) 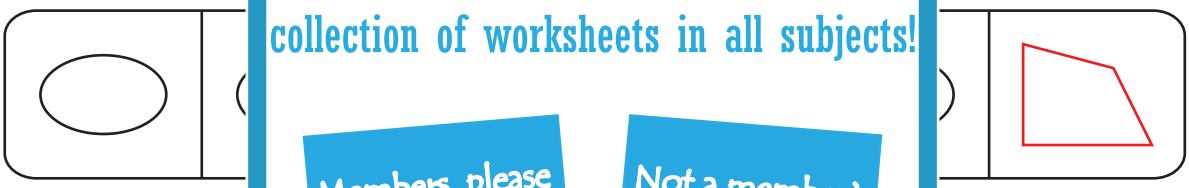

5) 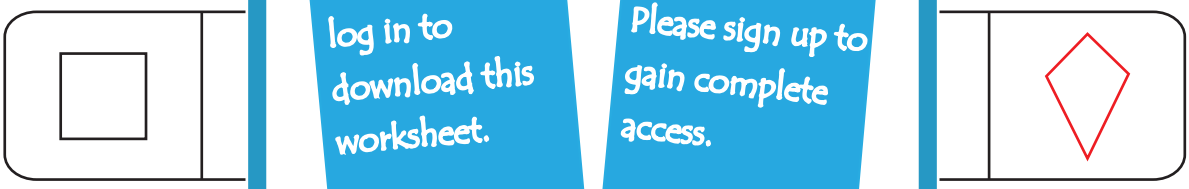

6) 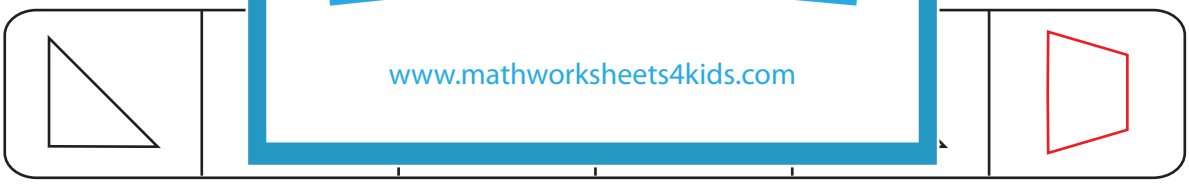

7) 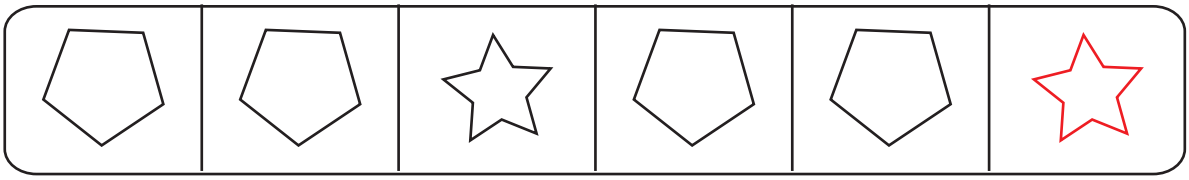

8) 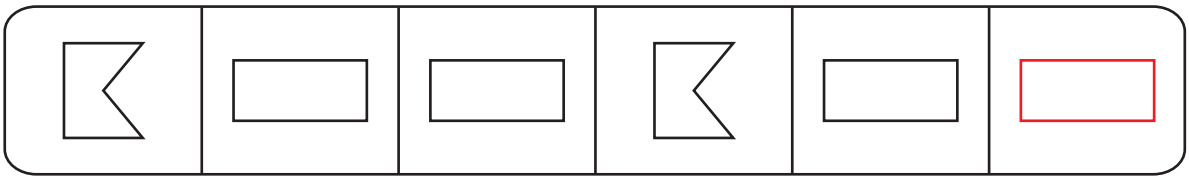

PREVIEW

Gain complete access to the largest collection of worksheets in all subjects!

Members, please log in to download this worksheet.

Not a member? Please sign up to gain complete access.

www.mathworksheets4kids.com