Name : _____

Percent - Shaded Region

Sheet 1

Calculate the percentage of the shaded region for each figure.

1)

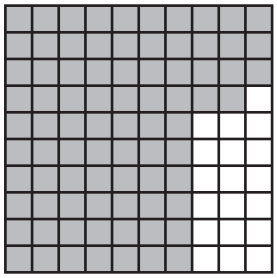

_____

2)

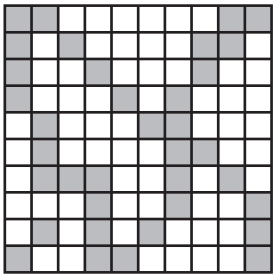

_____

3)

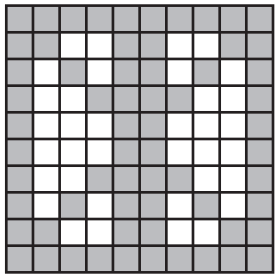

_____

4)

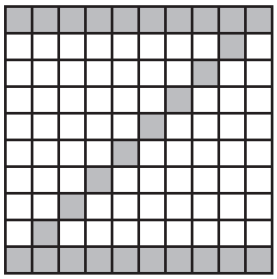

_____

5)

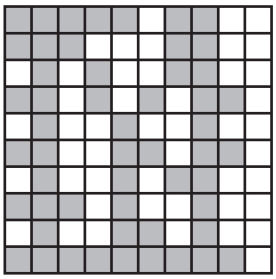

_____

6)

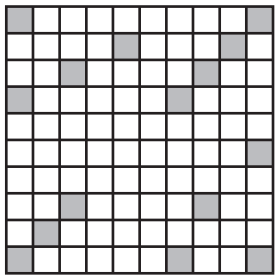

_____

7)

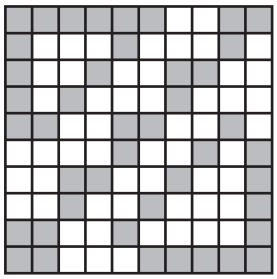

_____

8)

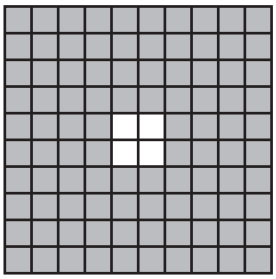

_____

9)

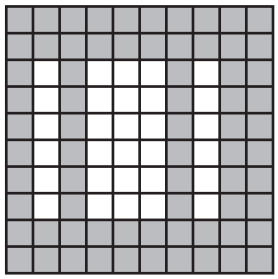

_____

Name : _____

Answer key

Percent - Shaded Region

Sheet 1

Calculate the percentage of the shaded region for each figure.

1) 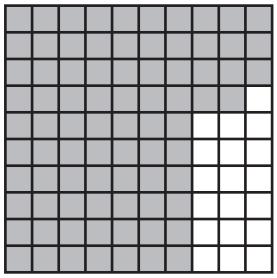

81%

2) 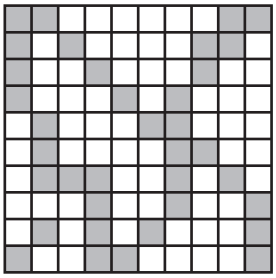

36%

3) 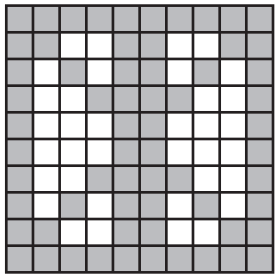

64%

4) 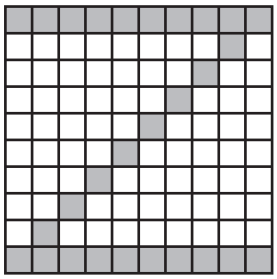

28%

5) 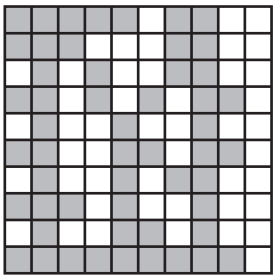

53%

6) 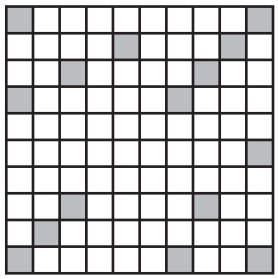

15%

7) 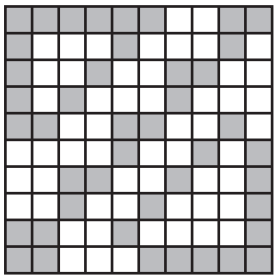

44%

8) 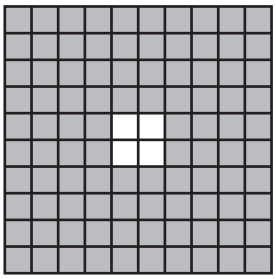

96%

9) 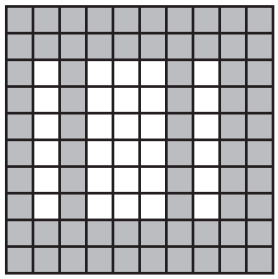

70%