Name : _____ Score : _____

Drawing Shapes

Sheet 3

1 unit

1 unit

Draw any closed shape in each grid with the following perimeter.

1) Perimeter = 12 units

2) Perimeter = 8 units

3) Perimeter = 22 units

4) Perimeter = 16 uni

5)

6) Perimeter = 14 units

7) Perimeter = 24 uni

Perimeter = 18 units

Draw three different close

10)

11)

12)

PREVIEW

Access the largest collection of worksheets for just $19.95 per year!

Members, please log in to download this worksheet.

Log in

Not a member? Please sign up to gain complete access.

Sign up

www.mathworksheets4kids.com