Name : _____

Picture Graph - Garden Flowers

Sheet 3

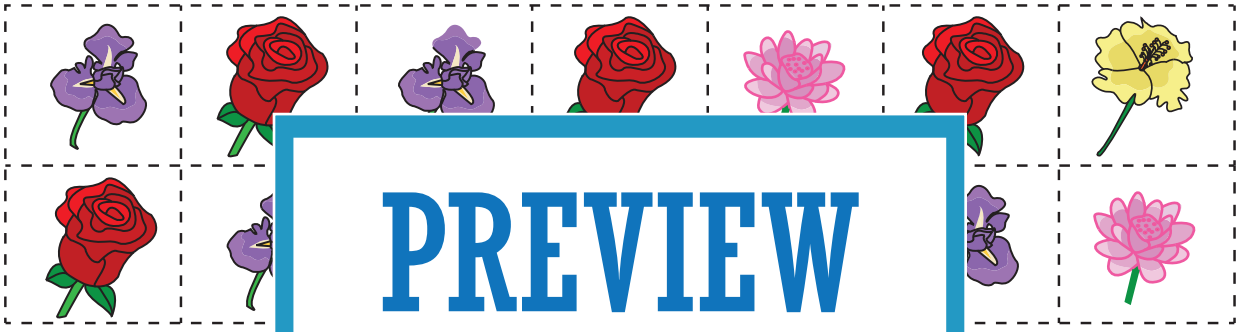

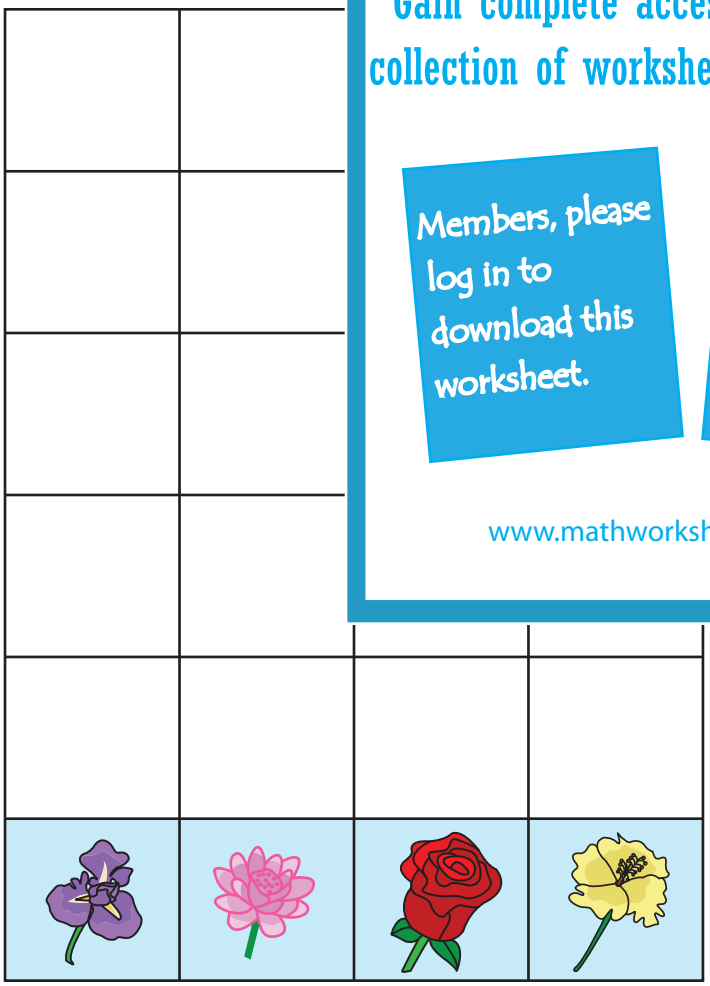

Cut out each flower and paste it on the graph above the same kind.
Based on the graph, answer the questions.

PREVIEW

Gain complete access to the largest collection of worksheets in all subjects!

Members, please log in to download this worksheet.

Not a member? Please sign up to gain complete access.

www.mathworksheets4kids.com

ewer?

er counts to 3?

3) How many fewer than ?

_____

Name : _____

Answer Key

Picture Graph - Garden Flowers

Sheet 3

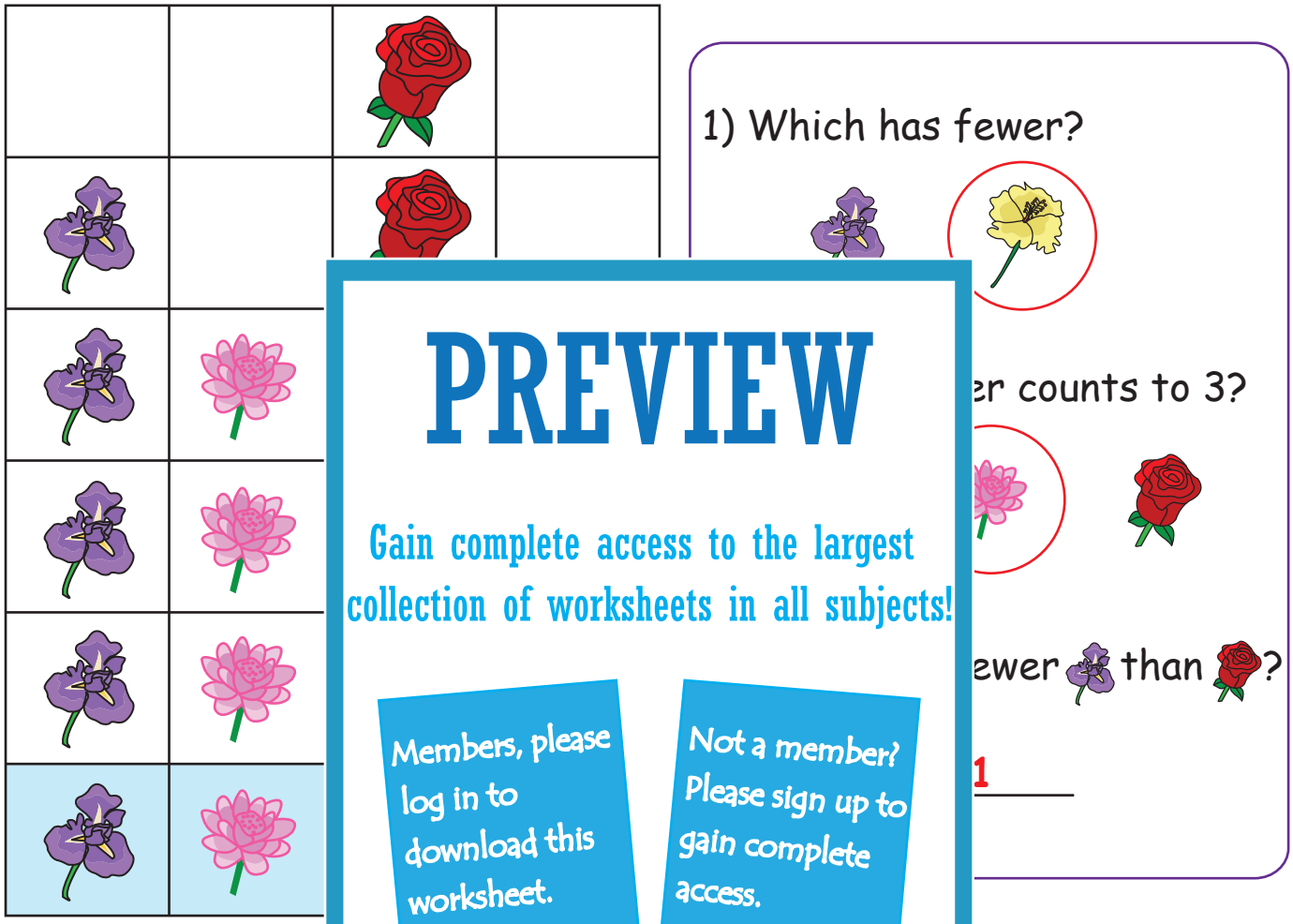

PREVIEW

Gain complete access to the largest collection of worksheets in all subjects!

Members, please log in to download this worksheet.

Not a member? Please sign up to gain complete access.

www.mathworksheets4kids.com