Name : _____

Sheet 1

Pictograph - Fruit Basket

Tanya found a basket of fruits in her home. She counted the fruits of each kind and made a tally chart. Using the key, draw the pictograph to show the information.

Fruit Basket	
Fruit	**Number of Fruits**
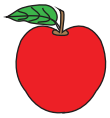 Apple	𝍸 𝍸 ||
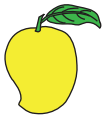 Mango	𝍸 |
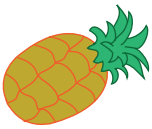 Pineapple	𝍸 |||
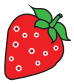 Strawberry	𝍸 𝍸 ||||
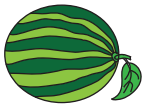 Watermelon	||||

Fruit Basket Graph	
Fruit	**Number of Fruits**
Apple	
Mango	
Pineapple	
Strawberry	
Watermelon	

Key

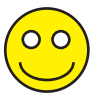 = 2 Fruits

Name : _____

Answer Key

Sheet 1

Pictograph - Fruit Basket

Tanya found a basket of fruits in her home. She counted the fruits of each kind and made a tally chart. Using the key, draw the pictograph to show the information.

Fruit Basket	
Fruit	**Number of Fruits**
Apple	𝍸 𝍸 ||
Mango	𝍸 |
Pineapple	𝍸 |||
Strawberry	𝍸 𝍸 ||||
Watermelon	||||

Fruit Basket Graph	
Fruit	**Number of Fruits**
Apple	☺☺☺☺☺☺
Mango	☺☺☺
Pineapple	☺☺☺☺
Strawberry	☺☺☺☺☺☺☺
Watermelon	☺☺

Key

☺ = 2 Fruits