Name : _____

Bundles of Tens and Ones

Sheet 1

Circle each complete group of 10. Count and write the number of tens and ones and the total number in each set.

1)

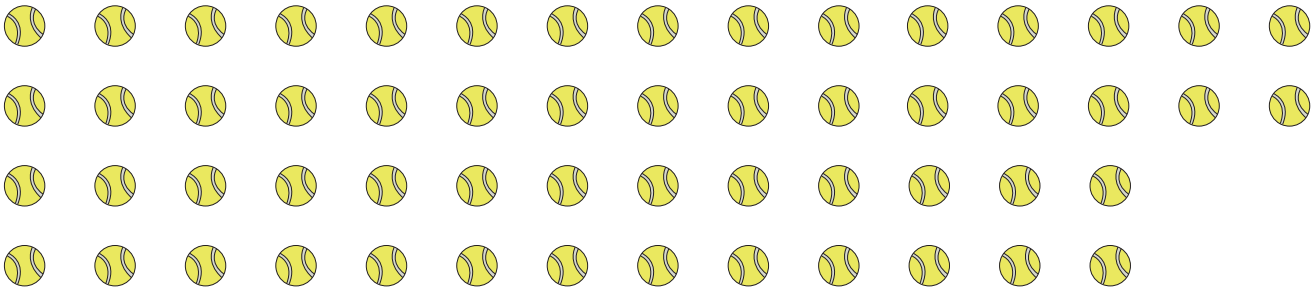

_____ tens + _____ ones = _____

2)

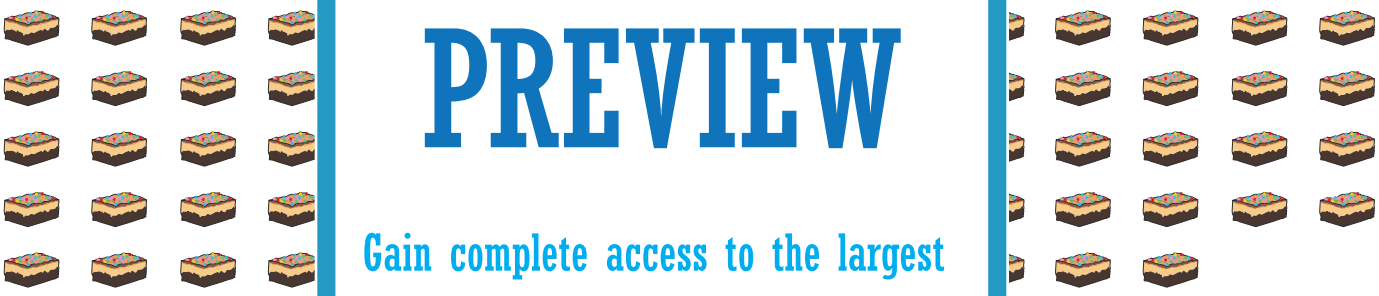

_____ tens + _____ ones = _____

3)

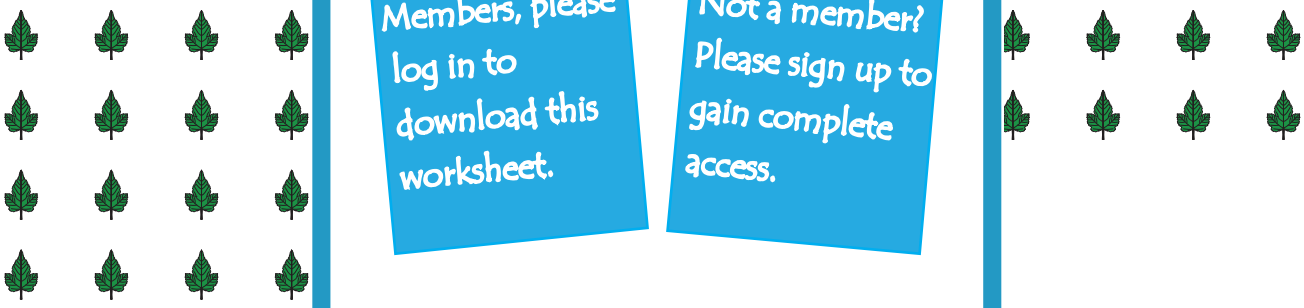

_____ tens + _____ ones = _____

4)

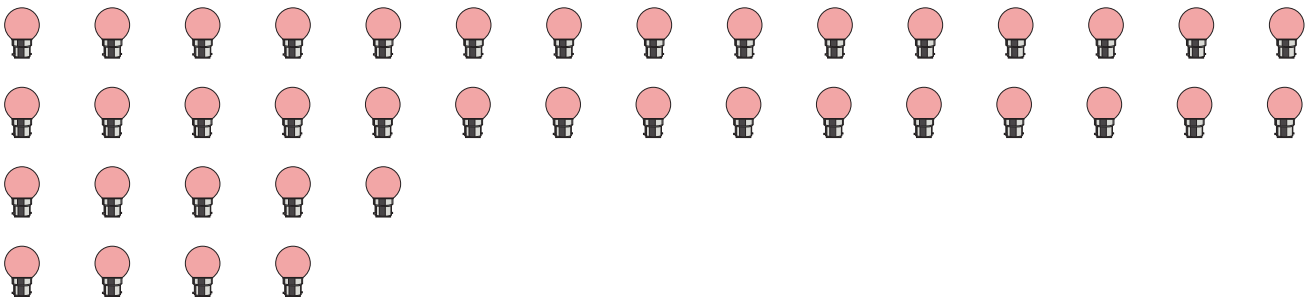

_____ tens + _____ ones = _____

PREVIEW

Gain complete access to the largest collection of worksheets in all subjects!

Members, please log in to download this worksheet.

Not a member? Please sign up to gain complete access.

www.mathworksheets4kids.com