Name : _____

Types of Polygons

Irregular-concave: S1

Write the number of sides and name each polygon.

1)

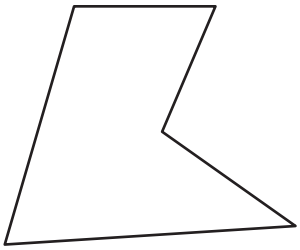

Number of sides _____

Polygon type _____

2)

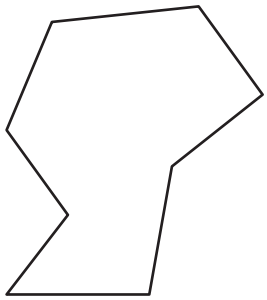

Number of sides _____

Polygon type _____

3)

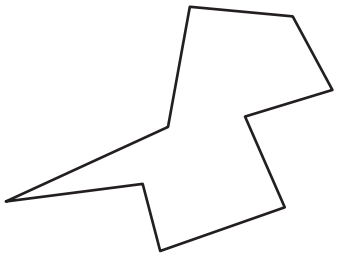

Number of sides _____

Polygon type _____

4)

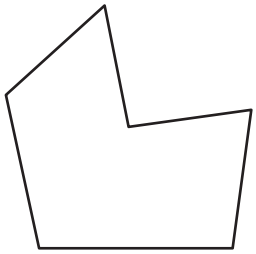

Number of sides _____

Polygon type _____

5)

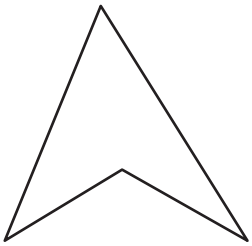

Number of sides _____

Polygon type _____

6)

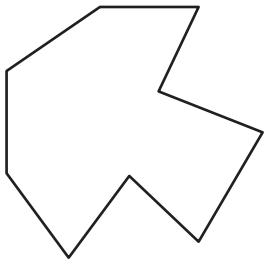

Number of sides _____

Polygon type _____

7)

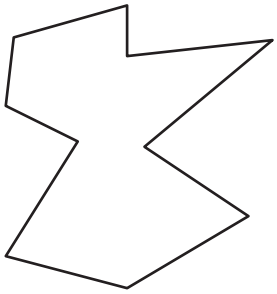

Number of sides _____

Polygon type _____

8)

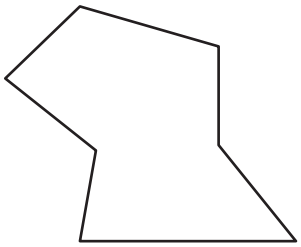

Number of sides _____

Polygon type _____

9)

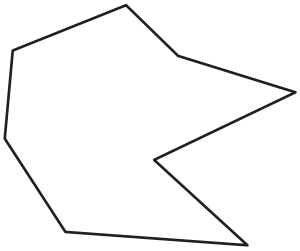

Number of sides _____

Polygon type _____

10)

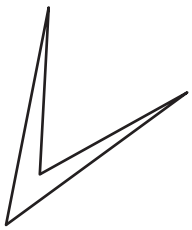

Number of sides _____

Polygon type _____

Name : _____ **Answer key**

Types of Polygons

Irregular-concave: S1

Write the number of sides and name each polygon.

1)

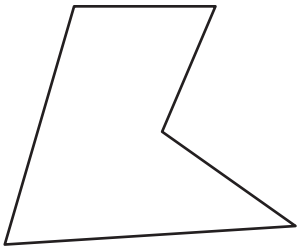

Number of sides **5**

Polygon type **Pentagon**

2)

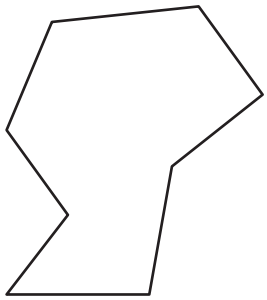

Number of sides **8**

Polygon type **Octagon**

3)

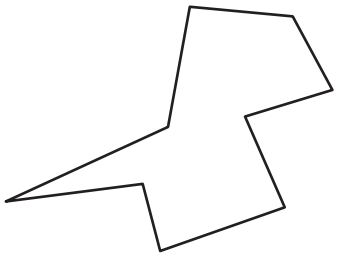

Number of sides **9**

Polygon type **Nonagon**

4)

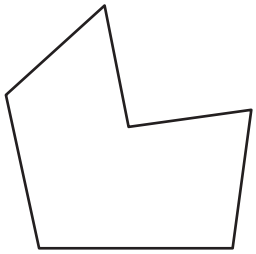

Number of sides **6**

Polygon type **Hexagon**

5)

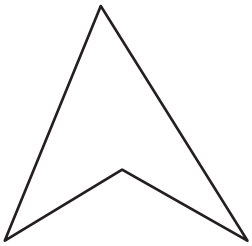

Number of sides **4**

Polygon type **Quadrilateral**

6)

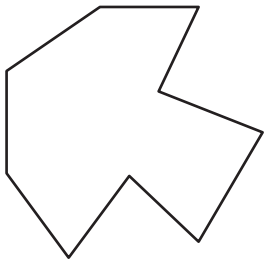

Number of sides **9**

Polygon type **Nonagon**

7)

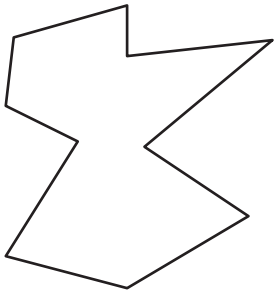

Number of sides **10**

Polygon type **Decagon**

8)

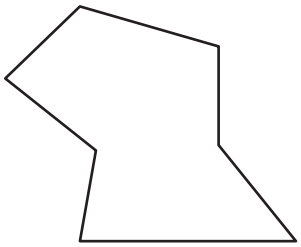

Number of sides **7**

Polygon type **Heptagon**

9)

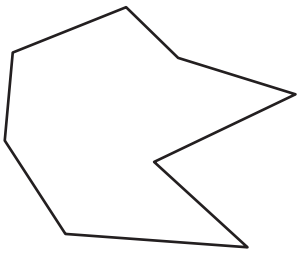

Number of sides **8**

Polygon type **Octagon**

10)

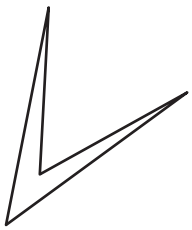

Number of sides **4**

Polygon type **Quadrilateral**