Name : _____

Types of Polygons

Irregular-concave: S5

Write the number of sides and name each polygon.

1)

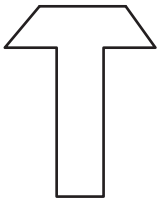

Number of sides _____

Polygon type _____

2)

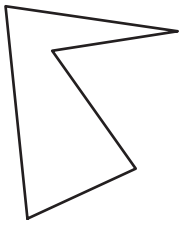

Number of sides _____

Polygon type _____

3)

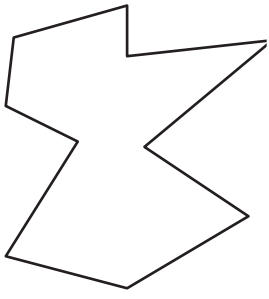

4)

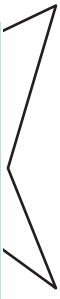

Number of sides _____

Polygon type _____

5)

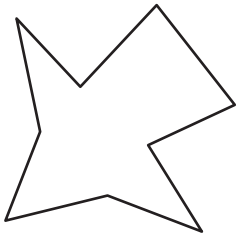

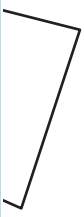

Number of sides _____

Polygon type _____

7)

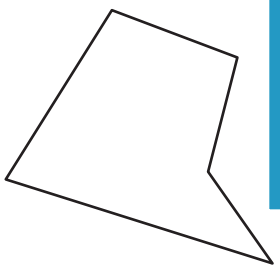

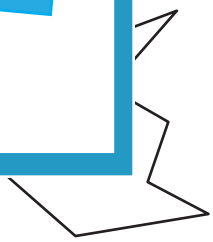

Number of sides _____

Polygon type _____

9)

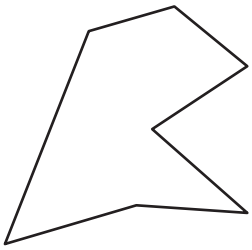

Number of sides _____

Polygon type _____

10)

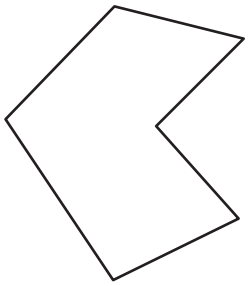

Number of sides _____

Polygon type _____

PREVIEW

Gain complete access to the largest collection of worksheets in all subjects!

Members, please log in to download this worksheet.

Not a member? Please sign up to gain complete access.

www.mathworksheets4kids.com

Name : _____ **Answer key**

Types of Polygons

Irregular-concave: S5

Write the number of sides and name each polygon.

1)

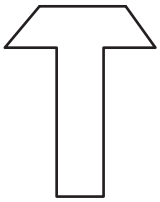

Number of sides **8**

Polygon type **Octagon**

2)

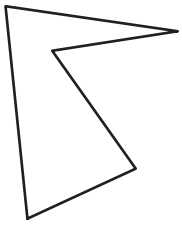

Number of sides **5**

Polygon type **Pentagon**

3)

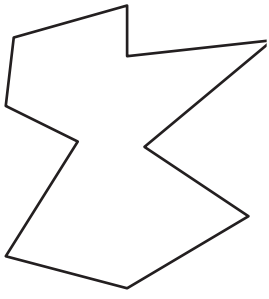

4)

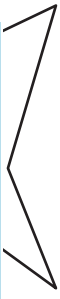

Number of sides **4**

Polygon type **Quadrilateral**

5)

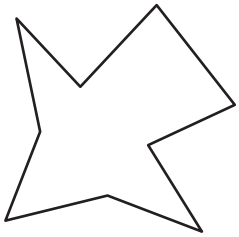

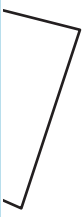

Number of sides **7**

Polygon type **Heptagon**

7)

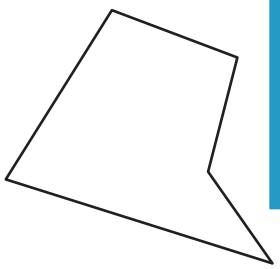

Pentagon

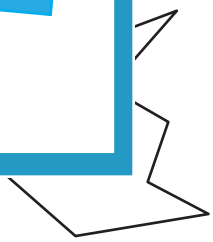

Number of sides **10**

Polygon type **Decagon**

9)

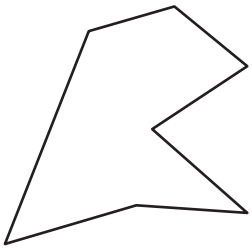

Number of sides **7**

Polygon type **Heptagon**

10)

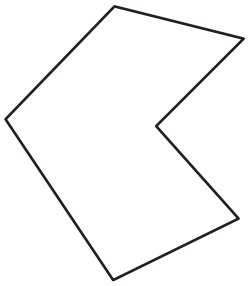

Number of sides **6**

Polygon type **Hexagon**

PREVIEW

Gain complete access to the largest collection of worksheets in all subjects!

Members, please log in to download this worksheet.

Not a member? Please sign up to gain complete access.

www.mathworksheets4kids.com