Name : _____

Types of Polygons

Irregular-convex: S1

Write the number of sides and name each polygon.

1)

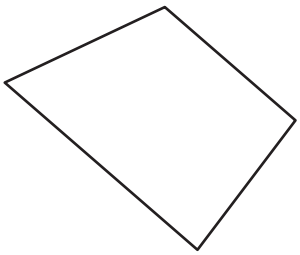

Number of sides _____

Polygon type _____

2)

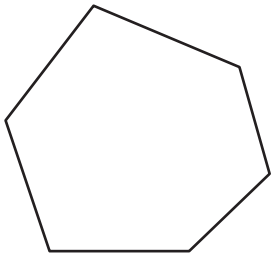

Number of sides _____

Polygon type _____

3)

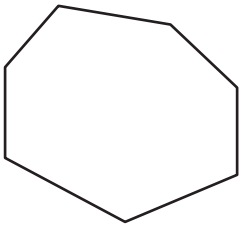

Number of sides _____

Polygon type _____

4)

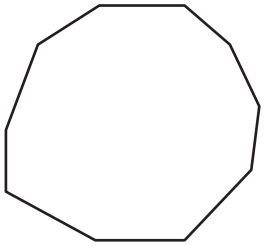

Number of sides _____

Polygon type _____

5)

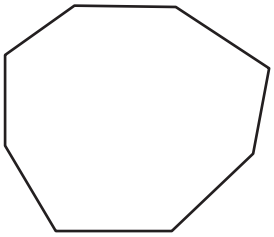

Number of sides _____

Polygon type _____

6)

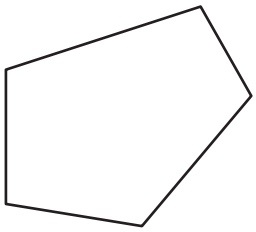

Number of sides _____

Polygon type _____

7)

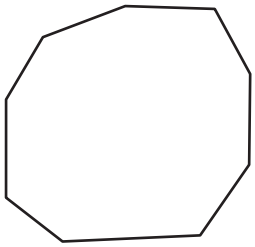

Number of sides _____

Polygon type _____

8)

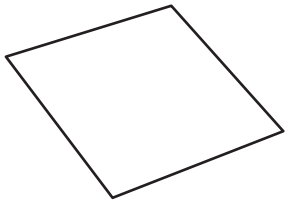

Number of sides _____

Polygon type _____

9)

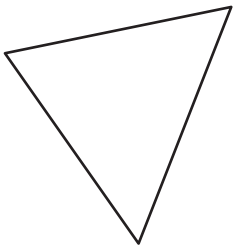

Number of sides _____

Polygon type _____

10)

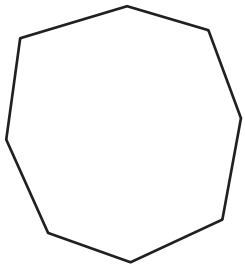

Number of sides _____

Polygon type _____

Name : _____ **Answer key**

Types of Polygons

Irregular-convex: S1

Write the number of sides and name each polygon.

1) 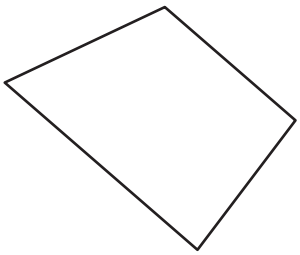

Number of sides **4**

Polygon type **Quadrilateral**

2) 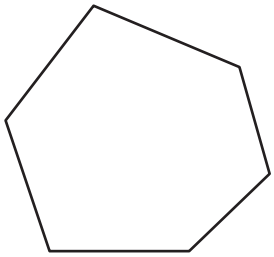

Number of sides **6**

Polygon type **Hexagon**

3) 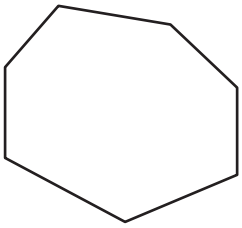

Number of sides **7**

Polygon type **Heptagon**

4) 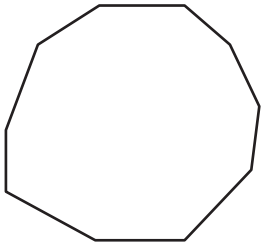

Number of sides **10**

Polygon type **Decagon**

5) 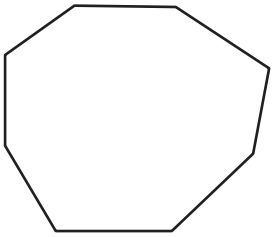

Number of sides **8**

Polygon type **Octagon**

6) 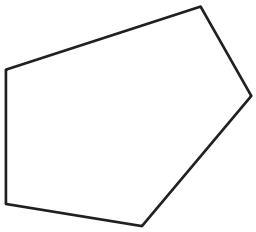

Number of sides **5**

Polygon type **Pentagon**

7) 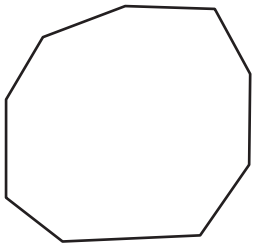

Number of sides **9**

Polygon type **Nonagon**

8) 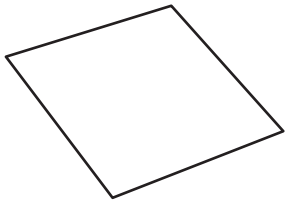

Number of sides **4**

Polygon type **Quadrilateral**

9) 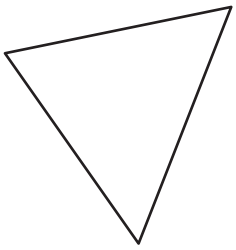

Number of sides **3**

Polygon type **Triangle**

10) 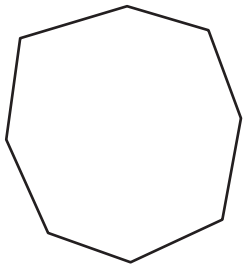

Number of sides **8**

Polygon type **Octagon**