Name : _____

Prime or Composite

Sheet 2

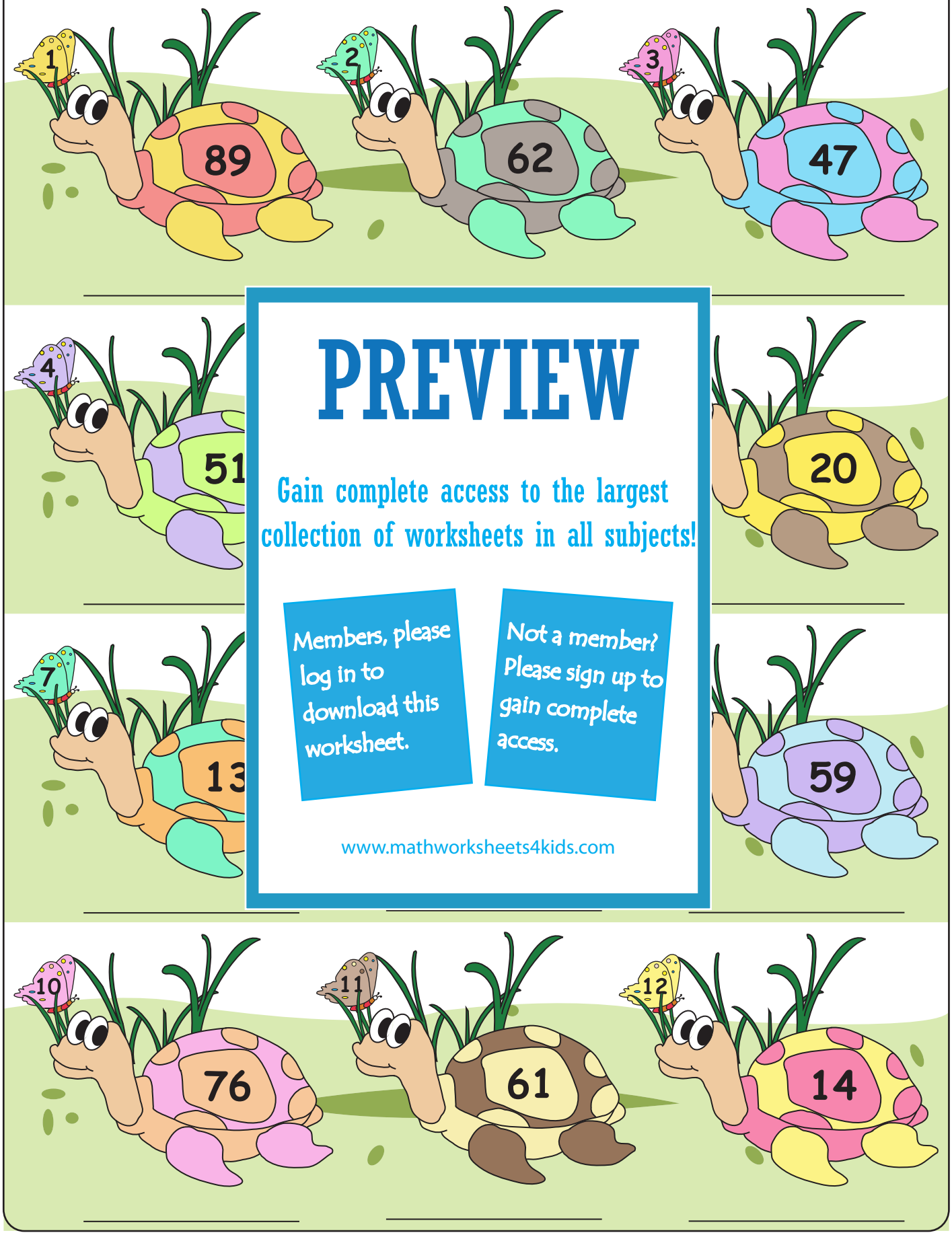

Write whether the number on each tortoise is prime or composite.

PREVIEW

Gain complete access to the largest collection of worksheets in all subjects!

Members, please log in to download this worksheet.

Not a member? Please sign up to gain complete access.

www.mathworksheets4kids.com

Name : _____

Answer Key

Prime or Composite

Sheet 2

Write whether the number on each tortoise is prime or composite.

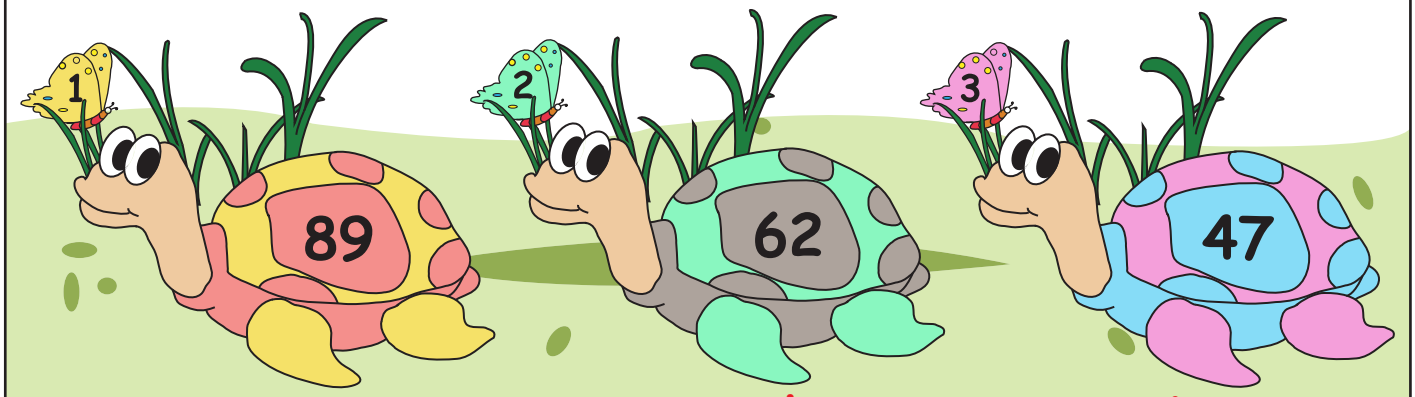

prime composite prime

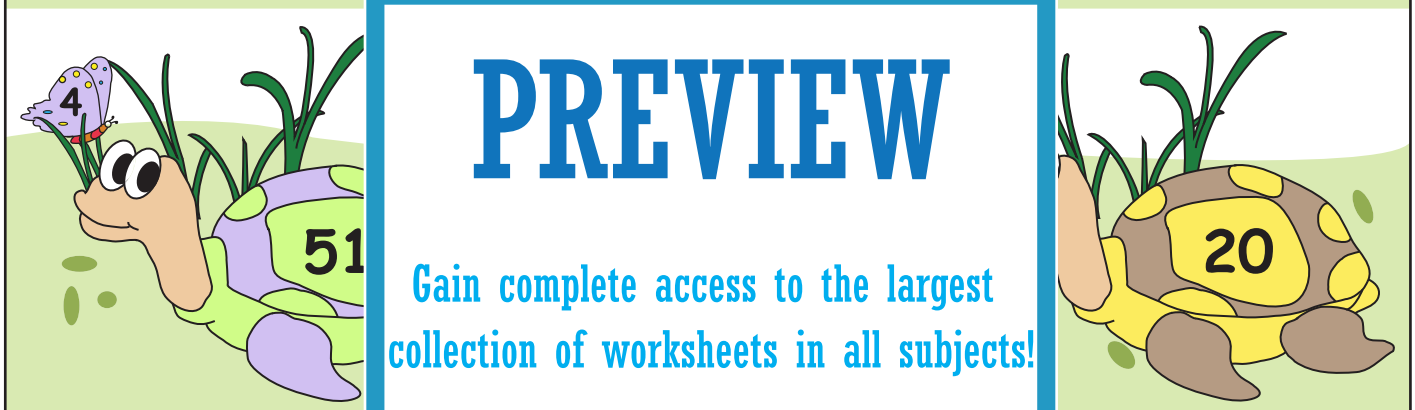

composit composite

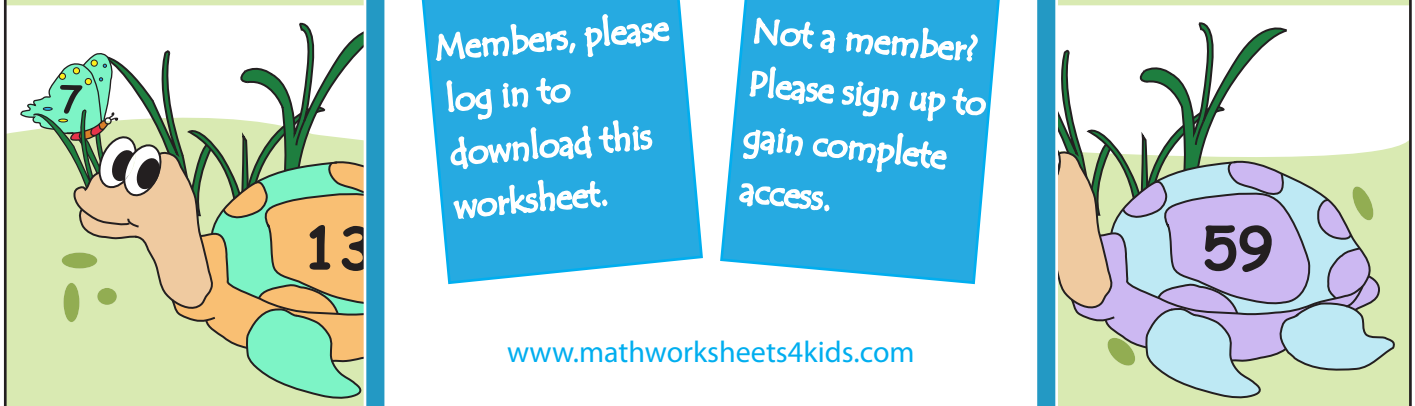

prime prime

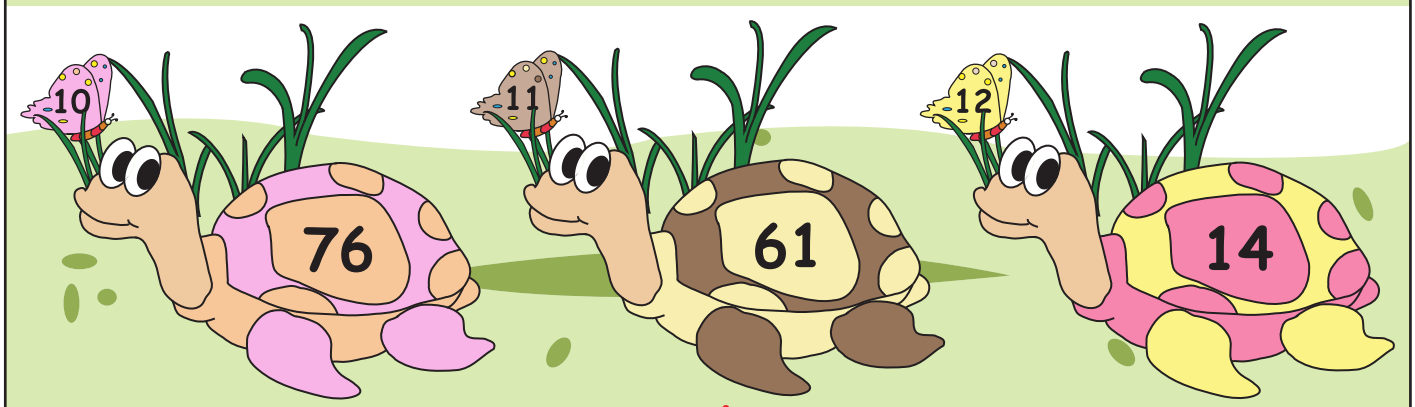

composite prime composite

PREVIEW

Gain complete access to the largest collection of worksheets in all subjects!

Members, please log in to download this worksheet.

Not a member? Please sign up to gain complete access.

www.mathworksheets4kids.com