Name : _____

Commutative Property of Addition

Sheet 1

Write the addition equation represented by each model.

1)

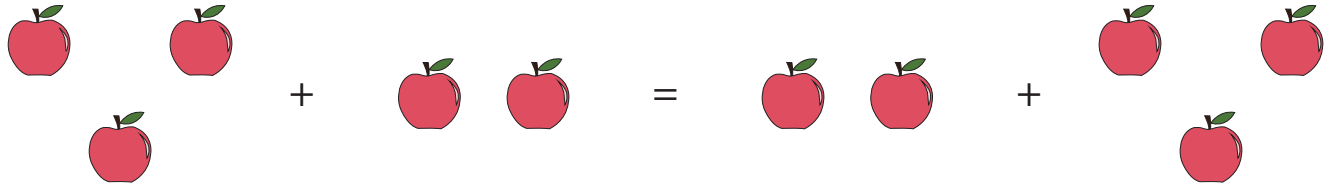

_____ + _____ = _____ + _____

2)

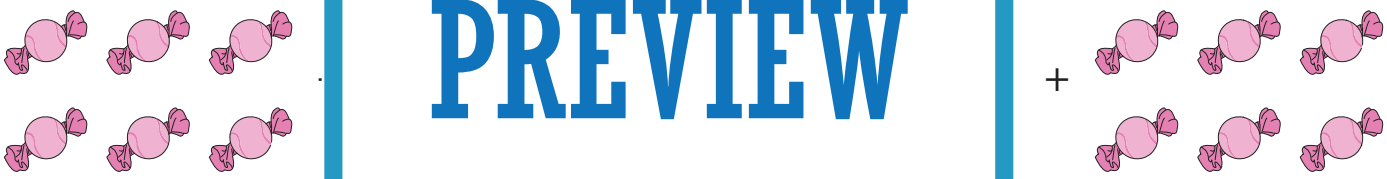

_____ + _____

3)

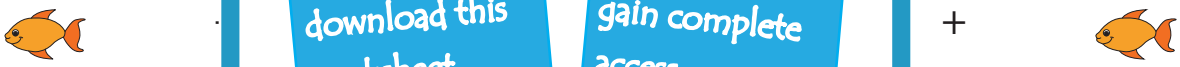

_____ + _____

4)

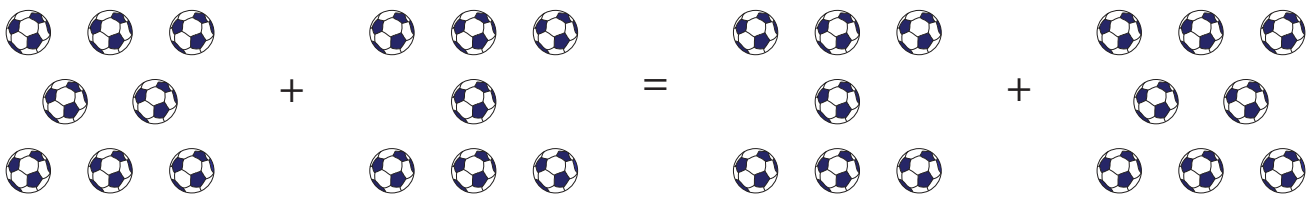

_____ + _____ = _____ + _____

PREVIEW

Gain complete access to the largest collection of worksheets in all subjects!

Members, please log in to download this worksheet.

Not a member? Please sign up to gain complete access.

www.mathworksheets4kids.com

Answer Key

Name : _____

Commutative Property of Addition

Sheet 1

Write the addition equation represented by each model.

1) 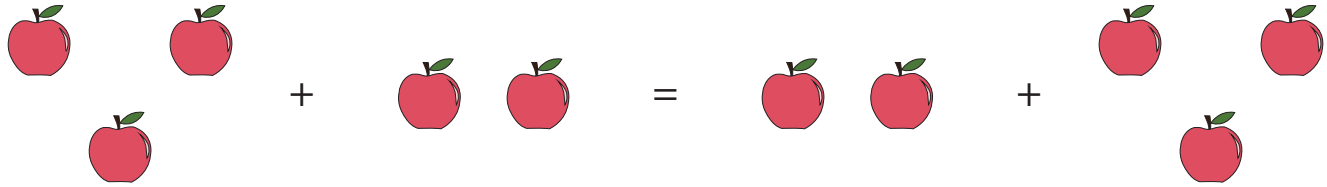

3 + 2 = 2 + 3

2) 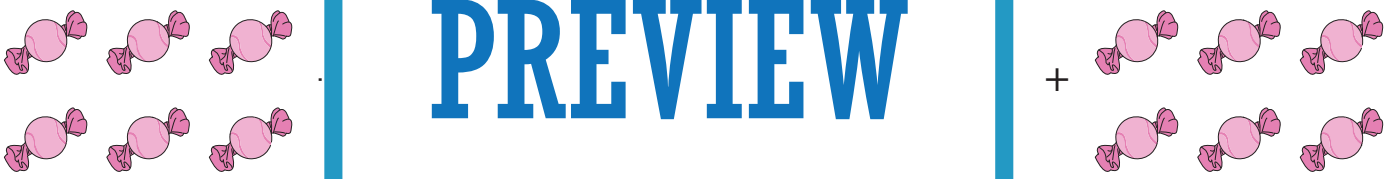

6 + 6

3) 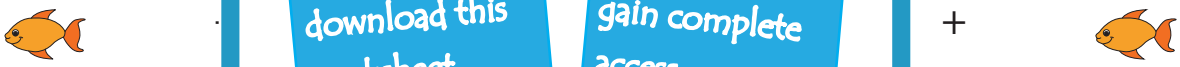

1 + 1

4) 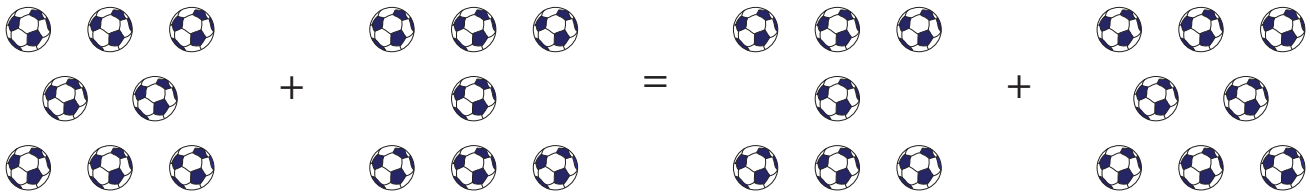

8 + 7 = 7 + 8

PREVIEW

Gain complete access to the largest collection of worksheets in all subjects!

Members, please log in to download this worksheet.

Not a member? Please sign up to gain complete access.

www.mathworksheets4kids.com