Name : _____

TYPES OF QUADRILATERALS

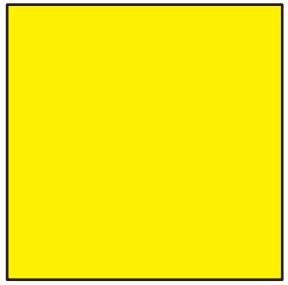

Square

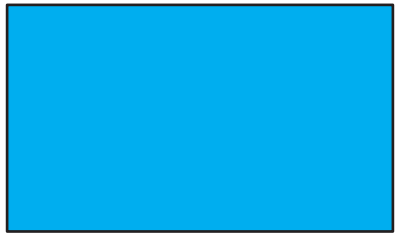

Rectangle

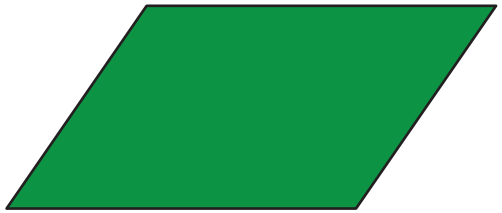

Parallelogram

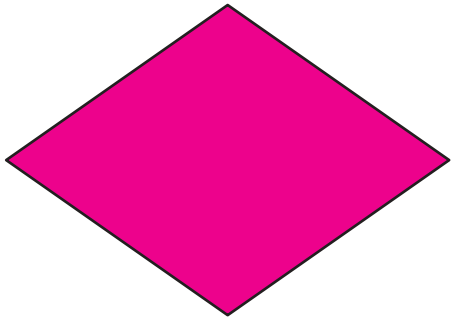

Rhombus

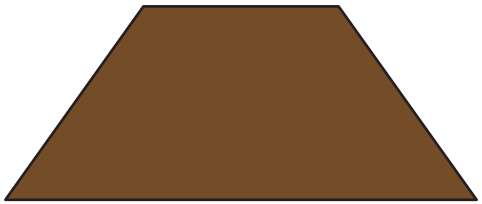

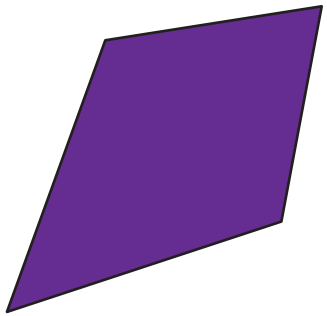

Trapezoid(U.S.)
Trapezium(UK)

Kite