Name : _____

Trapezoids

Sheet 3

A) Find the length of the midsegment of each trapezoid.

1)

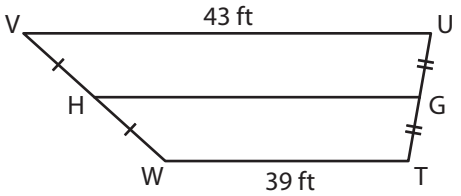

GH = _____

2)

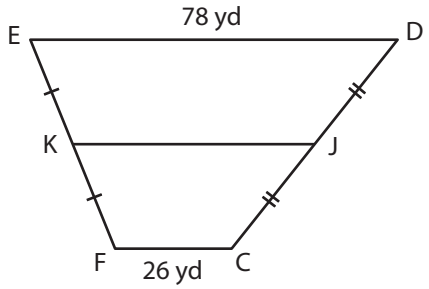

JK = _____

3)

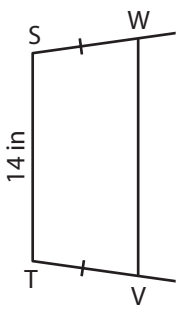

VW = _____

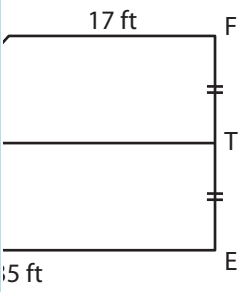

_____

PREVIEW

Gain complete access to the largest collection of worksheets in all subjects!

Members, please log in to download this worksheet.

Not a member? Please sign up to gain complete access.

www.mathworksheets4kids.com

B) Find the missing m

1)

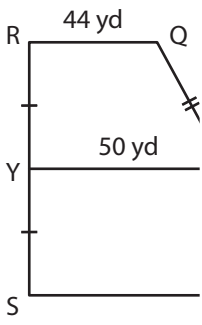

PS = _____

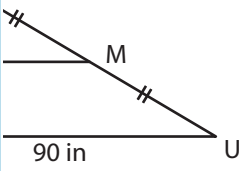

_____

3)

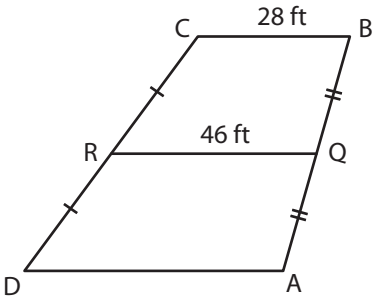

AD = _____

4)

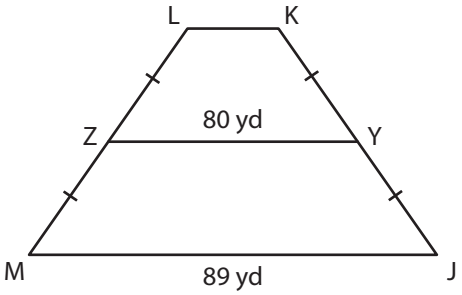

KL = _____