Name : _____

SAME VS DIFFERENT

Sheet 4

Look at the object in section A. Circle the object in section B with the same size.

A B

1)

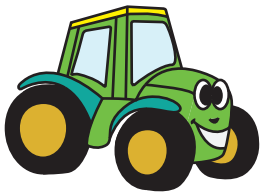

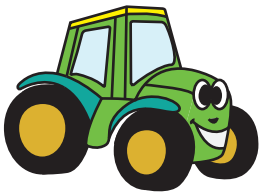

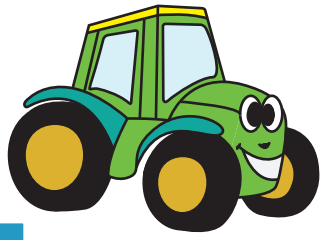

2)

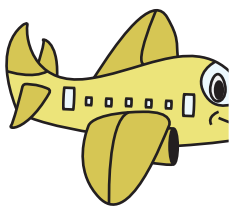

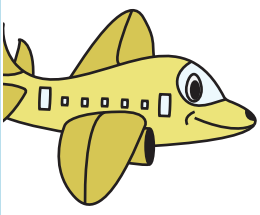

3)

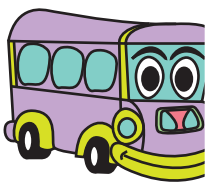

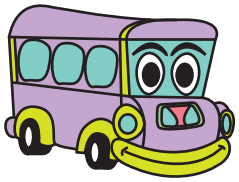

4)

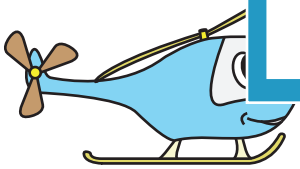

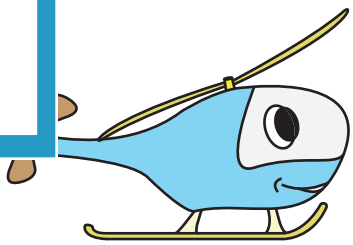

5)

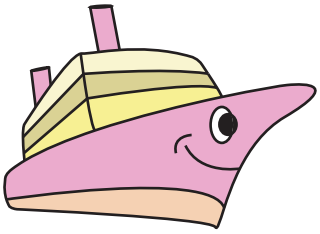

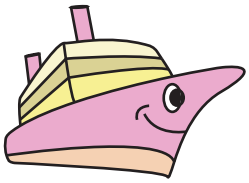

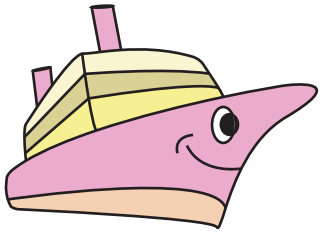

PREVIEW

Gain complete access to the largest collection of worksheets in all subjects!

Members, please log in to download this worksheet.

Not a member? Please sign up to gain complete access.

www.mathworksheets4kids.com

Name : _____

Answer key

SAME VS DIFFERENT

Sheet 4

Look at the object in section A. Circle the object in section B with the same size.

A B

1)

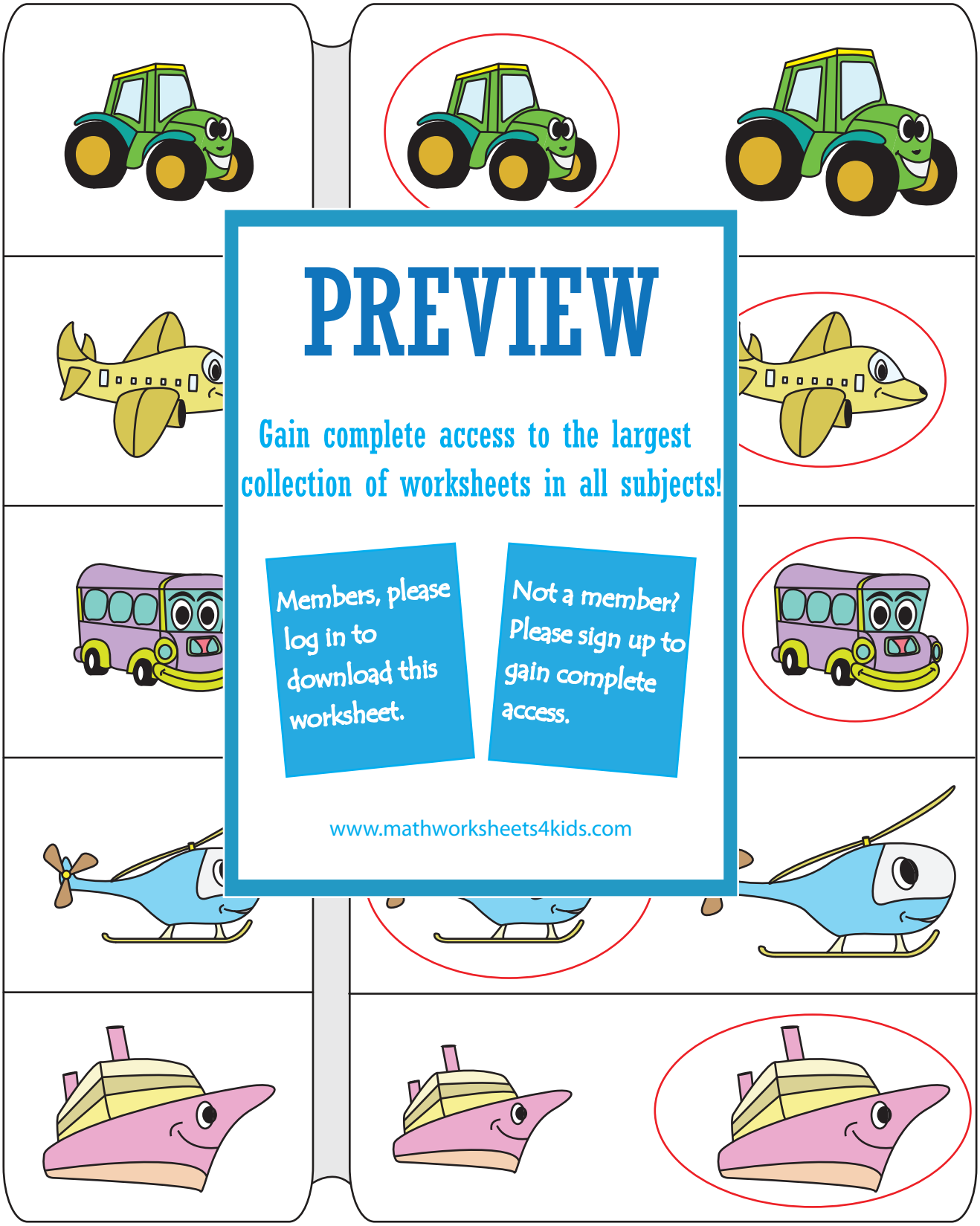

2)

3)

4)

5)

PREVIEW

Gain complete access to the largest collection of worksheets in all subjects!

Members, please log in to download this worksheet.

Not a member? Please sign up to gain complete access.

www.mathworksheets4kids.com