Name : _____

Food Chains

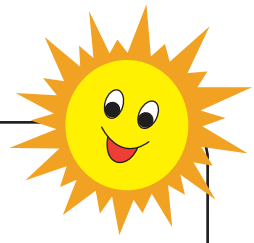

Check the sequence that shows the correct energy flow.

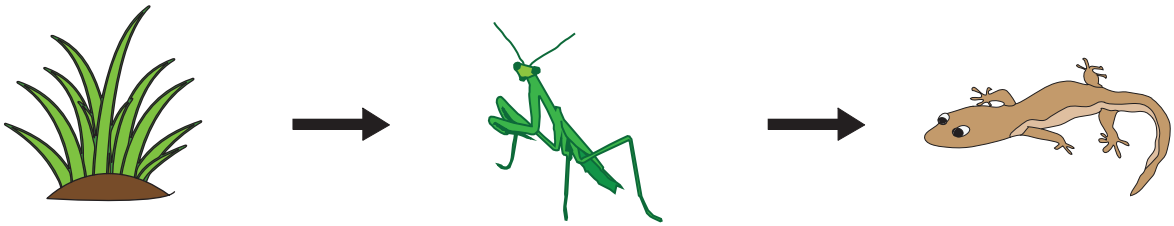

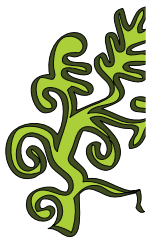

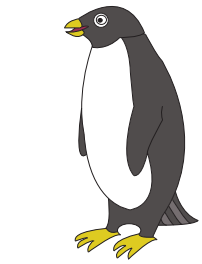

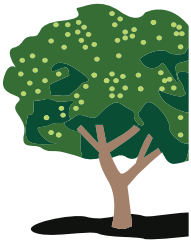

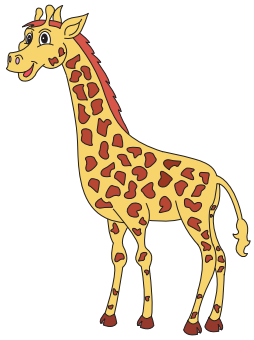

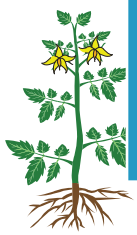

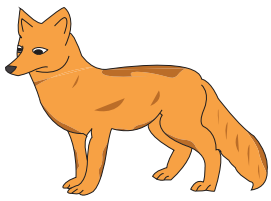

PREVIEW

Access the largest collection of worksheets for just $19.95 per year!

Members, please log in to download this worksheet.

Log in

Not a member? Please sign up to gain complete access.

Sign up

www.mathworksheets4kids.com

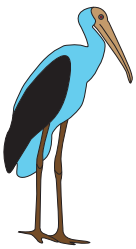

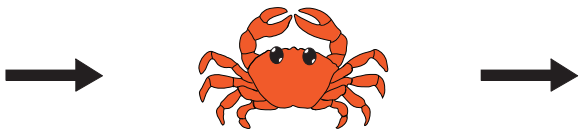

Name : _____

Answer key

Food Chains

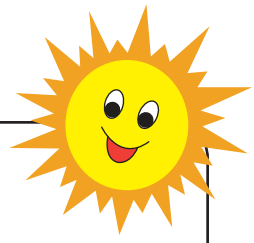

Check the sequence that shows the correct energy flow.

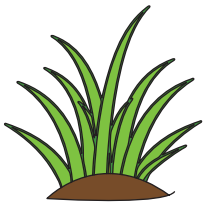

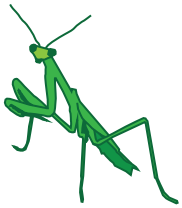

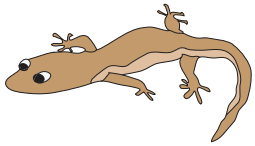

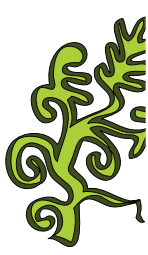

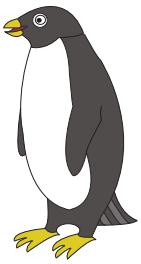

PREVIEW

Access the largest collection of worksheets for just **$19.95** per year!

Members, please log in to download this worksheet.

Log in

Not a member? Please sign up to gain complete access.

Sign up

www.mathworksheets4kids.com

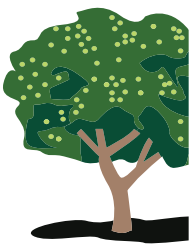

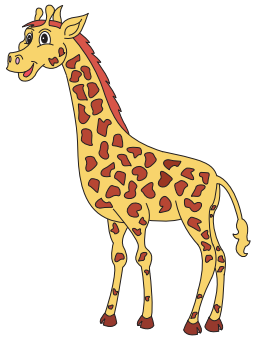

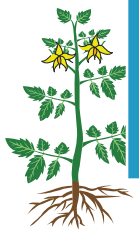

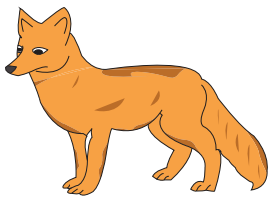

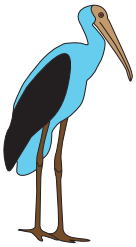

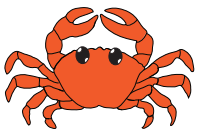

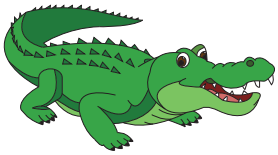