Name : _____

Simple Machines

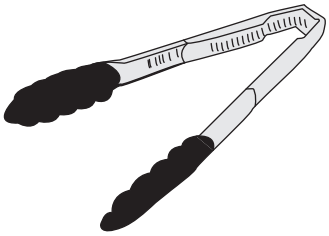

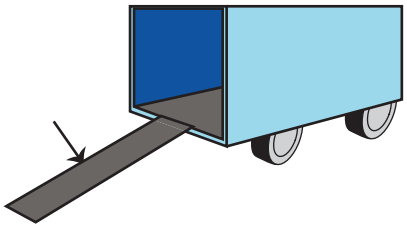

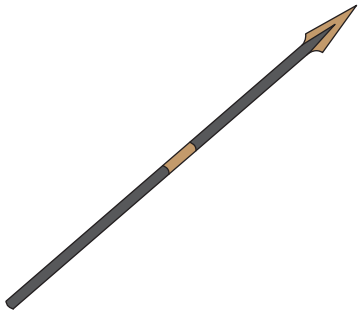

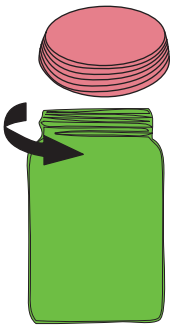

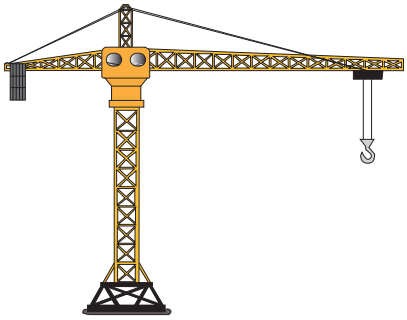

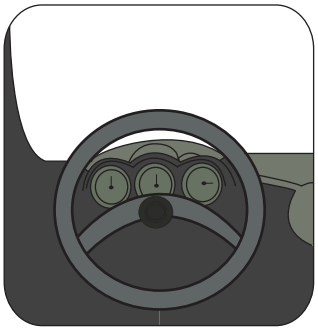

Using the word bank, identify the type of simple machine associated with each object.

lever	screw	pulley
inclined plane	wedge	wheel and axle