Name : _____

Weather Graph

Observe and record the weather in your locality.

Month _____

	1	2	3	4	5	6	7	20	21	22	23	24	25	26	27	28	29	30	31
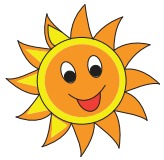																			
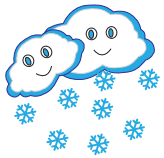																			
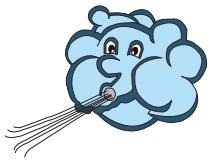																			
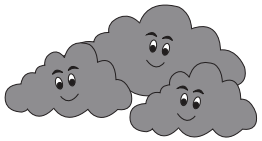																			
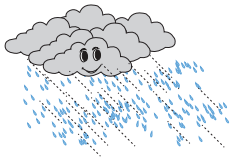																			
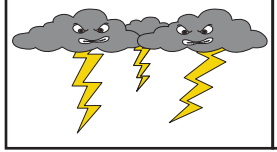																			

PREVIEW

Gain complete access to the largest collection of worksheets in all subjects!

Members, please log in to download this worksheet.

Not a member? Please sign up to gain complete access.

www.mathworksheets4kids.com