Name : _____

Identifying & Naming 2D Shapes

Identify each 2D shape and write its name.

1)

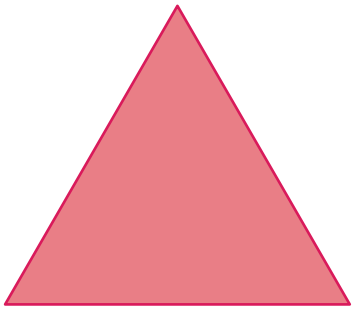

_____

2)

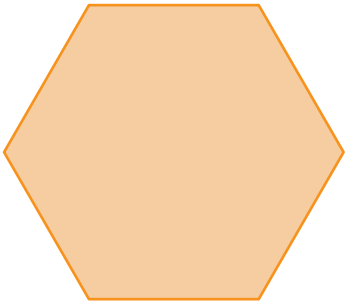

_____

3)

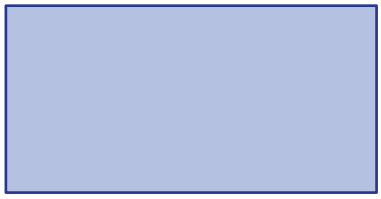

_____

4)

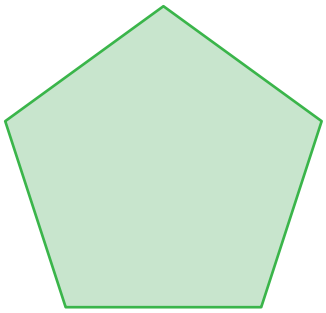

_____

5)

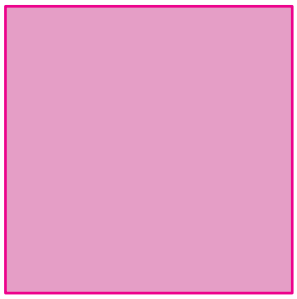

_____

6)

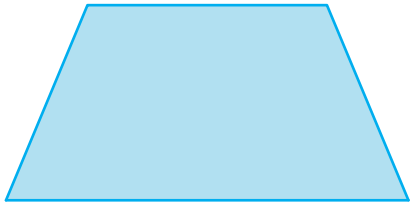

_____

7)

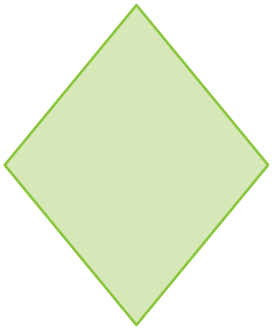

_____

8)

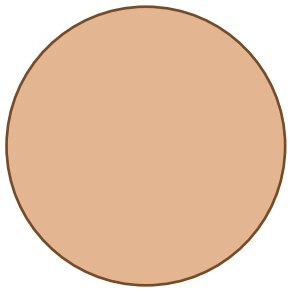

_____

9)

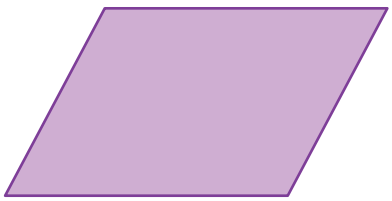

_____

Answer Key

Name : _____

Identifying & Naming 2D Shapes

Identify each 2D shape and write its name.

1)

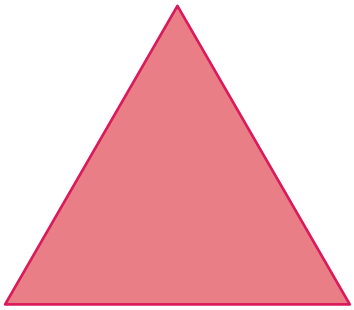

triangle

2)

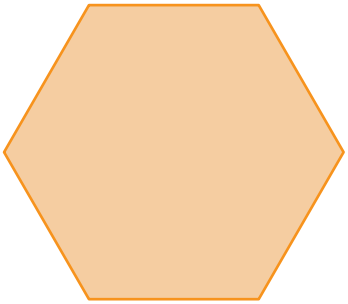

hexagon

3)

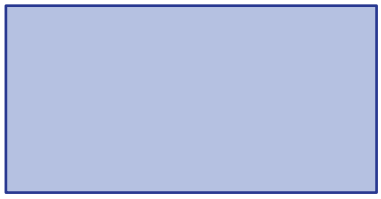

rectangle

4)

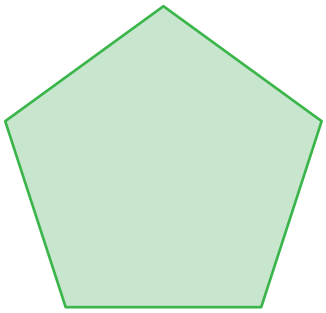

pentagon

5)

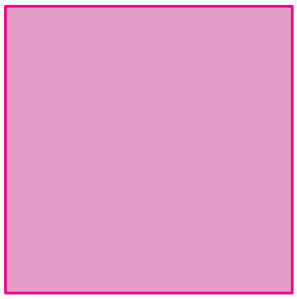

square

6)

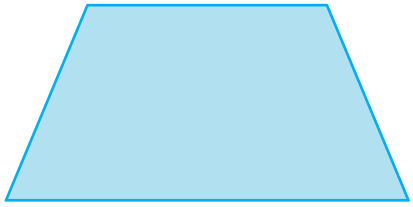

trapezoid

7)

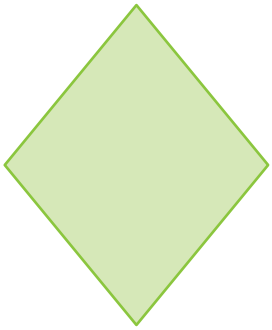

rhombus

8)

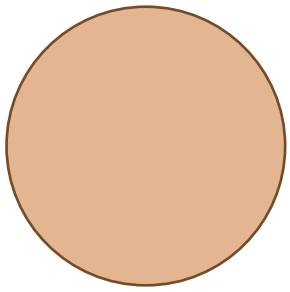

circle

9)

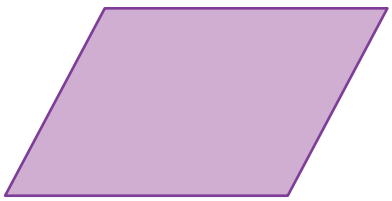

parallelogram