Name : _____

Skip Counting by 10s

Sheet 1

1) Count by 10s, and write how many tubes of lipstick are there in all.

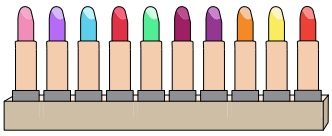

10

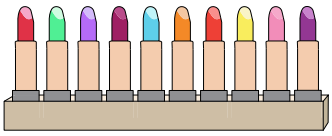

20

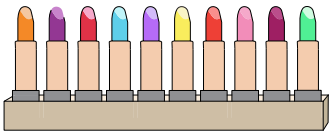

_____

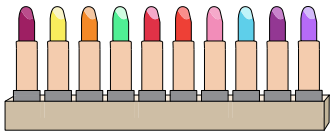

_____

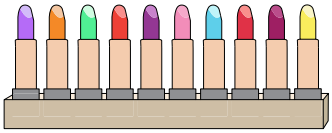

_____

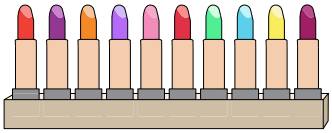

_____

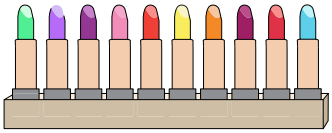

_____

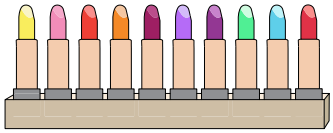

_____

2) Count by 10s, and write how many balls are there in total.

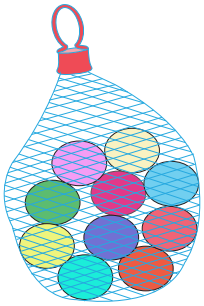

_____

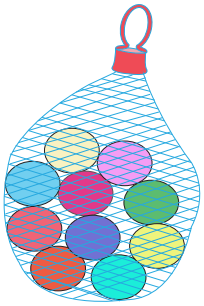

_____

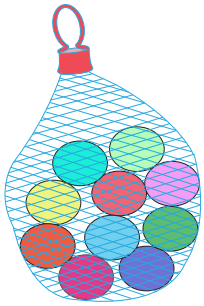

_____

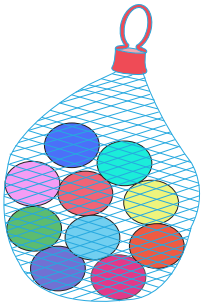

_____

3) Count by 10s, and write how many jars are there altogether.

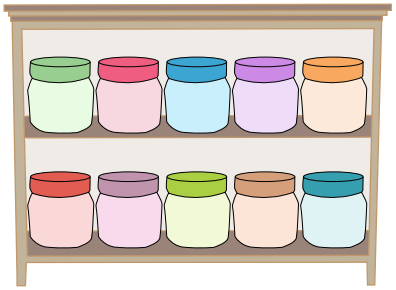

_____

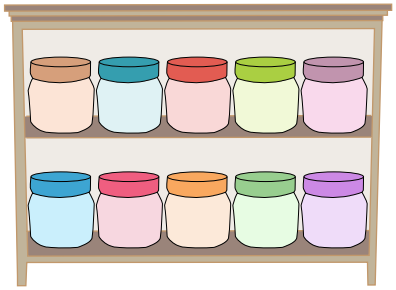

_____

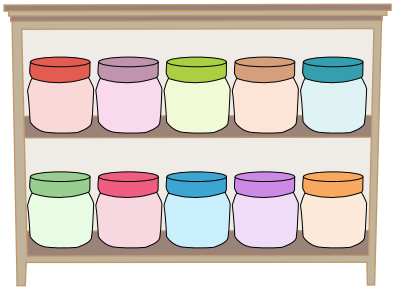

_____

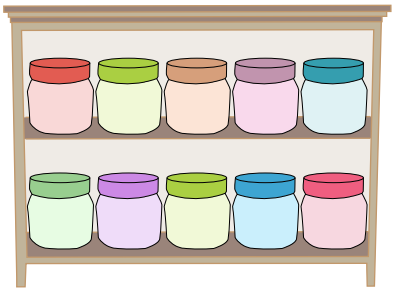

_____

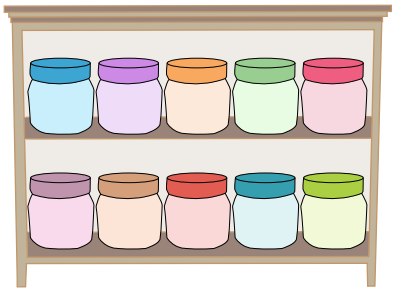

_____

Name : _____

Answer Key

Skip Counting by 10s

Sheet 1

1) Count by 10s, and write how many tubes of lipstick are there in all.

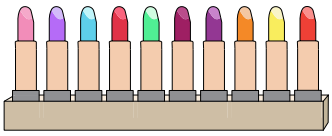

10

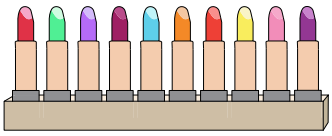

20

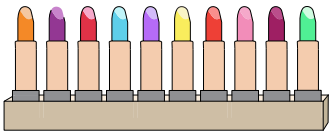

30

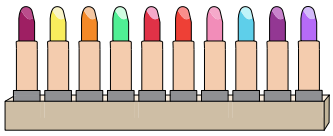

40

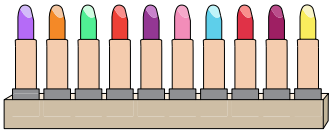

50

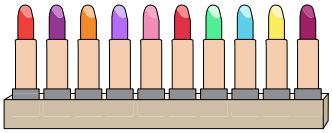

60

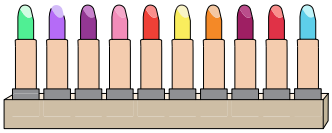

70

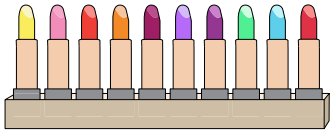

80

2) Count by 10s, and write how many balls are there in total.

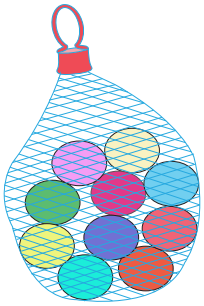

10

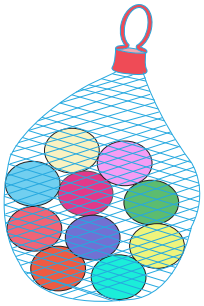

20

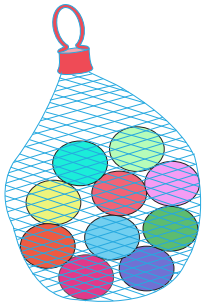

30

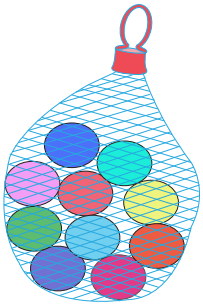

40

3) Count by 10s, and write how many jars are there altogether.

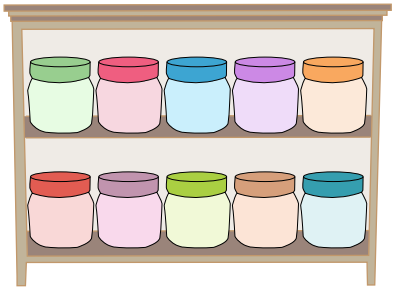

10

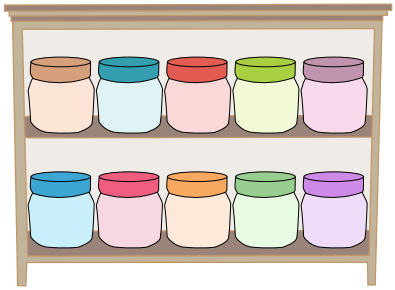

20

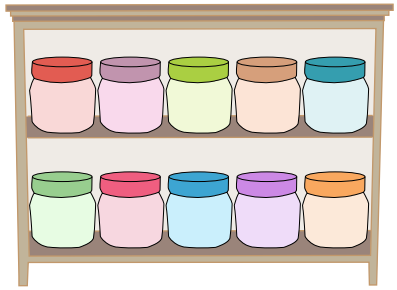

30

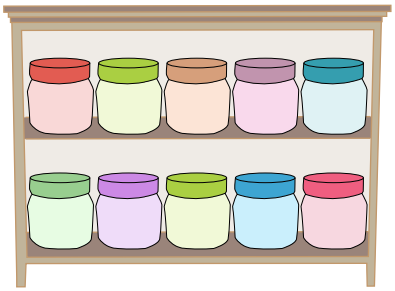

40

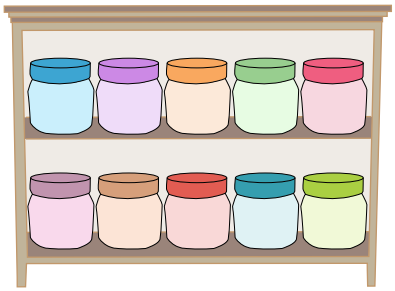

50