Name : _____

Skip Counting by 10s

Sheet 3

1)

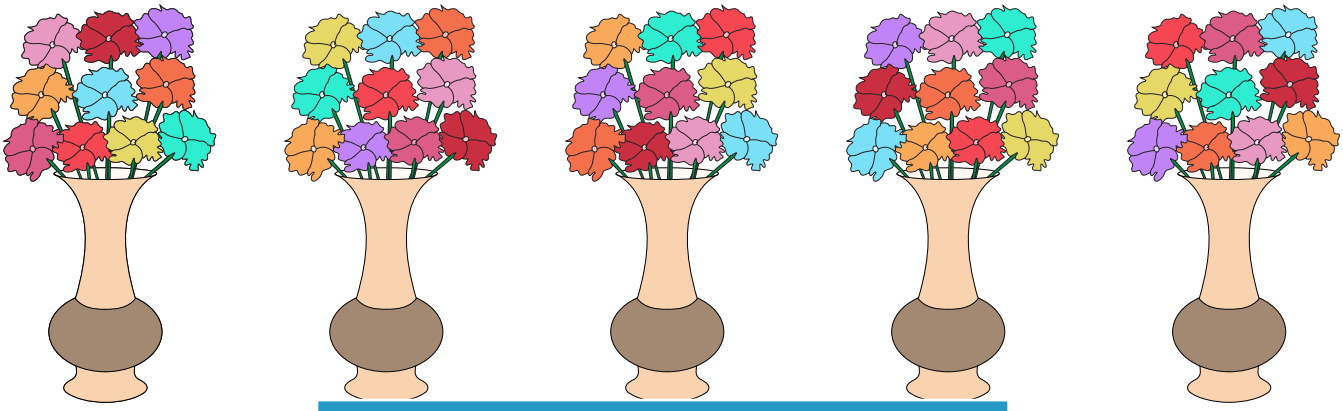

Count by 10s, and write how many flowers are there in all.

10 _____ _____ _____ _____

2)

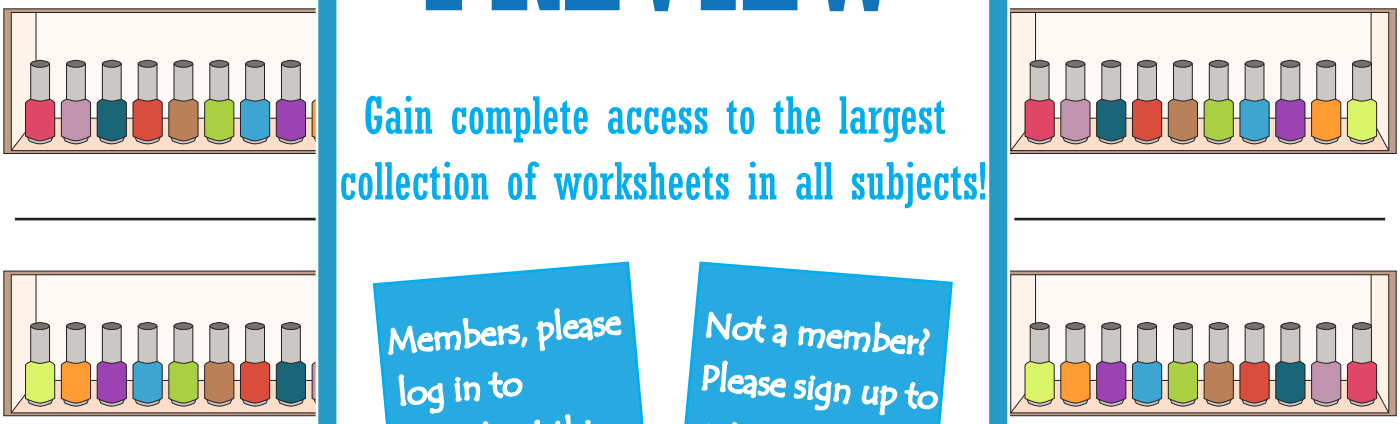

Count by 10s, and w in total.

_____ _____

_____ _____

3)

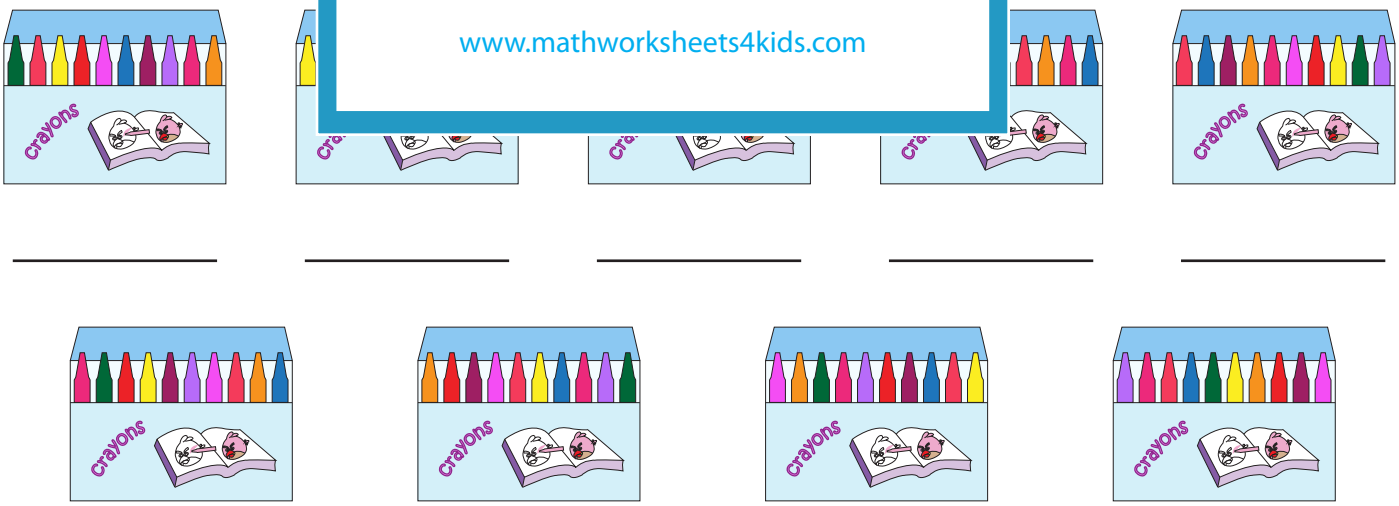

Count by 10s, and w

_____ _____ _____ _____ _____

_____ _____ _____ _____

PREVIEW

Gain complete access to the largest collection of worksheets in all subjects!

Members, please log in to download this worksheet.

Not a member? Please sign up to gain complete access.

www.mathworksheets4kids.com

Name : _____

Answer Key

Skip Counting by 10s

Sheet 3

1)

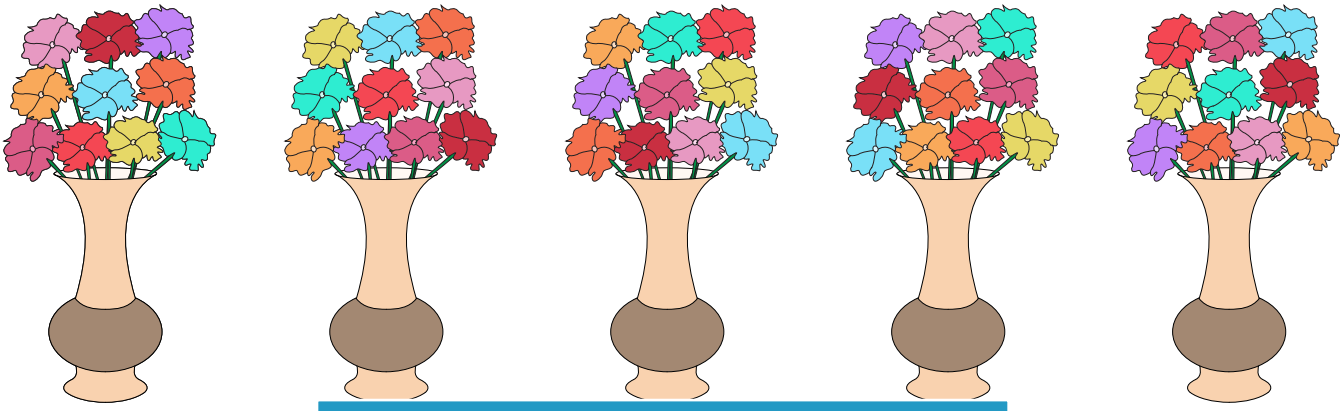

Count by 10s, and write how many flowers are there in all.

10 _____ _____ _____ _____ 50

2)

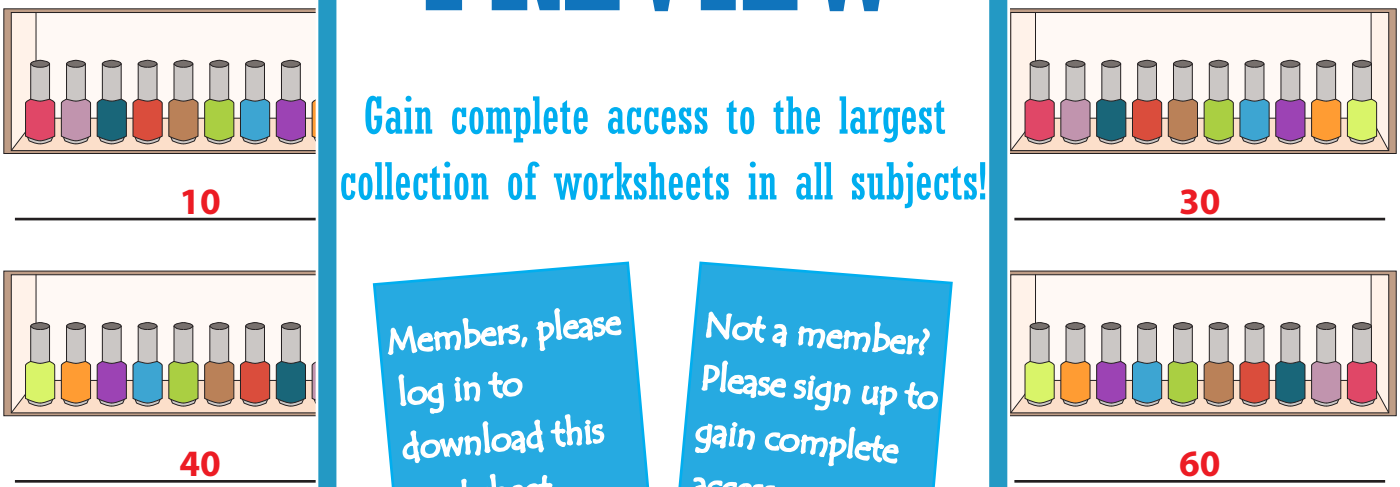

Count by 10s, and w in total.

10 _____ _____ 30

40 _____ _____ 60

3)

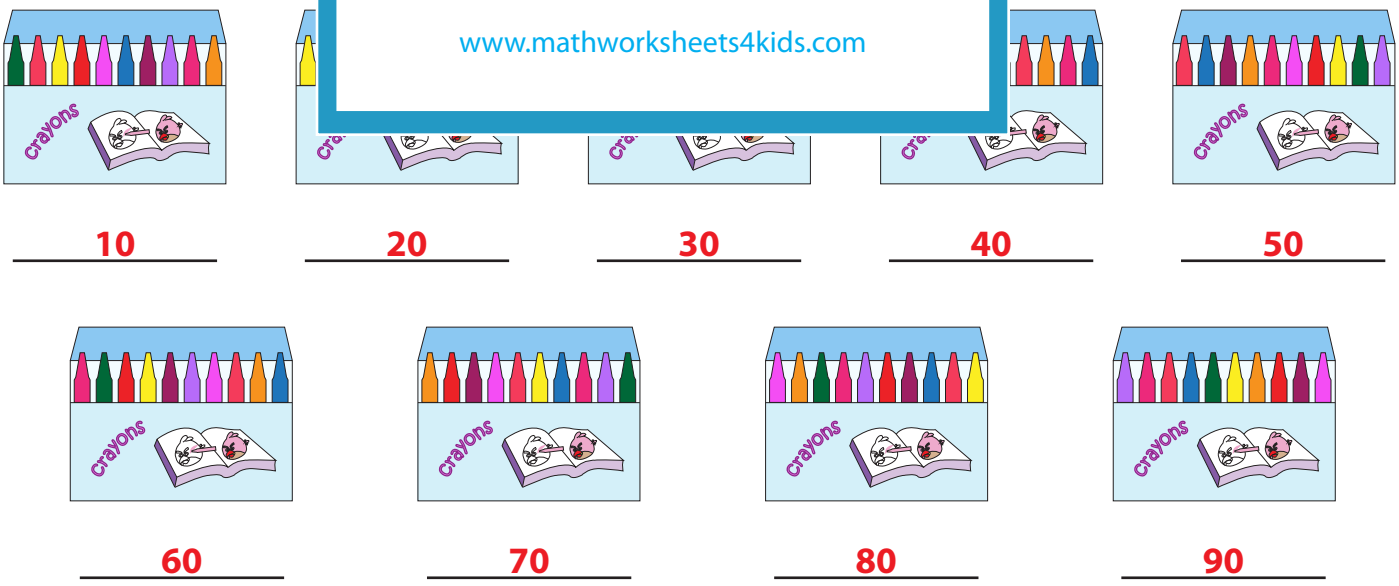

Count by 10s, and w

10 _____ 20 _____ 30 _____ 40 _____ 50 _____

60 _____ 70 _____ 80 _____ 90 _____

PREVIEW

Gain complete access to the largest collection of worksheets in all subjects!

Members, please log in to download this worksheet.

Not a member? Please sign up to gain complete access.

www.mathworksheets4kids.com