Name : _____

Skip Counting by 11s

Sheet 1

1) Count by 11s, and write how many fish are there in total.

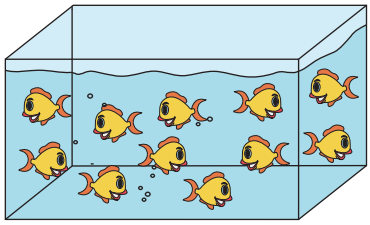

11

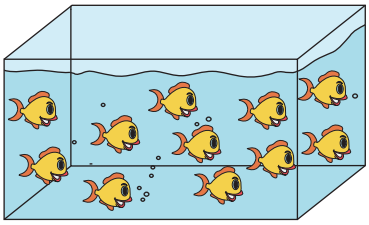

22

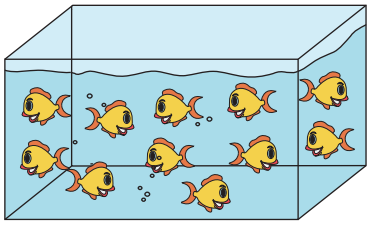

_____

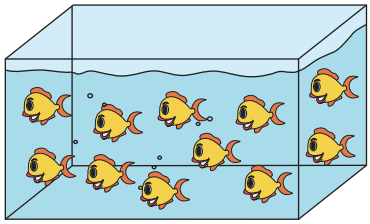

_____

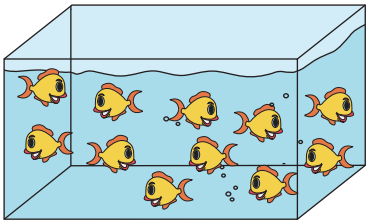

_____

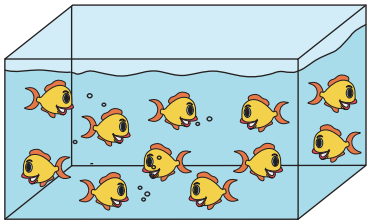

_____

2) Count by 11s, and write how many flowers are there in all.

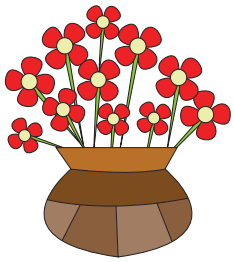

_____

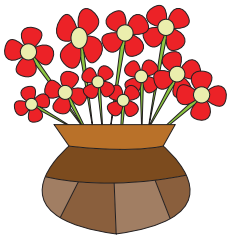

_____

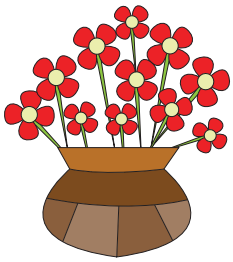

_____

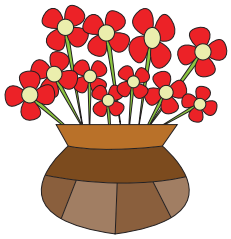

_____

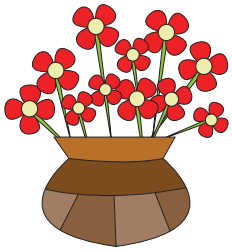

_____

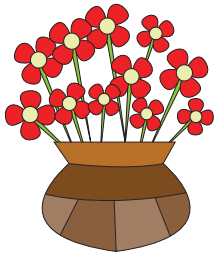

_____

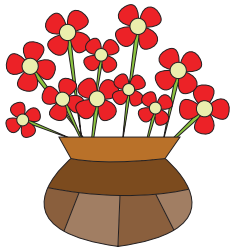

_____

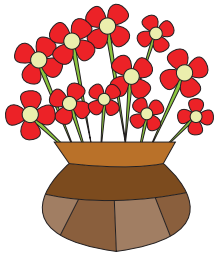

_____

3) Count by 11s, and write how many oranges are there altogether.

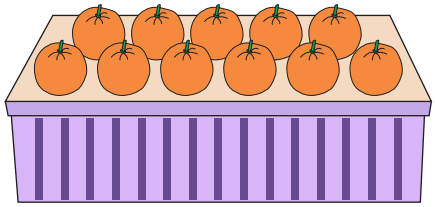

_____

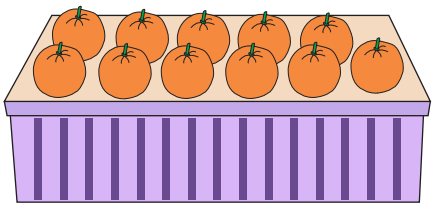

_____

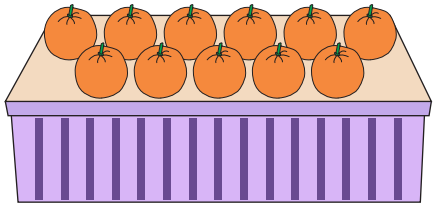

_____

Name : _____

Answer Key

Skip Counting by 11s

Sheet 1

1) Count by 11s, and write how many fish are there in total.

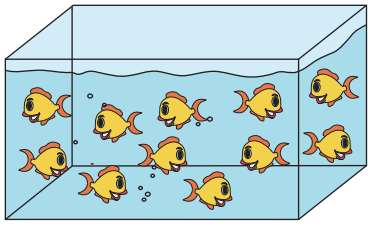

11

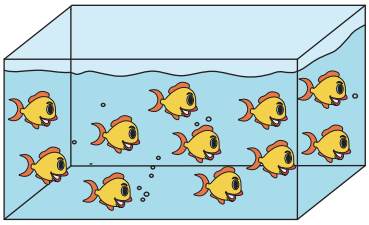

22

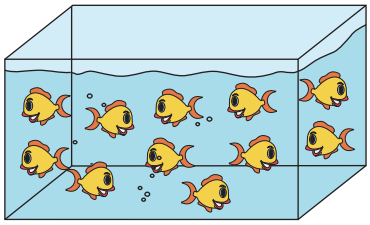

33

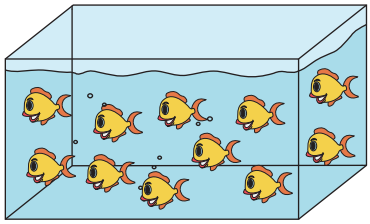

44

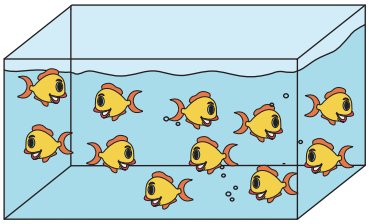

55

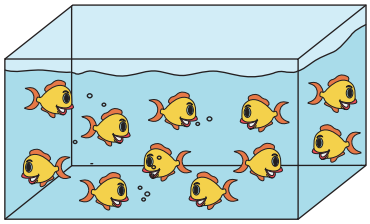

66

2) Count by 11s, and write how many flowers are there in all.

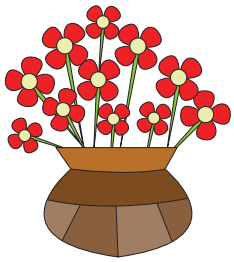

11

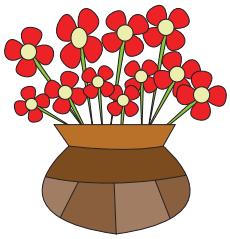

22

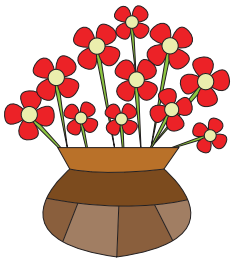

33

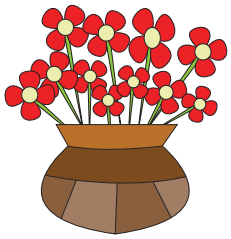

44

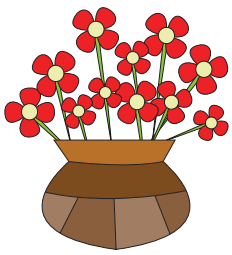

55

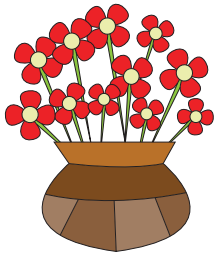

66

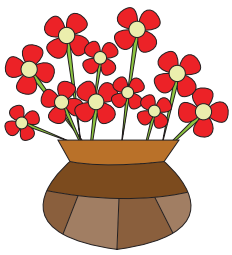

77

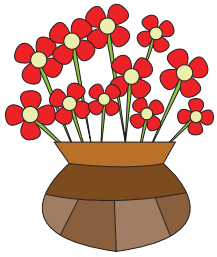

88

3) Count by 11s, and write how many oranges are there altogether.

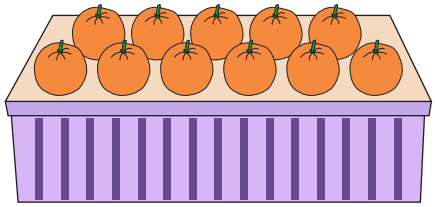

11

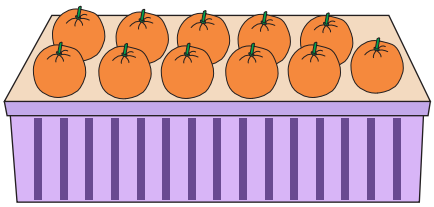

22

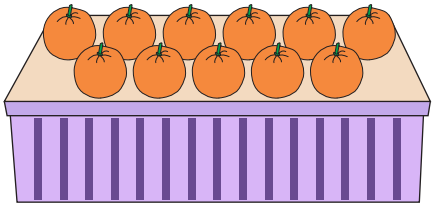

33