Name : _____

Skip Counting by 11s

Type 1: S4

Count by 11s, and fill in the missing numbers.

1 22 33 77

2 187

3 176

4 66 77

5 132 143

PREVIEW

Gain complete access to the largest collection of worksheets in all subjects!

Members, please log in to download this worksheet.

Not a member? Please sign up to gain complete access.

www.mathworksheets4kids.com

Name : _____

Answer Key

Skip Counting by 11s

Type 1: S4

Count by 11s, and fill in the missing numbers.

1. 22, 33, **44**, **55**, **66**, 77

2. **143**, [illegible], 187, **198**

3. **121**, [illegible], **165**, 176

4. 66, 77, [illegible], **99**, **110**, **121**

5. **110**, **121**, 132, 143, **154**, **165**

PREVIEW

Gain complete access to the largest collection of worksheets in all subjects!

Members, please log in to download this worksheet.

Not a member? Please sign up to gain complete access.

www.mathworksheets4kids.com