Name : _____

Skip Counting by 11s

Type 1: S5

Count by 11s, and fill in the missing numbers.

1 143 154 165

2 77

3 99 143

4 55 99 110

5 154 209

PREVIEW

Gain complete access to the largest collection of worksheets in all subjects!

Members, please log in to download this worksheet.

Not a member? Please sign up to gain complete access.

www.mathworksheets4kids.com

Name : _____

Answer Key

Skip Counting by 11s

Type 1: S5

Count by 11s, and fill in the missing numbers.

1. 121, 132, 143, 154, 165, 176

2. 33, [illegible], 77, 88

3. 99, [illegible], 143, 154

4. 55, 66, [illegible], 88, 99, 110

5. 154, 165, 176, 187, 198, 209

PREVIEW

Gain complete access to the largest collection of worksheets in all subjects!

Members, please log in to download this worksheet.

Not a member? Please sign up to gain complete access.

www.mathworksheets4kids.com