Name : _____

Skip Counting by 5s

Sheet 1

1)

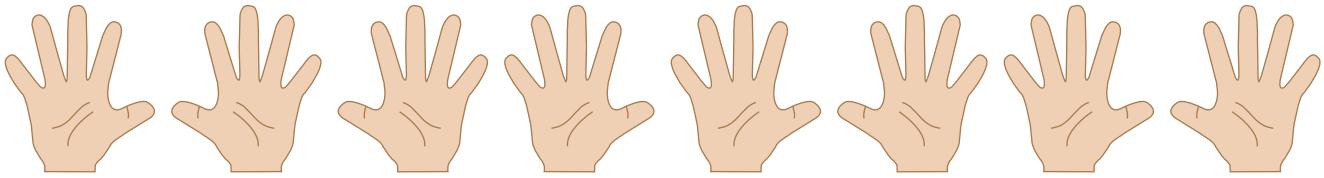

Count by 5s, and write how many fingers are there altogether.

5 10 15 20 25 30 35 40

2)

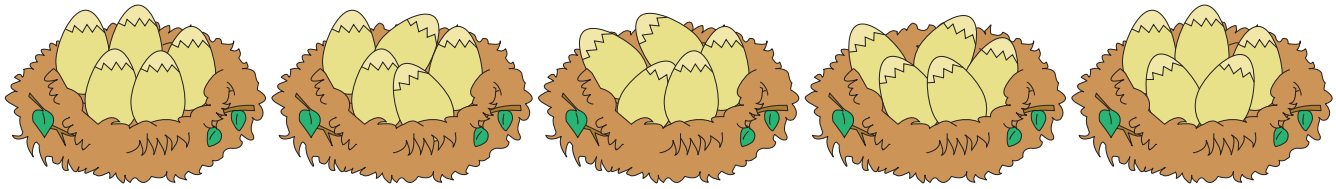

Count by 5s, and write how many eggs are there in all.

_____ _____ _____ _____ _____

3)

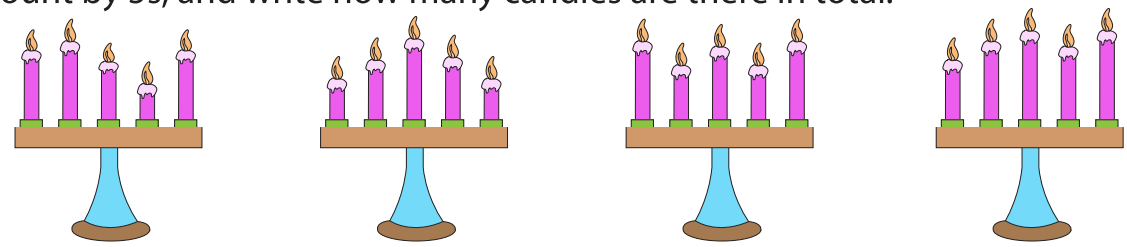

Count by 5s, and write how many candles are there in total.

_____ _____ _____ _____

4)

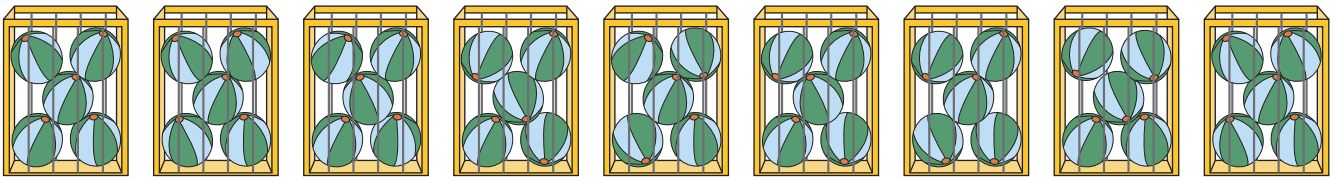

Count by 5s, and write how many balls are there in all.

_____ _____ _____ _____ _____ _____ _____ _____ _____

5)

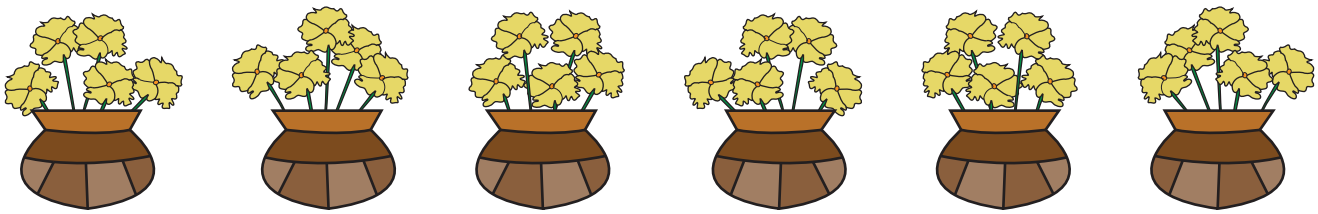

Count by 5s, and write how many flowers are there in total.

_____ _____ _____ _____ _____ _____