Name : _____

Skip Counting by 5s

Type 1: S1

Count by 5s, and fill in the missing numbers on the apples.

1 | | | | 35 | 40 |

2 | | 10 | | 20 | | 30

3 | | | 50 | | 60 |

4 | | 75 | | 85 | | 95

5 | 55 | | 65 | 70 | |