Name : _____

Skip Counting by 6s

T1S1

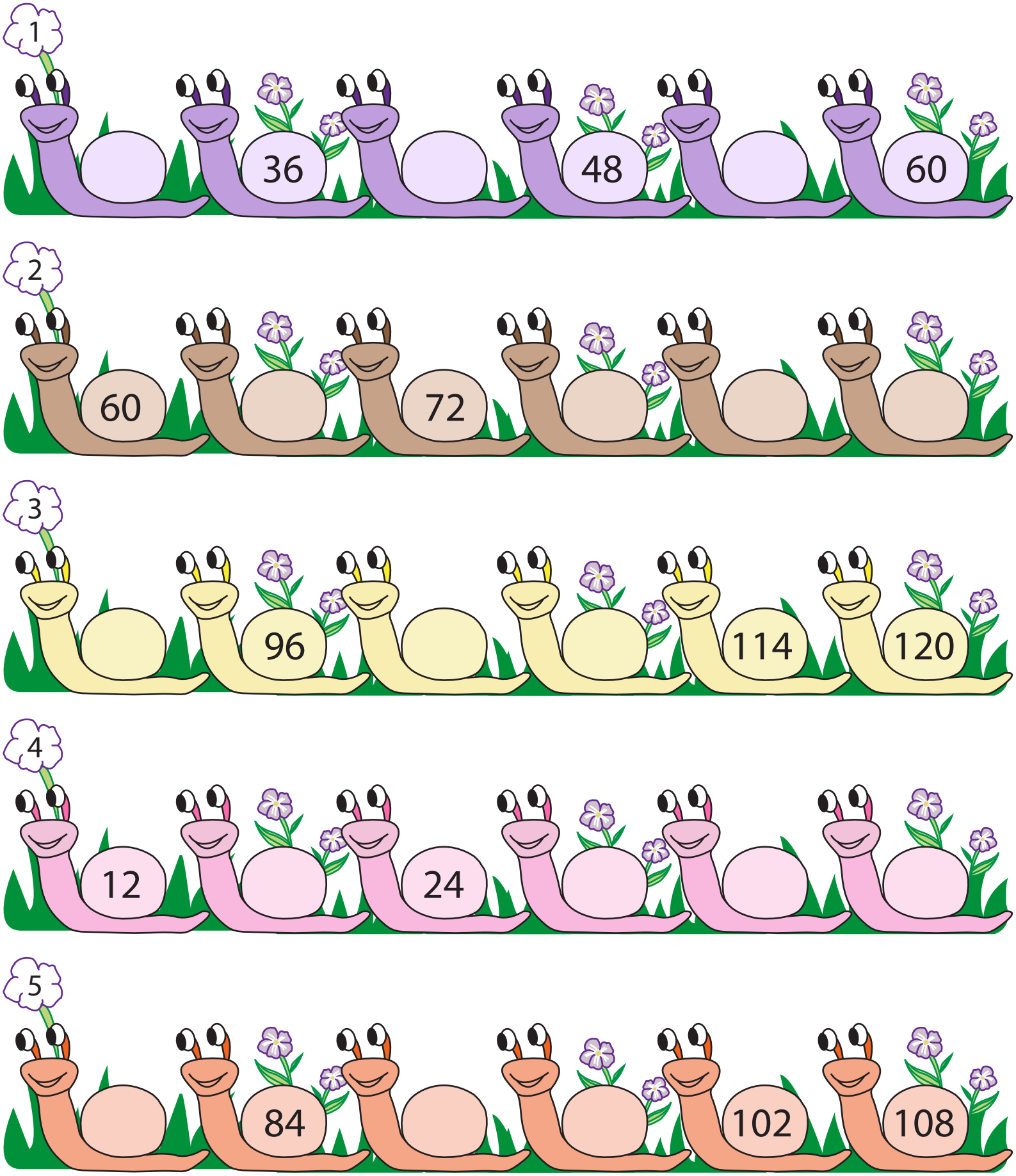

Count by 6s, and fill in the missing numbers on the snails.

Name : _____

Answer Key

Skip Counting by 6s

T1S1

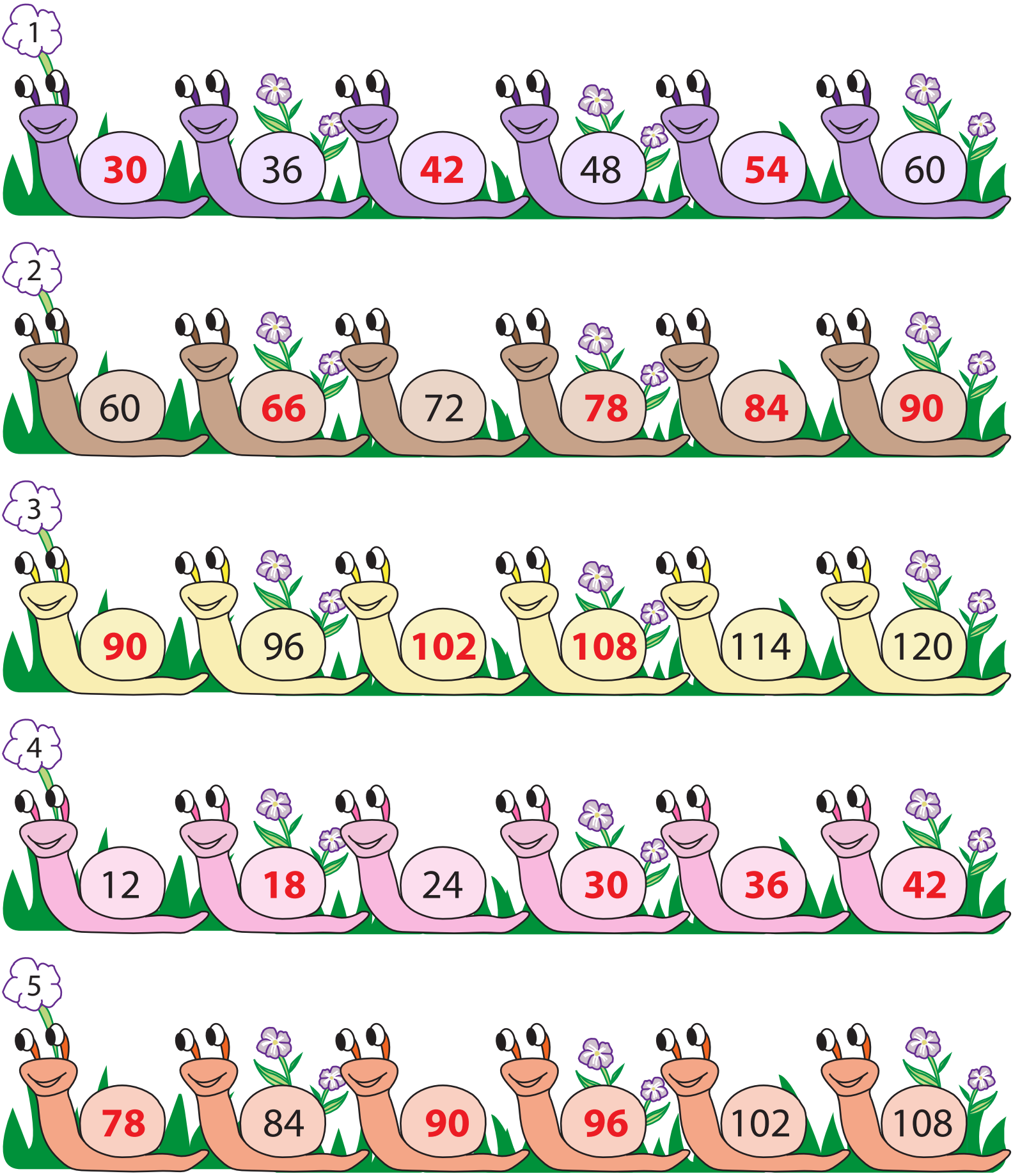

Count by 6s, and fill in the missing numbers on the snails.