Name : _____

Skip Counting by 7s

Sheet 1

1)

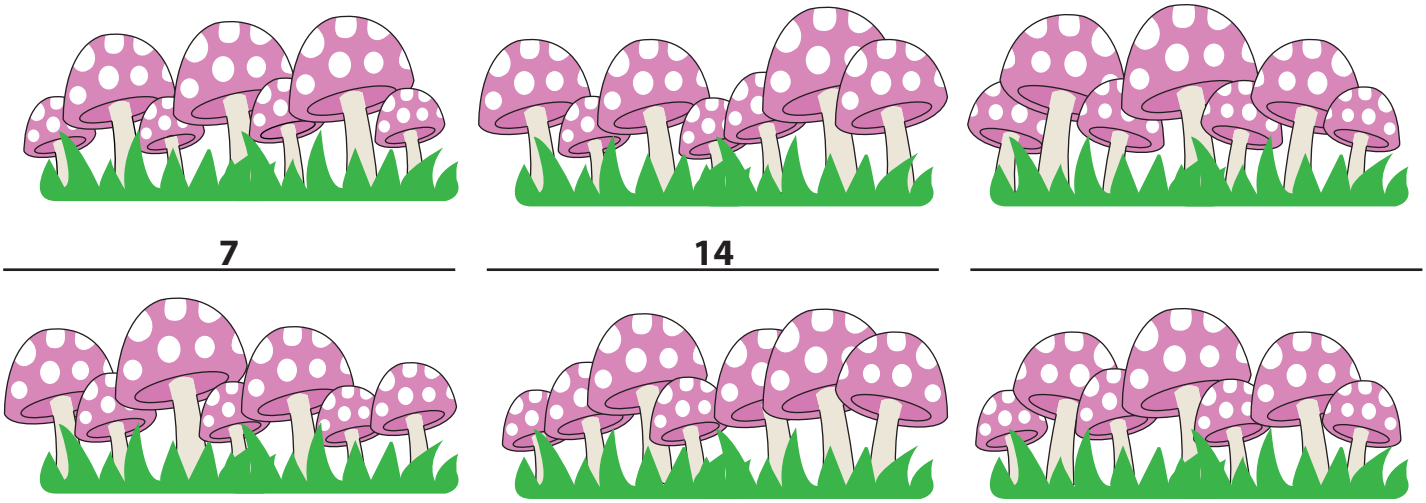

Count by 7s, and write how many mushrooms are there in all.

7 _____ 14 _____ _____

_____ _____ _____

2)

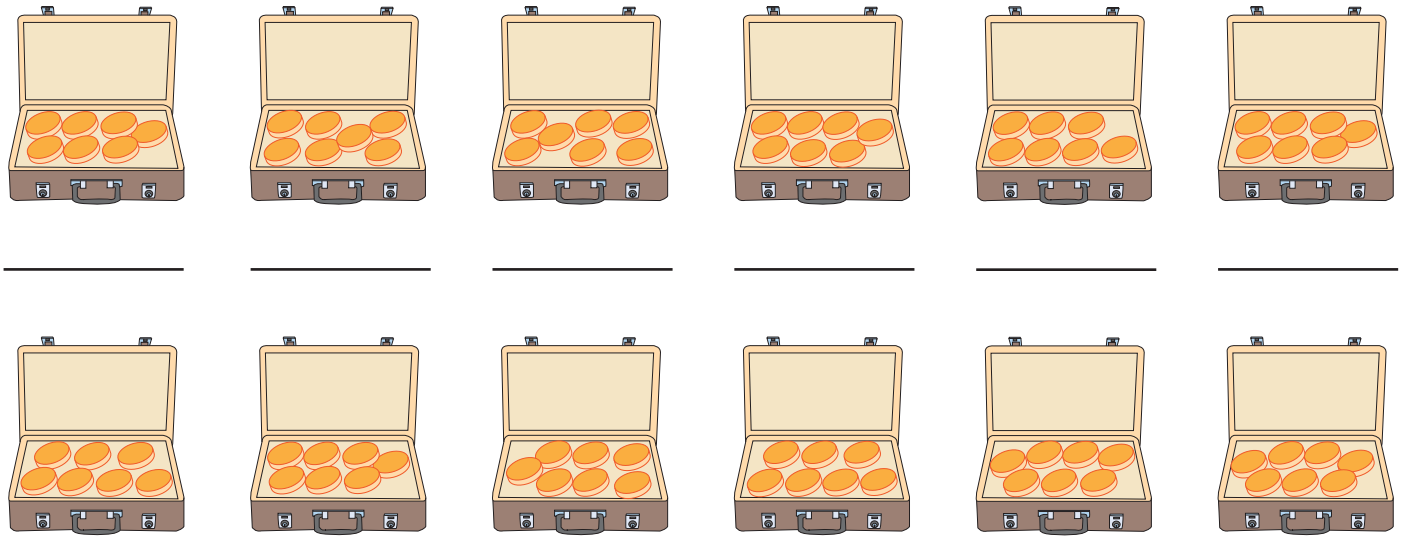

Count by 7s, and write how many coins are there altogether.

_____ _____ _____ _____ _____ _____

_____ _____ _____ _____ _____ _____

3)

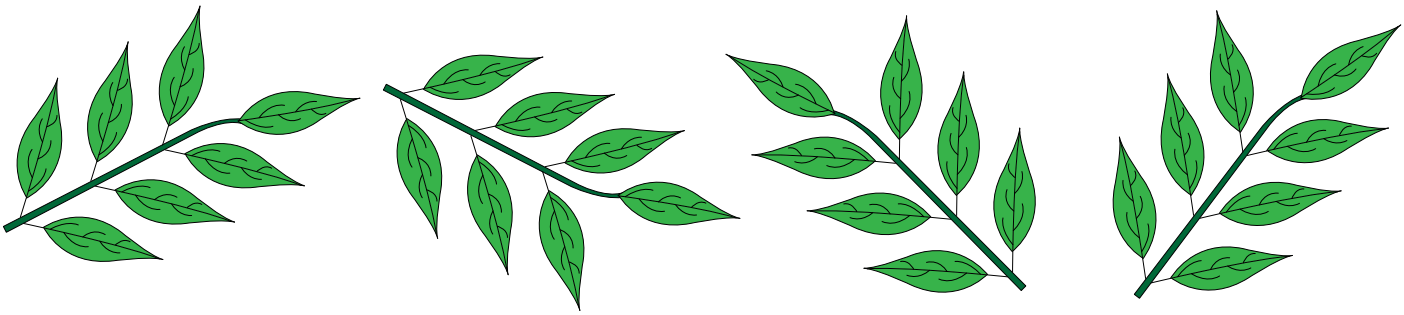

Count by 7s, and write how many leaves are there in total.

_____ _____ _____ _____

Name : _____

Answer Key

Skip Counting by 7s

Sheet 1

1) Count by 7s, and write how many mushrooms are there in all.

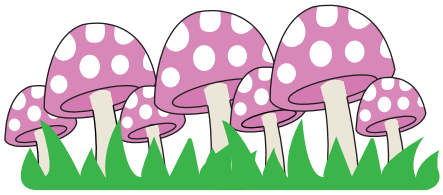

7

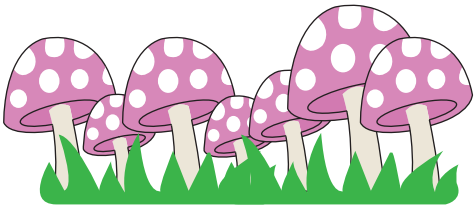

14

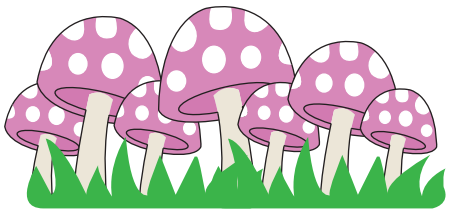

21

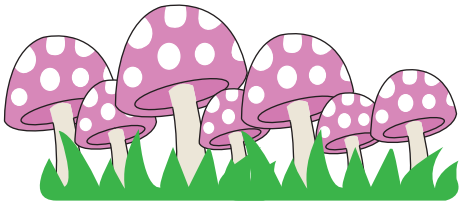

28

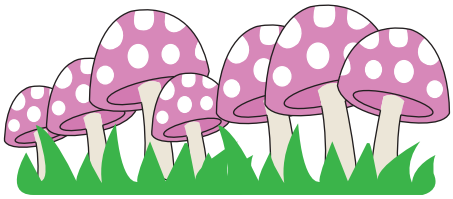

35

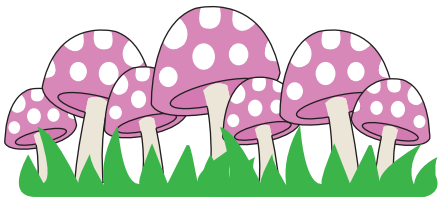

42

2) Count by 7s, and write how many coins are there altogether.

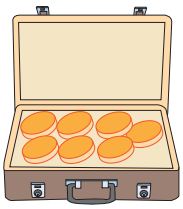

7

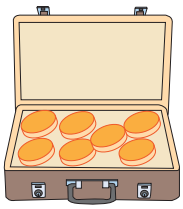

14

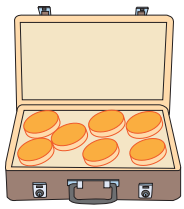

21

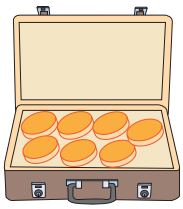

28

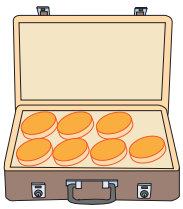

35

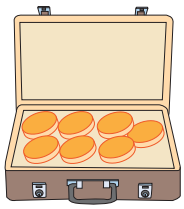

42

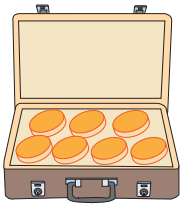

49

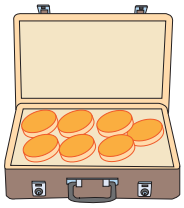

56

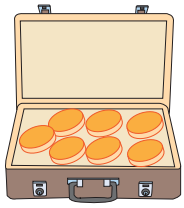

63

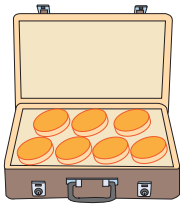

70

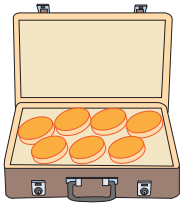

77

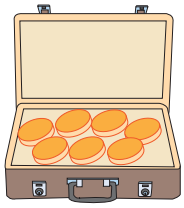

84

3) Count by 7s, and write how many leaves are there in total.

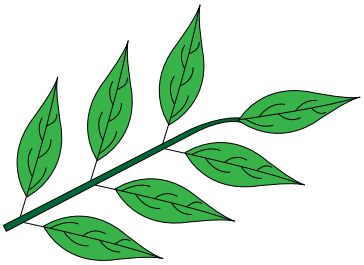

7

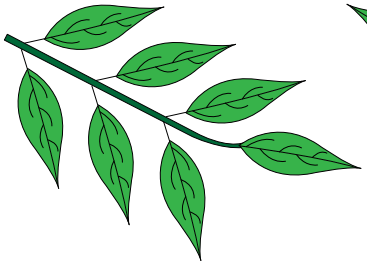

14

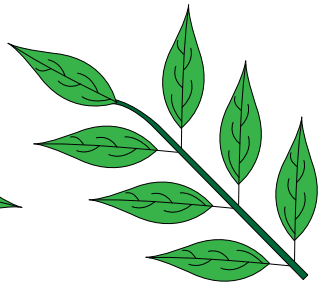

21

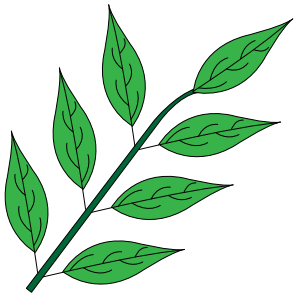

28