Name : _____

Skip Counting by 7s

Type 1: S1

Count by 7s, and fill in the missing numbers on the fish.

1)

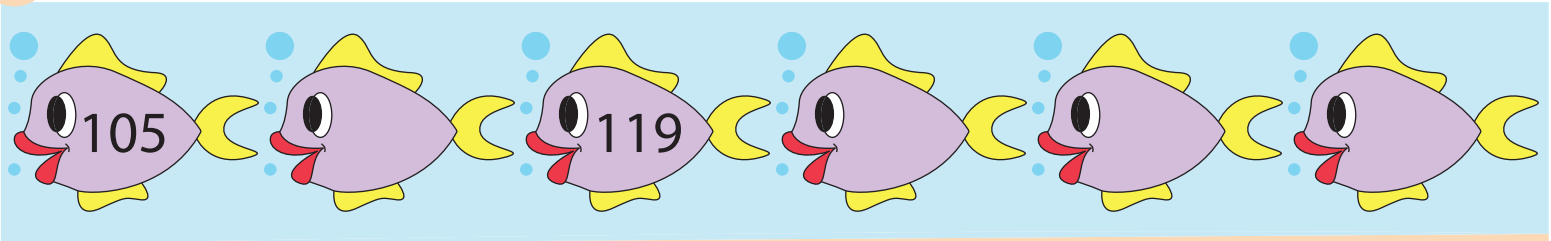

2)

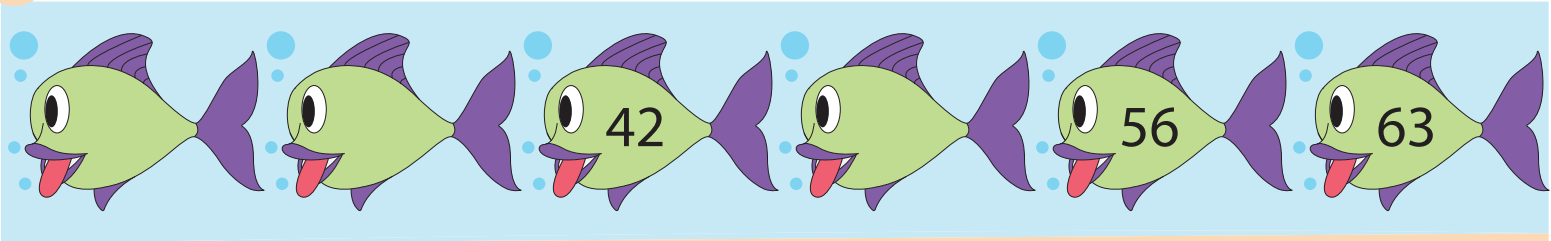

3)

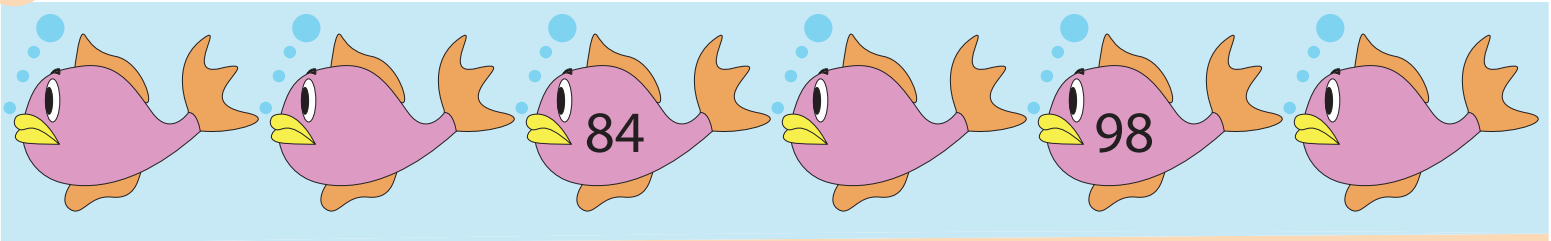

4)

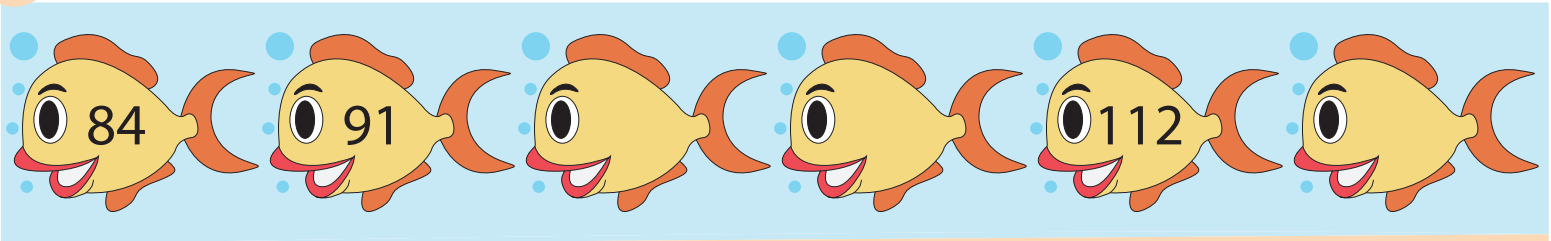

5)

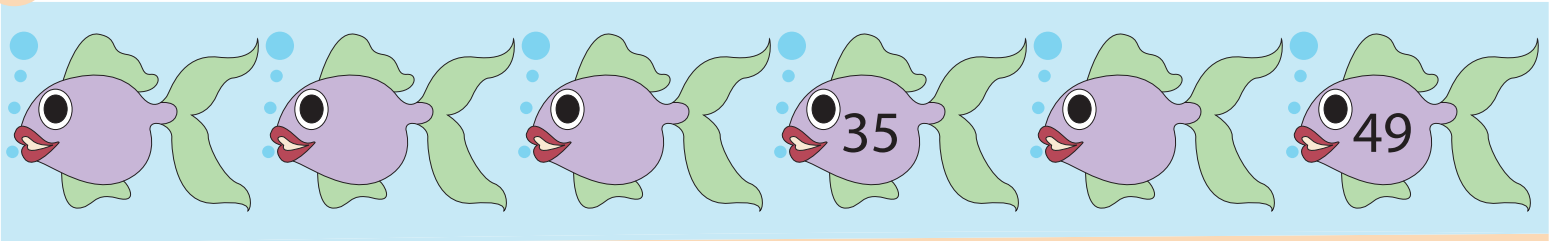

Name : _____

Answer Key

Skip Counting by 7s

Type 1: S1

Count by 7s, and fill in the missing numbers on the fish.

1)

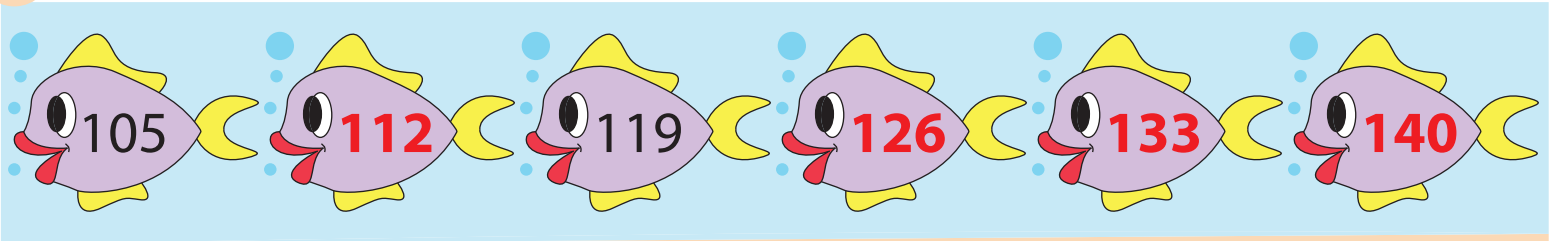

2)

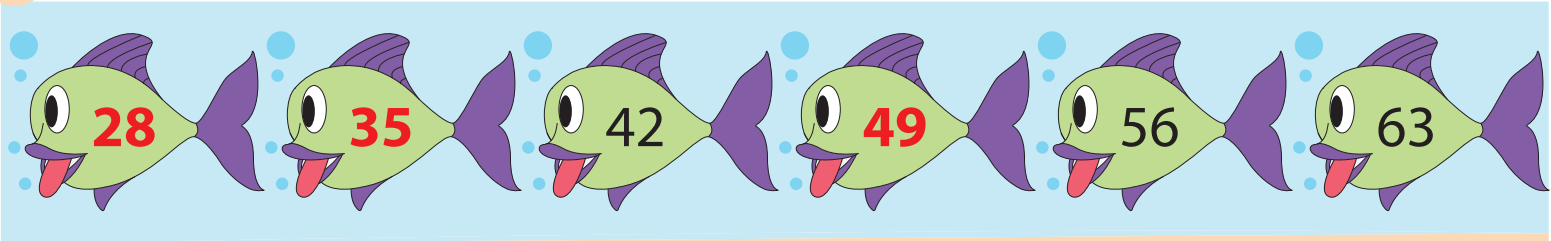

3)

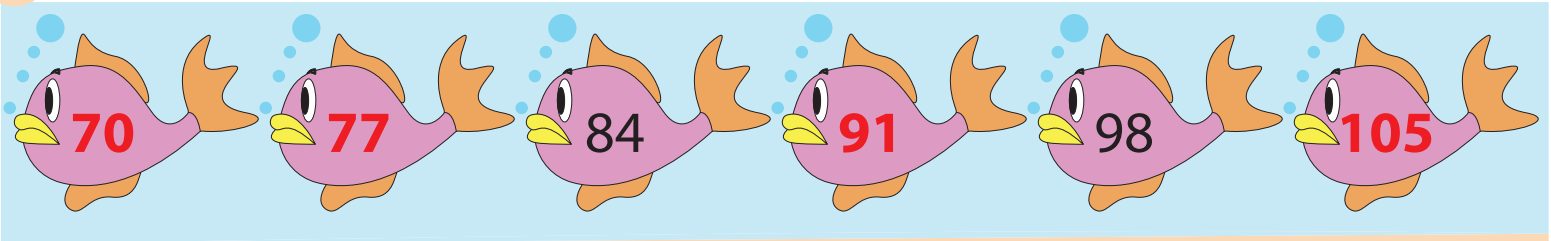

4)

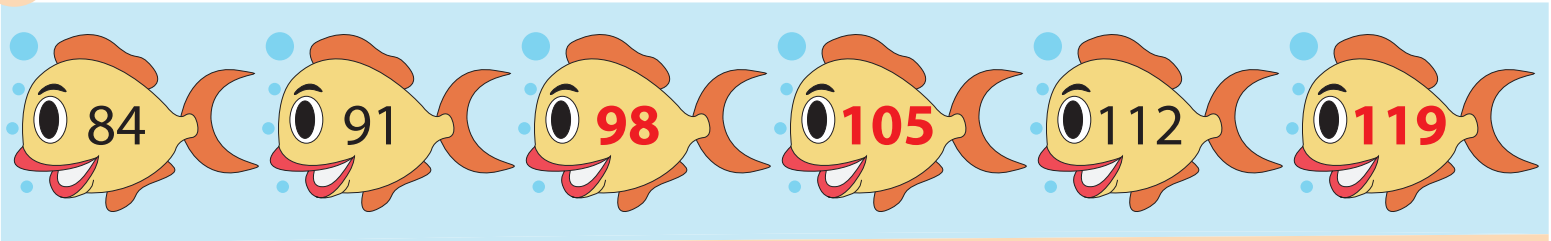

5)

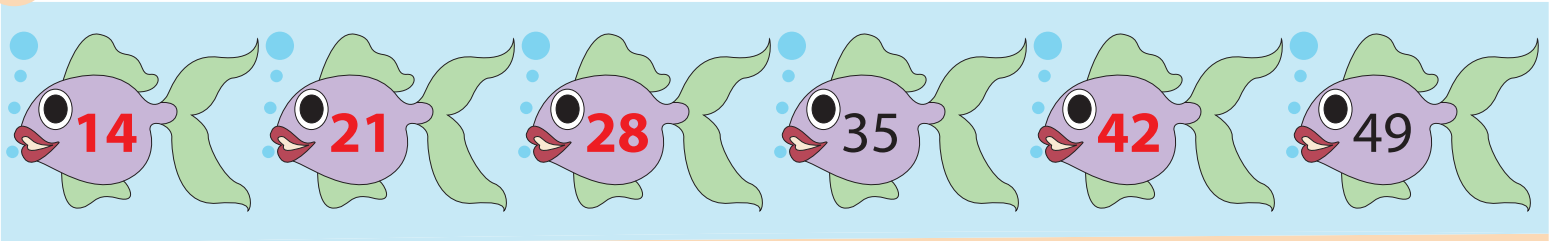