


Name : \_\_\_\_\_

## Skip Counting by 8s

Type 1: S3

Count by 8s, and fill in the missing numbers on the railroad cars.

1)



2)



Gain complete access to the largest collection of worksheets in all subjects!

Members, please log in to download this worksheet.

Not a member? Please sign up to gain complete access.

[www.mathworksheets4kids.com](http://www.mathworksheets4kids.com)

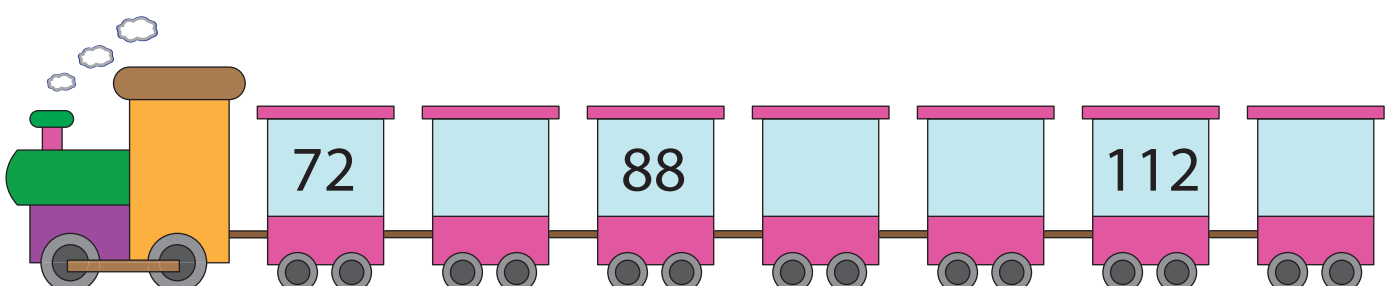
3)



4)



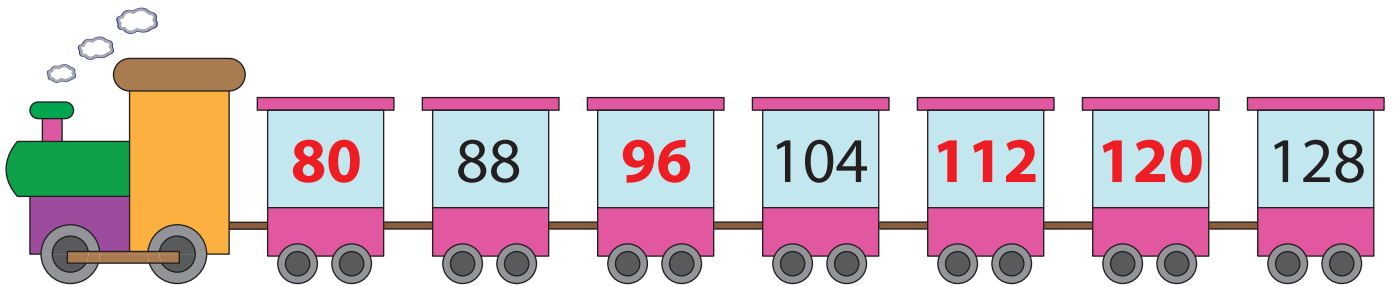
5)



## Skip Counting by 8s

Count by 8s, and fill in the missing numbers on the railroad cars.

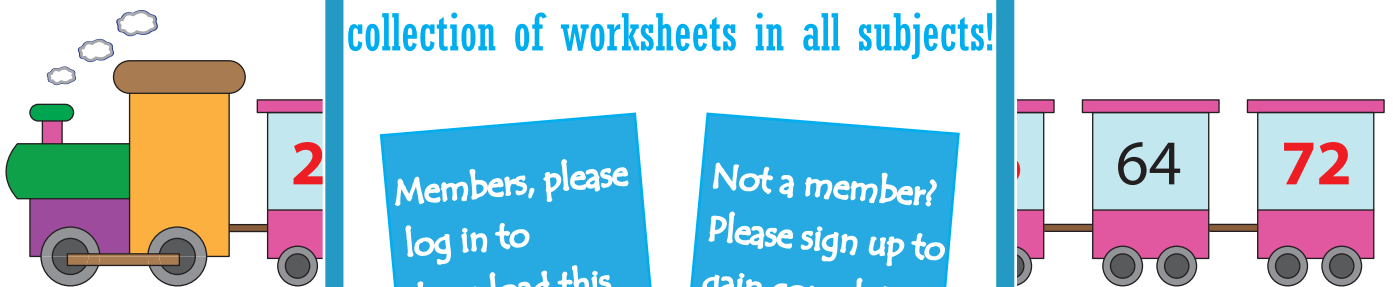
1)



2)



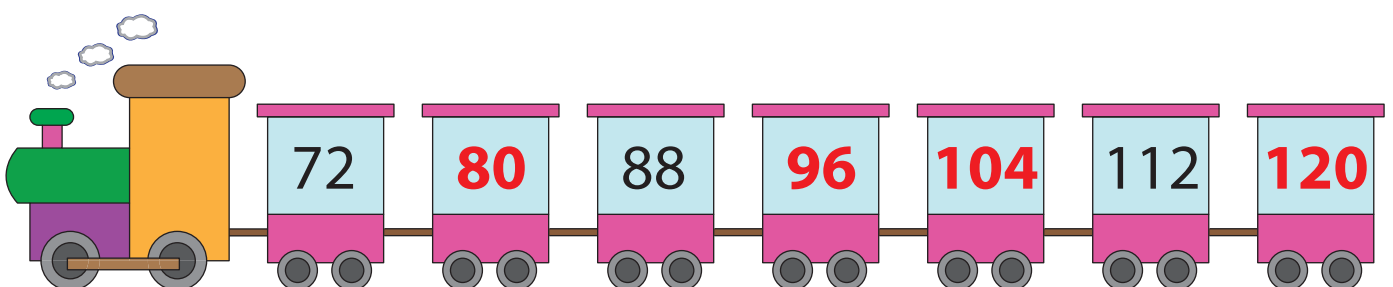
3)



4)



5)



**PREVIEW**

Gain complete access to the largest collection of worksheets in all subjects!

Members, please log in to download this worksheet.

Not a member? Please sign up to gain complete access.

[www.mathworksheets4kids.com](http://www.mathworksheets4kids.com)