Name : _____

Skip Counting by 9s

Sheet 1

1)

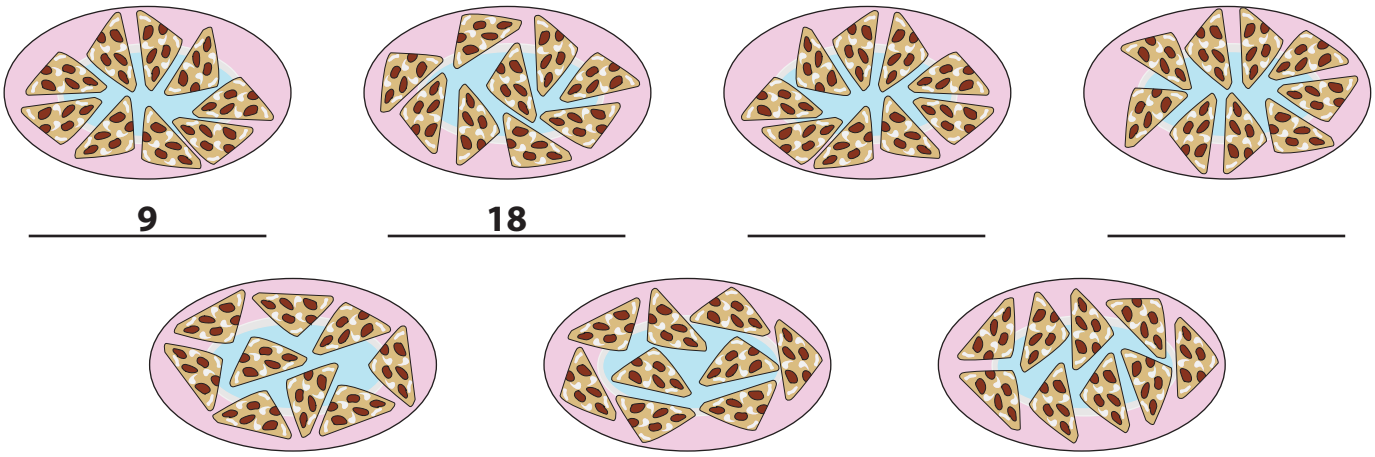

Count by 9s, and write how many slices of pizza are there in all.

9 _____ 18 _____ _____ _____

_____ _____ _____

2)

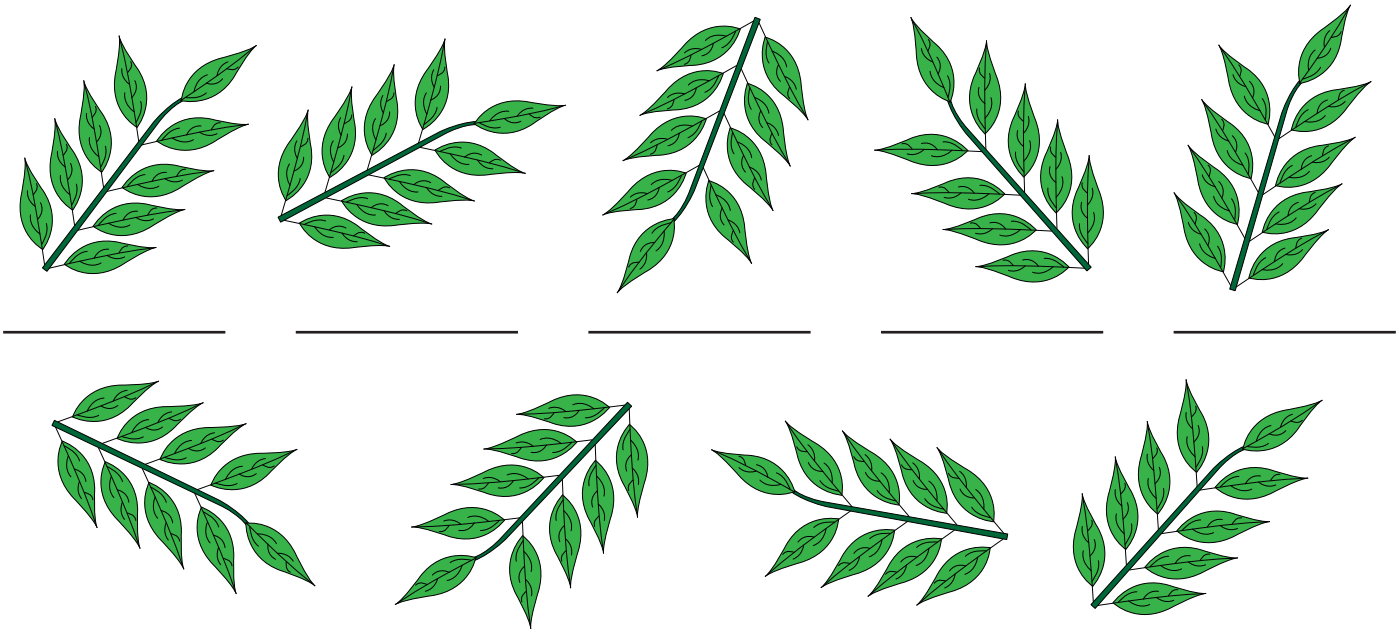

Count by 9s, and write how many leaves are there in total.

_____ _____ _____ _____ _____

_____ _____ _____ _____

3)

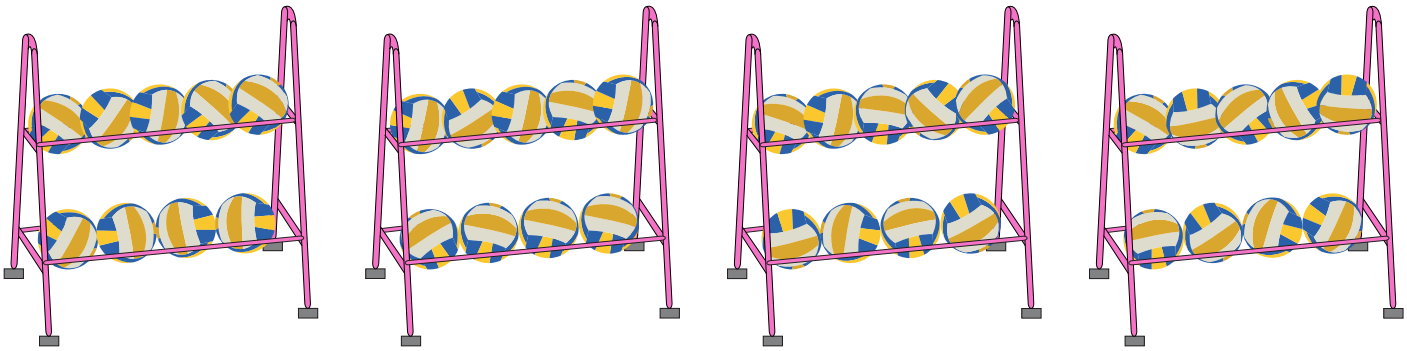

Count by 9s, and write how many volleyballs are there altogether.

_____ _____ _____ _____

Name : _____

Answer Key

Skip Counting by 9s

Sheet 1

1) Count by 9s, and write how many slices of pizza are there in all.

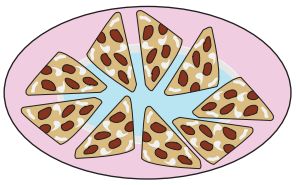

9

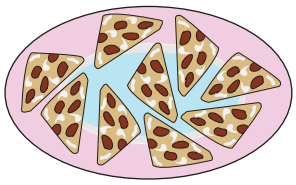

18

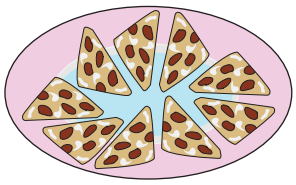

27

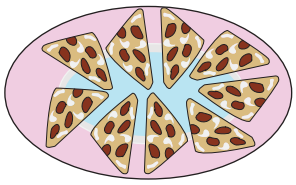

36

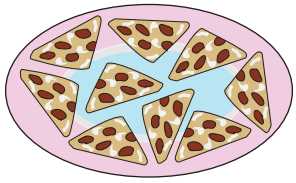

45

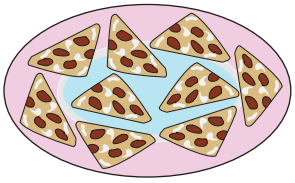

54

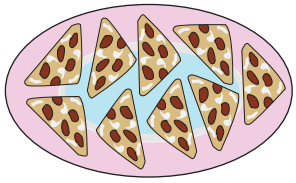

63

2) Count by 9s, and write how many leaves are there in total.

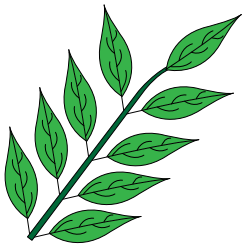

9

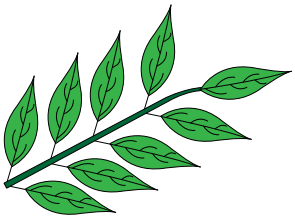

18

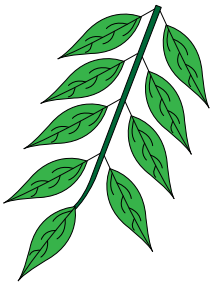

27

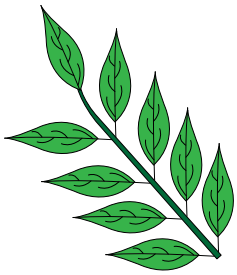

36

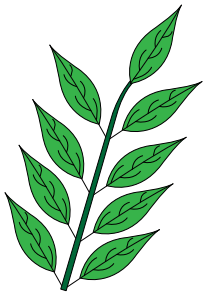

45

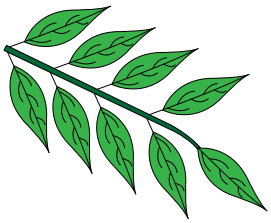

54

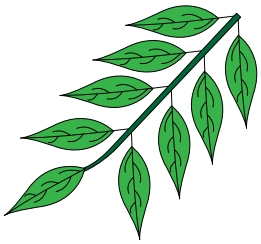

63

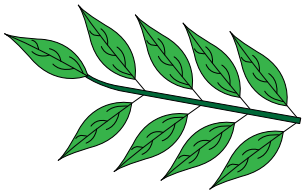

72

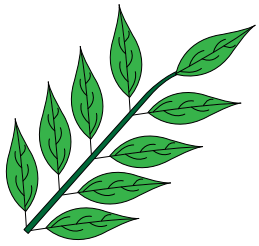

81

3) Count by 9s, and write how many volleyballs are there altogether.

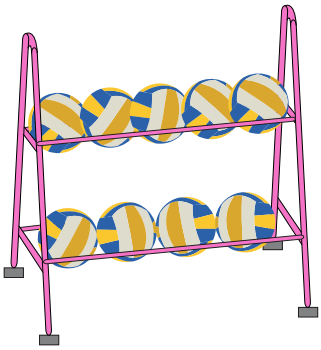

9

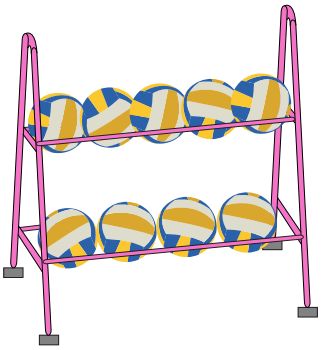

18

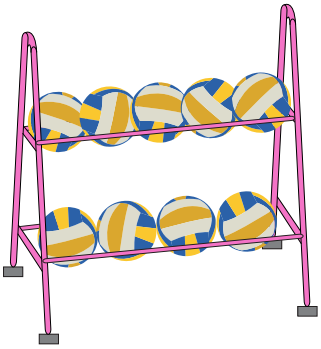

27

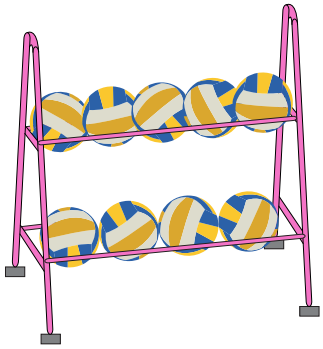

36