Name : _____

Skip Counting by 9s

Sheet 2

1)

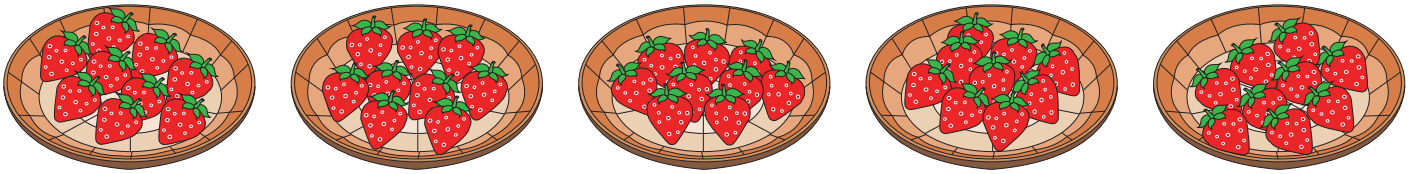

Count by 9s, and write how many strawberries are there in all.

9 _____ 18 _____ _____ _____ _____

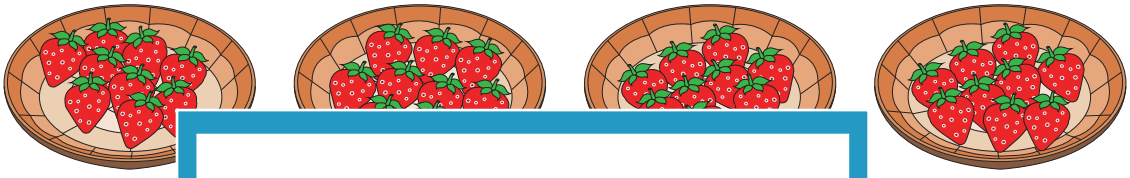

_____ _____

2) Count by 9s, and wri

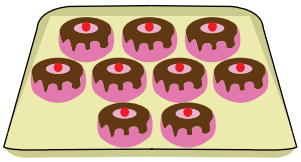

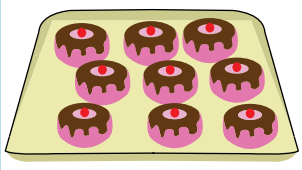

_____ _____

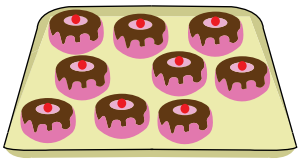

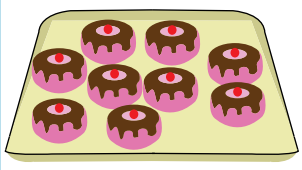

_____ _____

3) Count by 9s, and wri

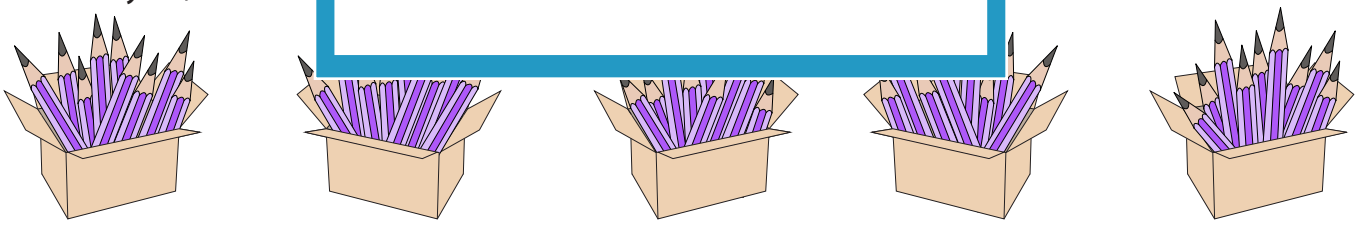

_____ _____ _____ _____ _____

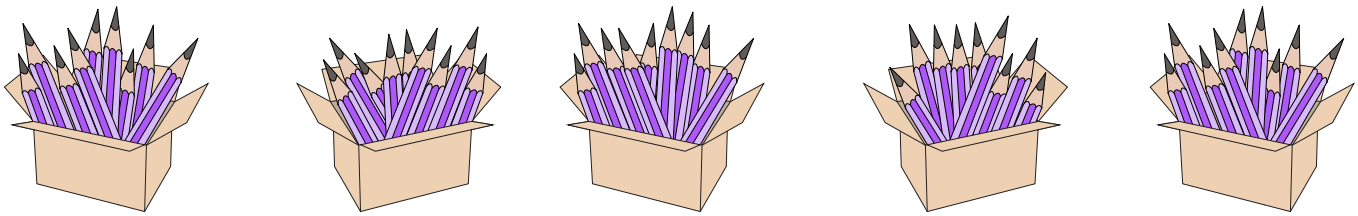

_____ _____ _____ _____ _____

PREVIEW

Gain complete access to the largest collection of worksheets in all subjects!

Members, please log in to download this worksheet.

Not a member? Please sign up to gain complete access.

www.mathworksheets4kids.com

Name : _____

Answer Key

Skip Counting by 9s

Sheet 2

1) Count by 9s, and write how many strawberries are there in all.

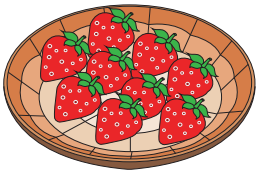

9

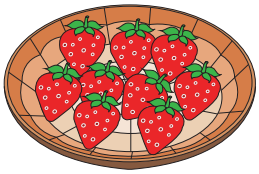

18

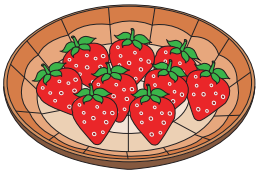

27

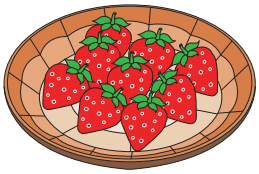

36

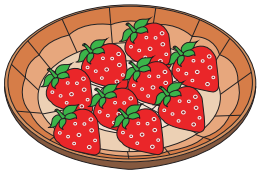

45

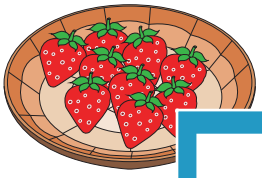

54

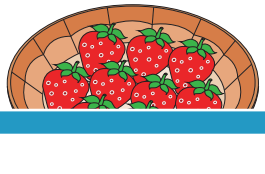

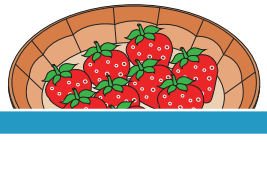

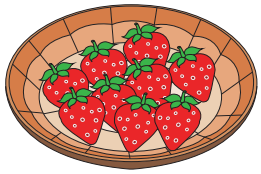

81

2) Count by 9s, and wri

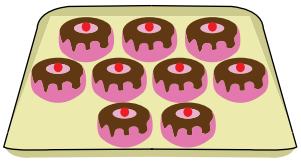

9

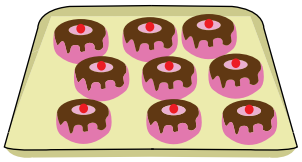

36

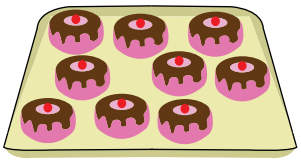

45

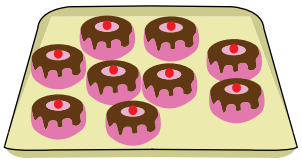

72

3) Count by 9s, and wri

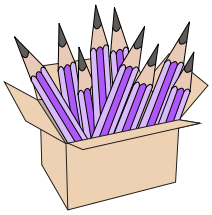

9

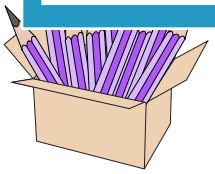

18

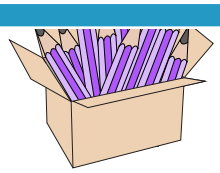

27

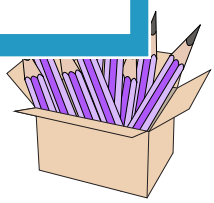

36

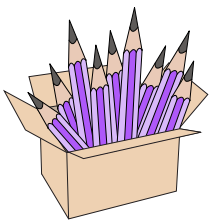

45

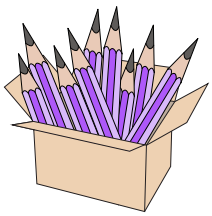

54

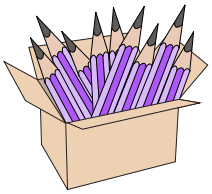

63

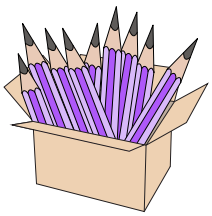

72

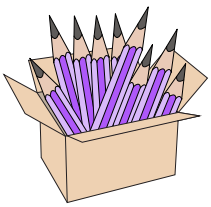

81

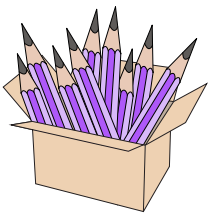

90

PREVIEW

Gain complete access to the largest collection of worksheets in all subjects!

Members, please log in to download this worksheet.

Not a member? Please sign up to gain complete access.

www.mathworksheets4kids.com