Name : _____

Skip Count - 2s to 5s

Sheet 2

Skip count to fill in the missing numbers.

1)

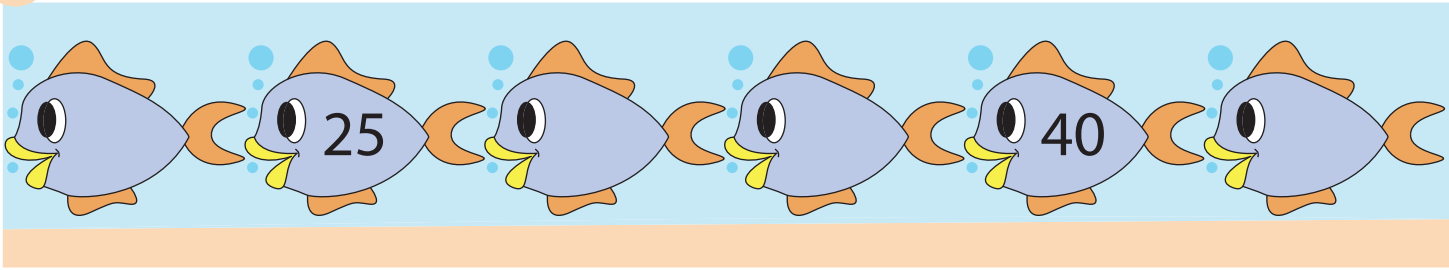

2)

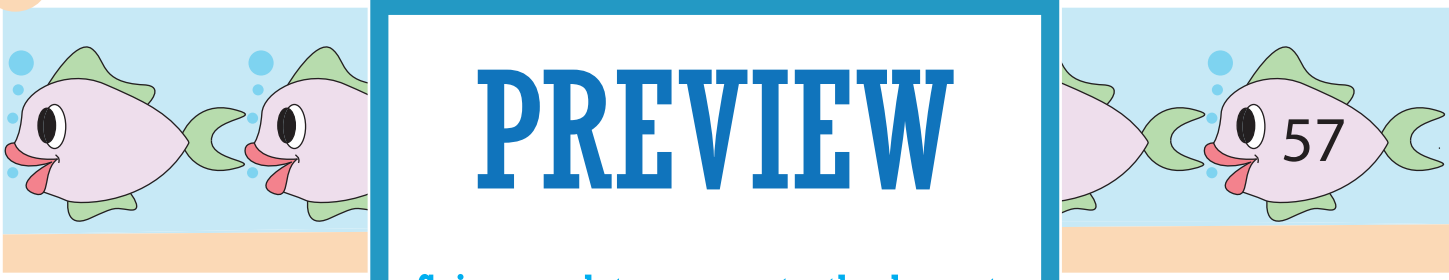

3)

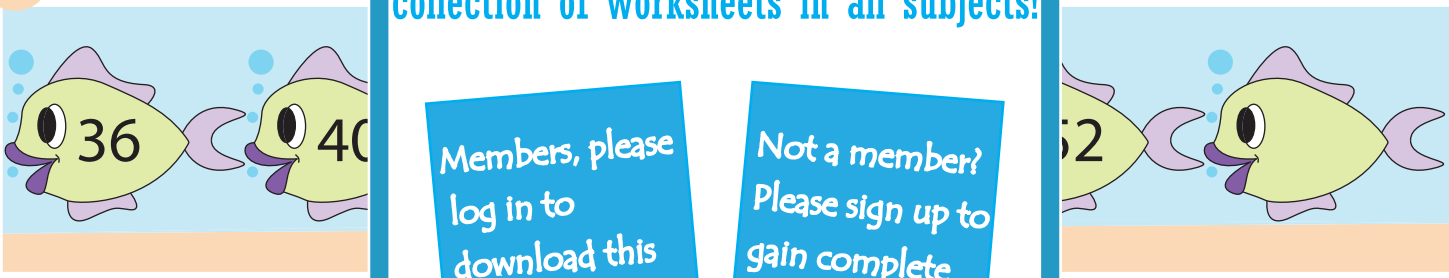

4)

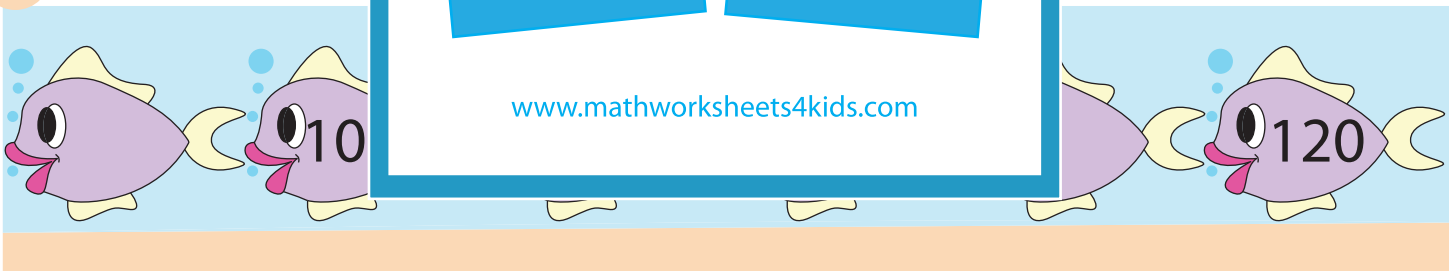

5)

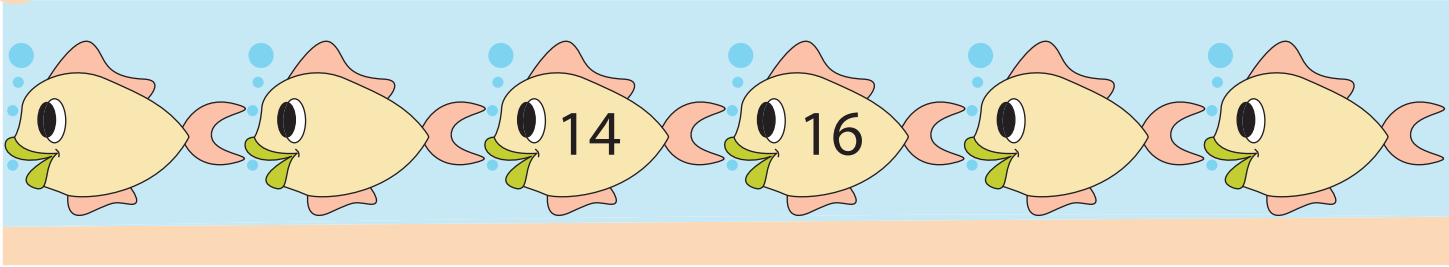

PREVIEW

Gain complete access to the largest collection of worksheets in all subjects!

Members, please log in to download this worksheet.

Not a member? Please sign up to gain complete access.

www.mathworksheets4kids.com